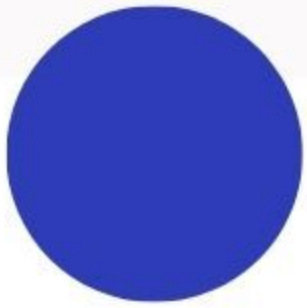

(دائرة - مستطيل - مربع)

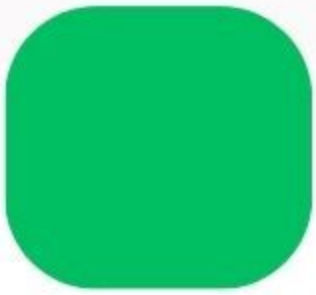

(دائرة - مستطيل - مربع)

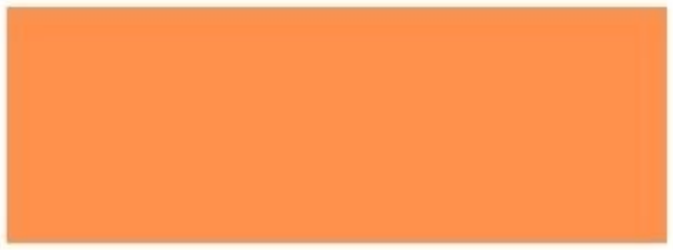

(مثلث - مستطيل - مربع)

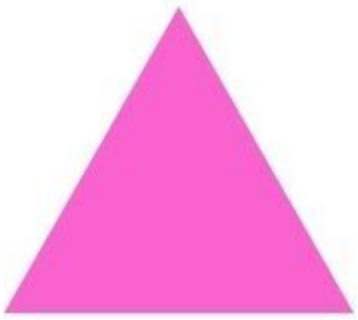

(دائرة - مثلث - مربع)

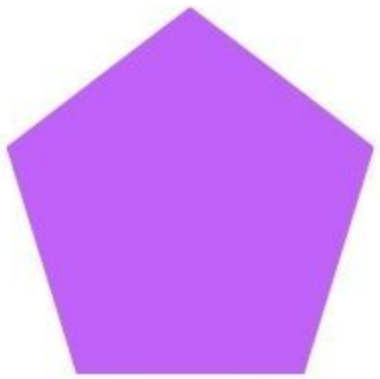

(مثلث - مستطيل - خماسي)

(خماسي - مثلث - سداسي)

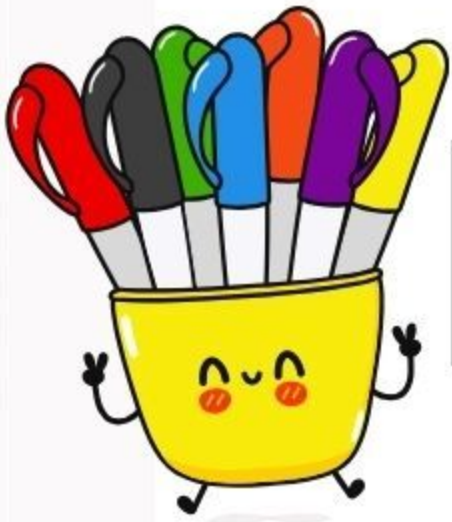

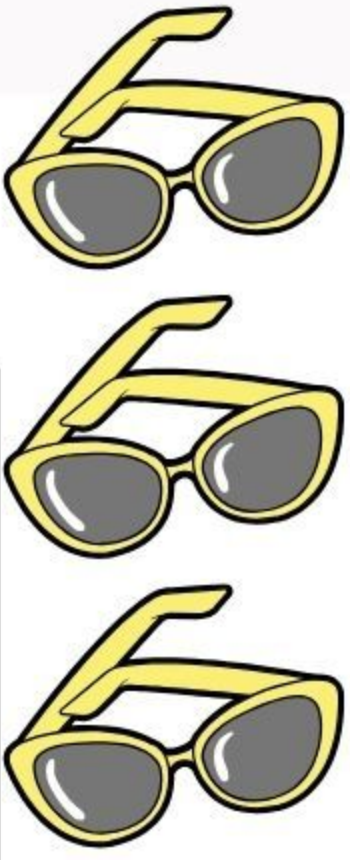

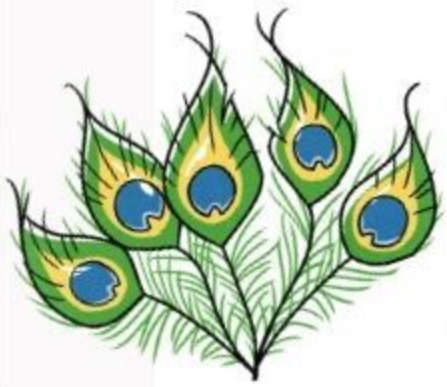

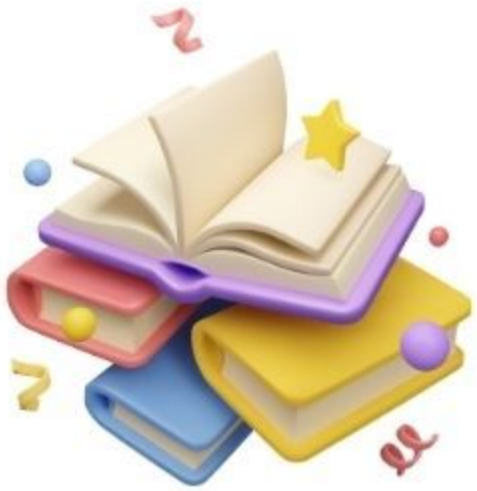

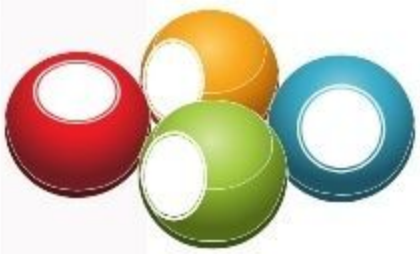

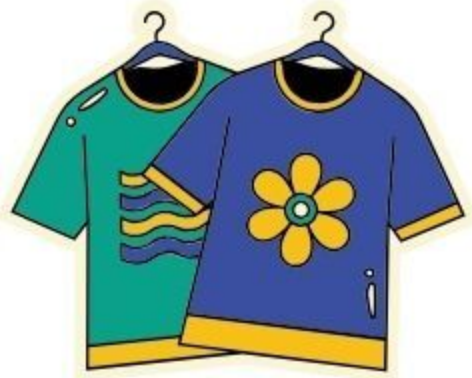

اختر الاجابة المناسبة لكل شكل

SHREM ARTS
www.shremarts.com

اكتب عدد كل مجموعة

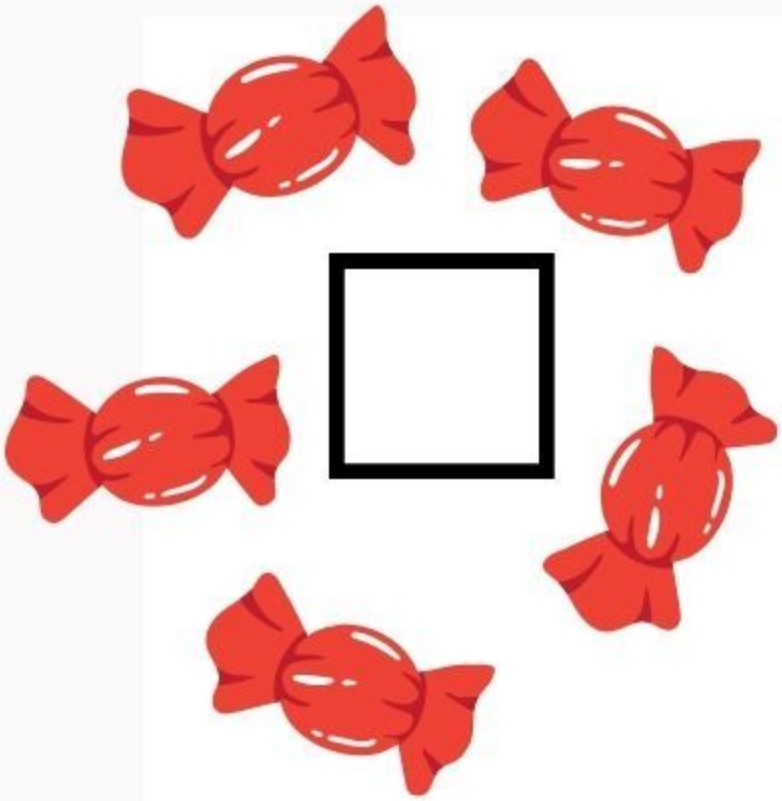

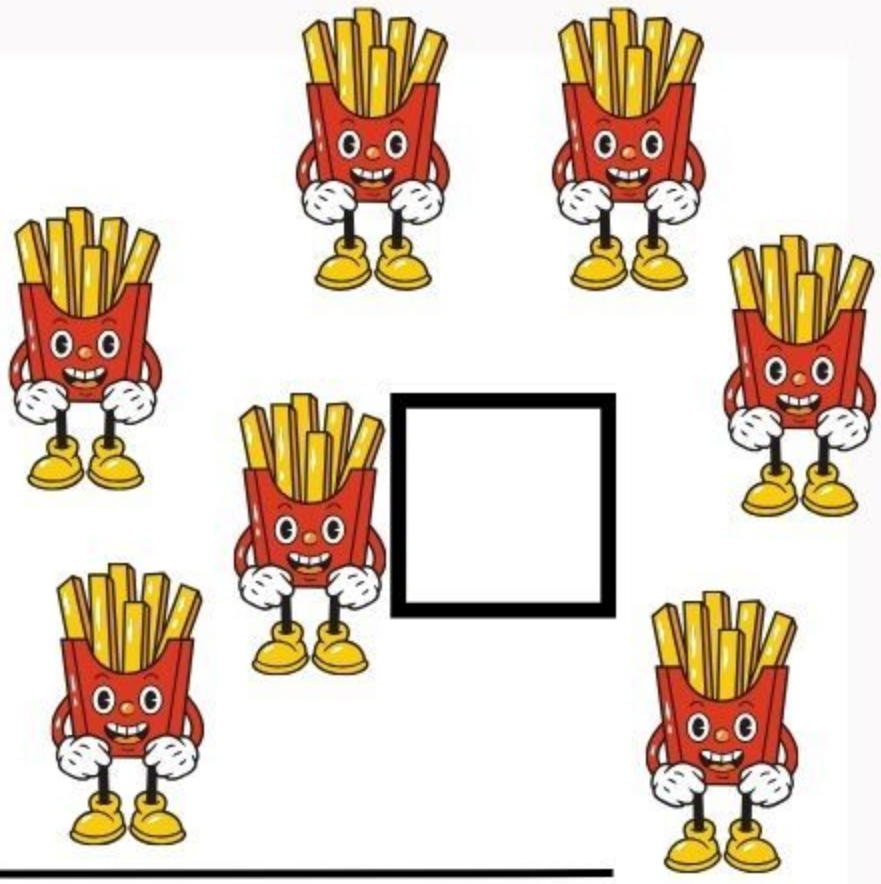

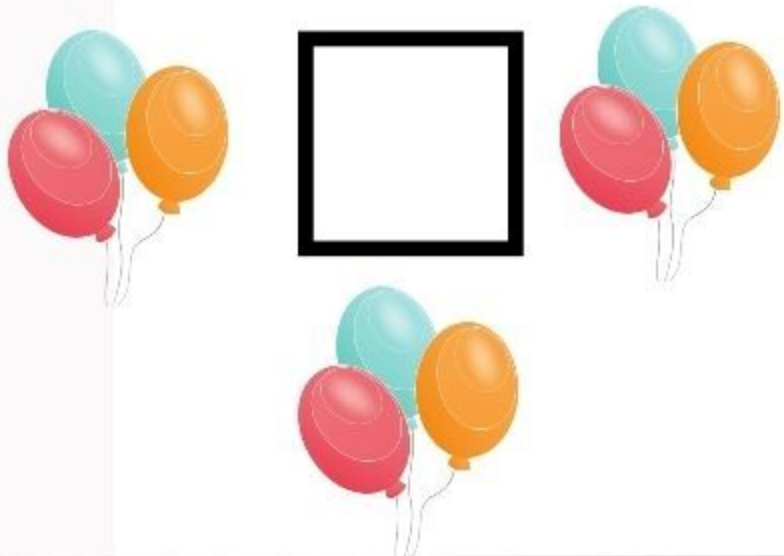

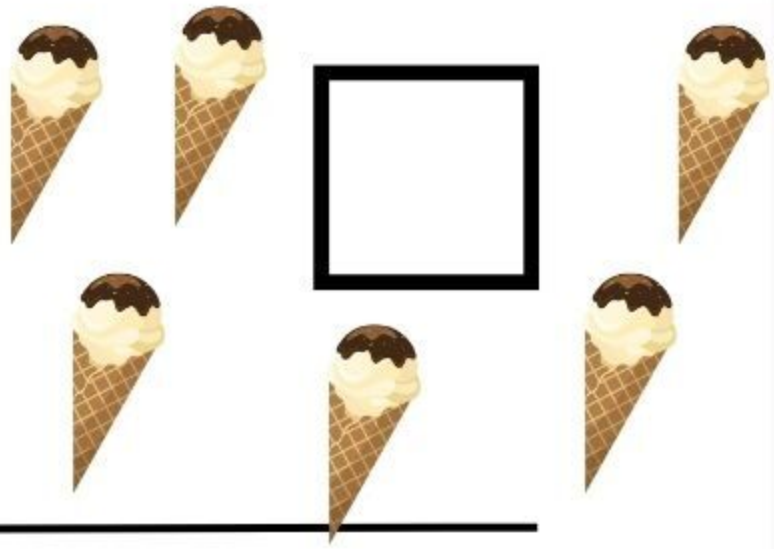

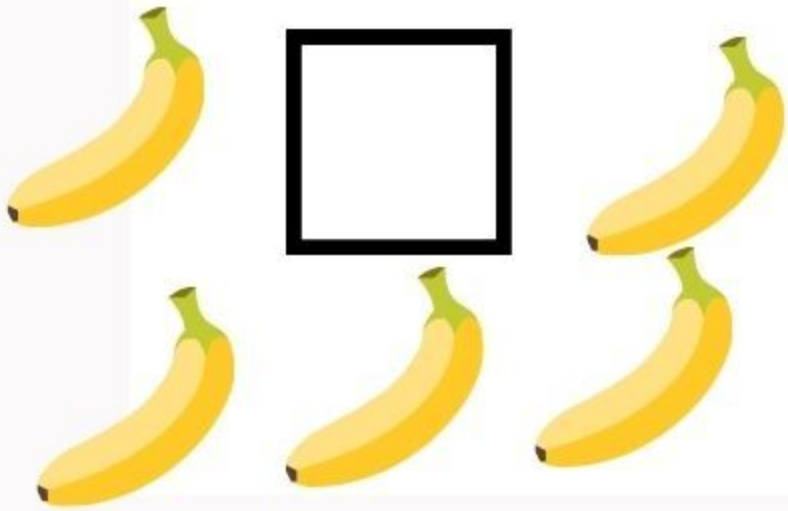

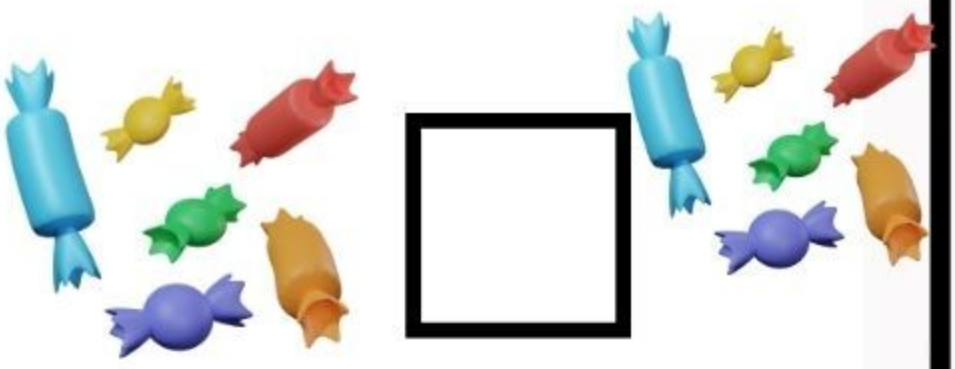

SHREM ARTS
www.shremarts.com

اكتب عدد كل مجموعة

SHREM ARTS

www.shremarts.com

٤	☐	٨
١	☐	٣
٩	☐	٧
١	☐	٧
٤	☐	٢
١	☐	٥

٨	☐	٧
٥	☐	٣
٦	☐	٣
٩	☐	٢
٤	☐	٧
٦	☐	٨

ضع علامة < أو >

SHREM ARTS
www.shremarts.com

٤

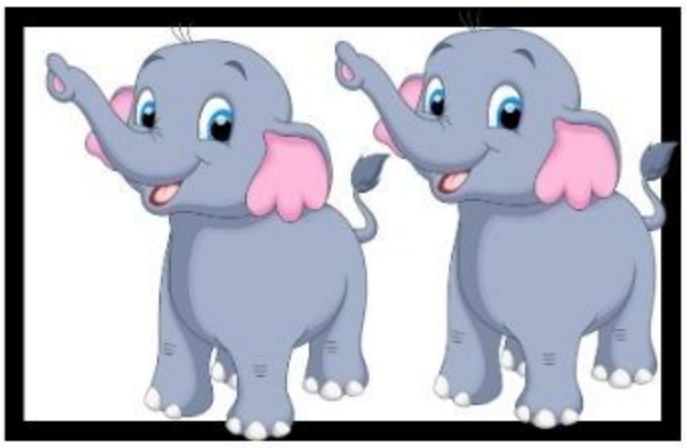

٣

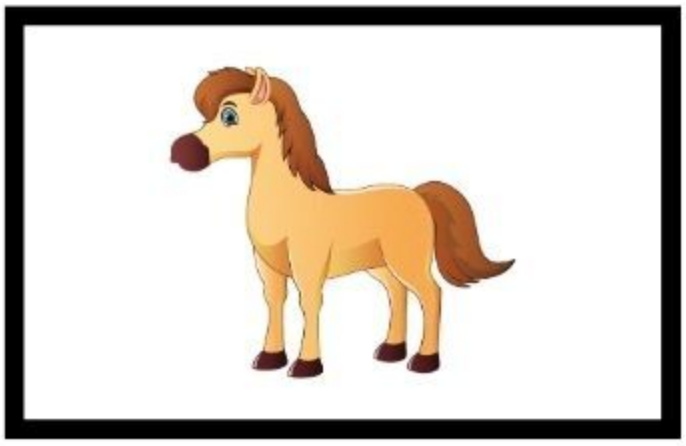

٢

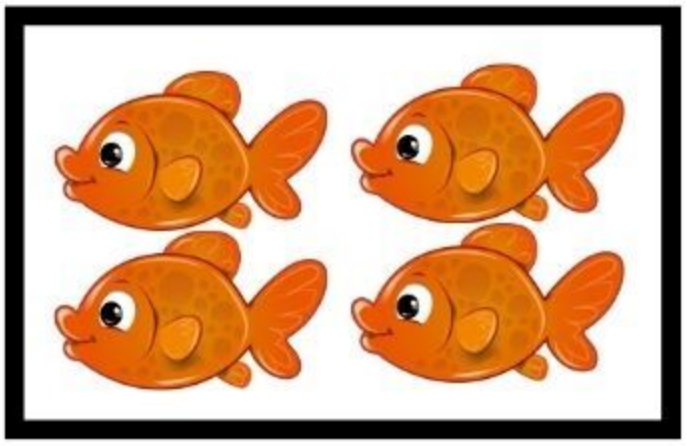

١

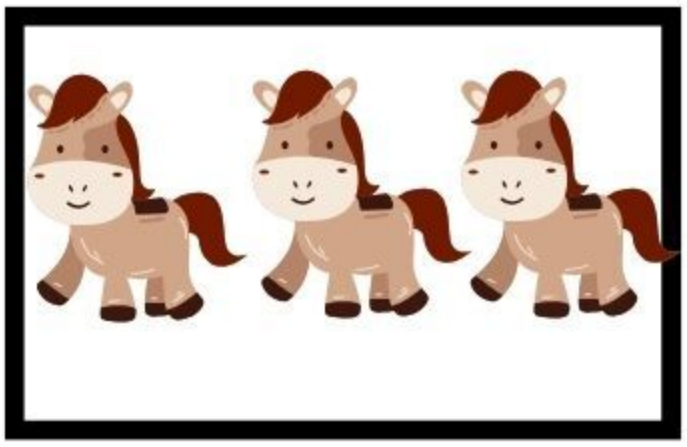

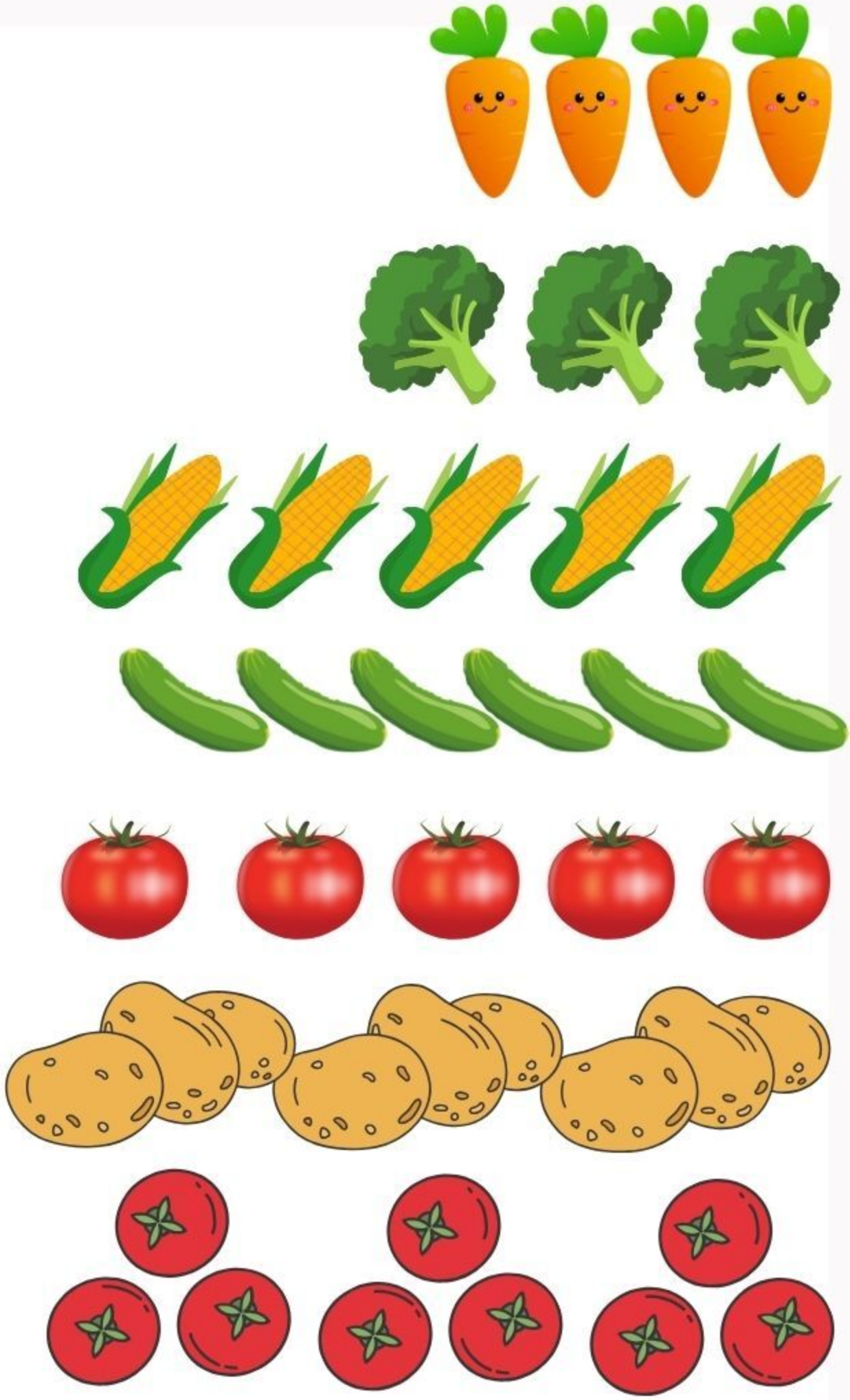

صل كل صورة بالرقم المناسب لها

SHREM ARTS
www.shremarts.com

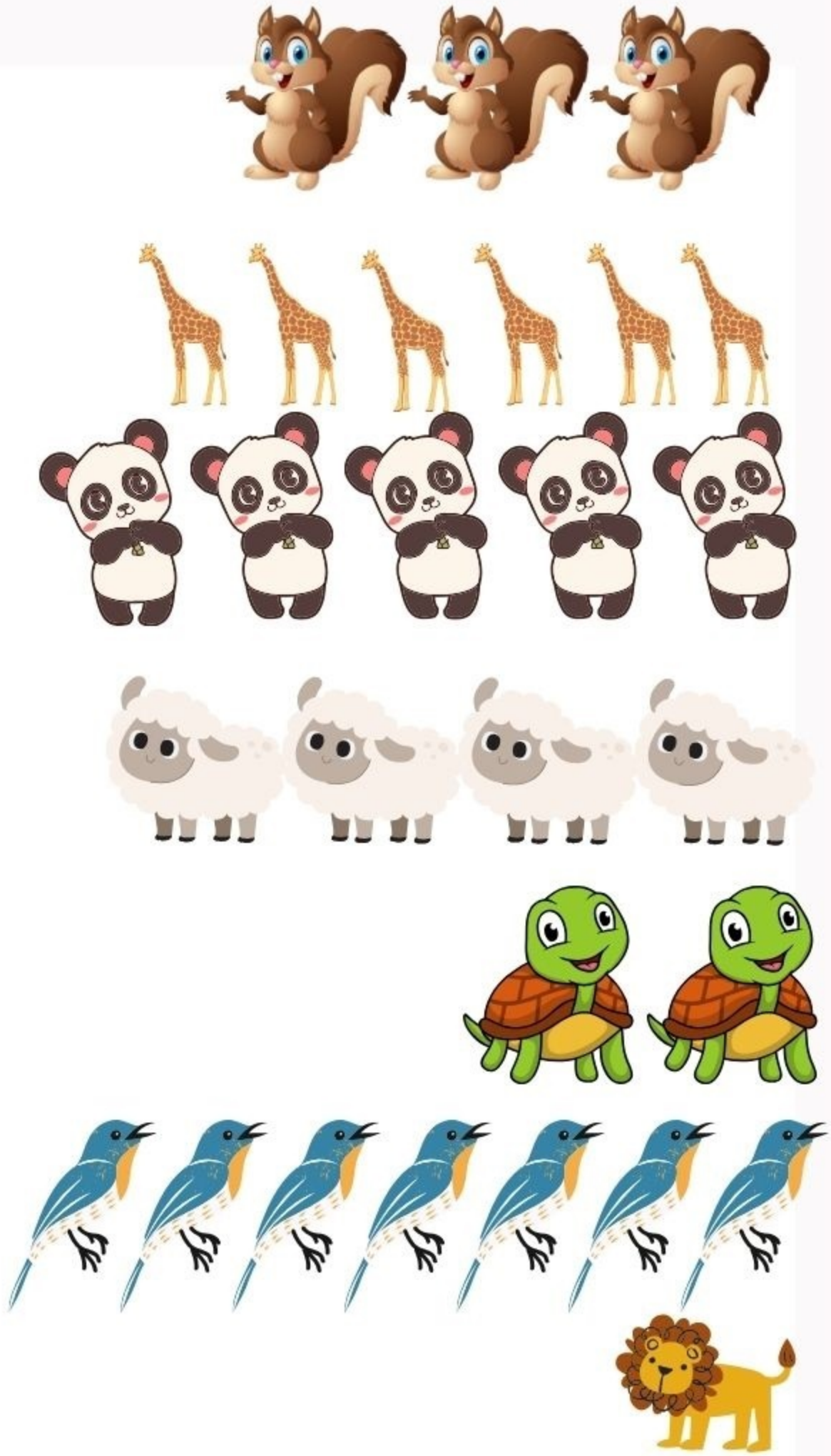

اكتب عدد الخضروات أمام كل صف

SHREM ARTS
www.shremarts.com

اكتب عدد الكائنات أمام كل صف

SHREM ARTS
www.shremarts.com

٣

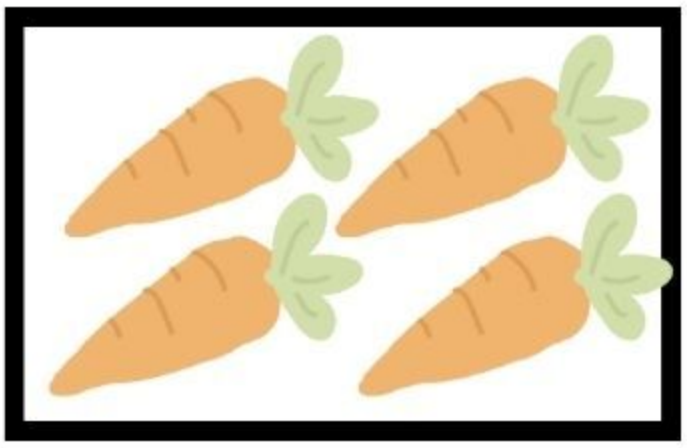

٤

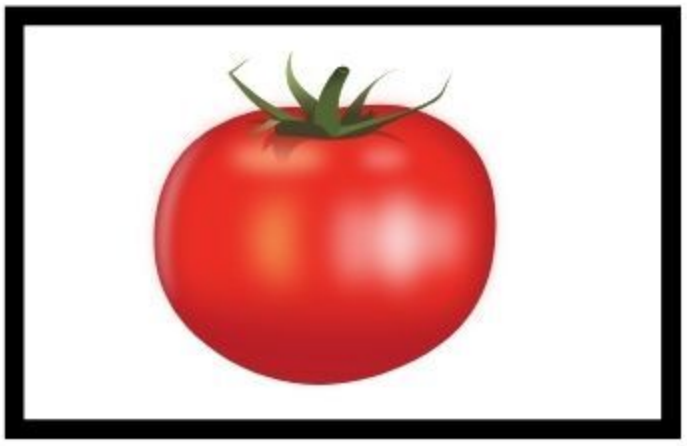

٢

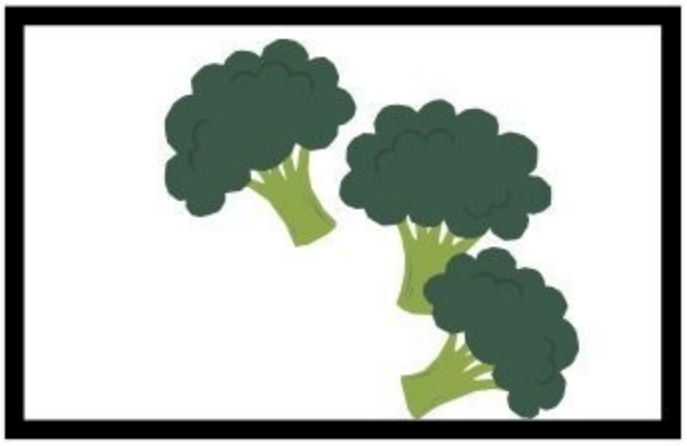

١

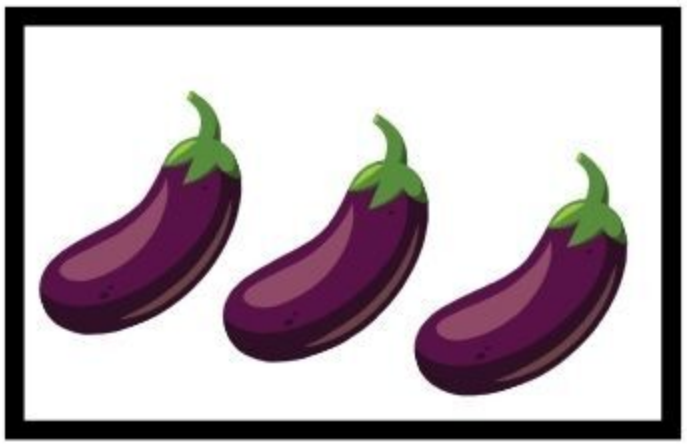

صل كل صورة بالرقم المناسب لها

SHREM ARTS
www.shremarts.com

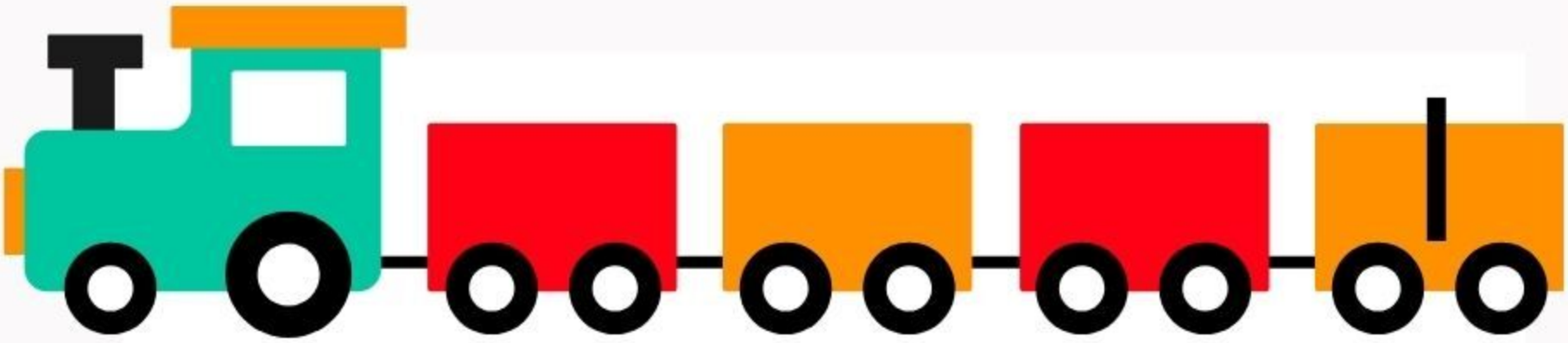

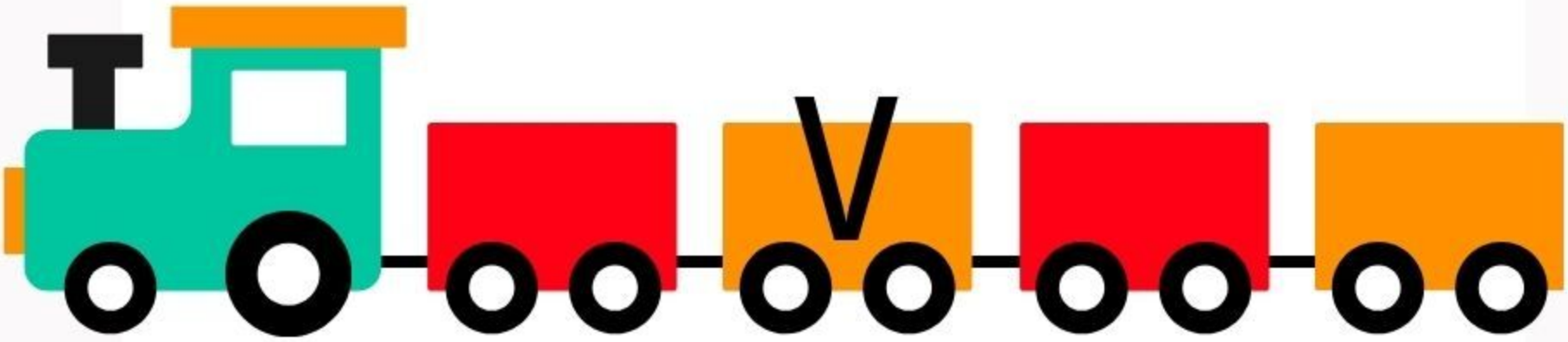

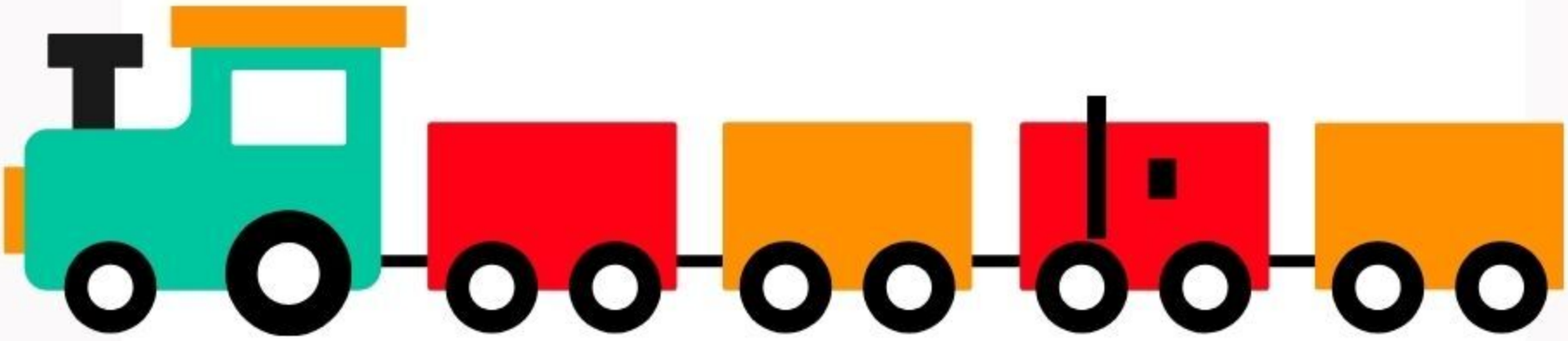

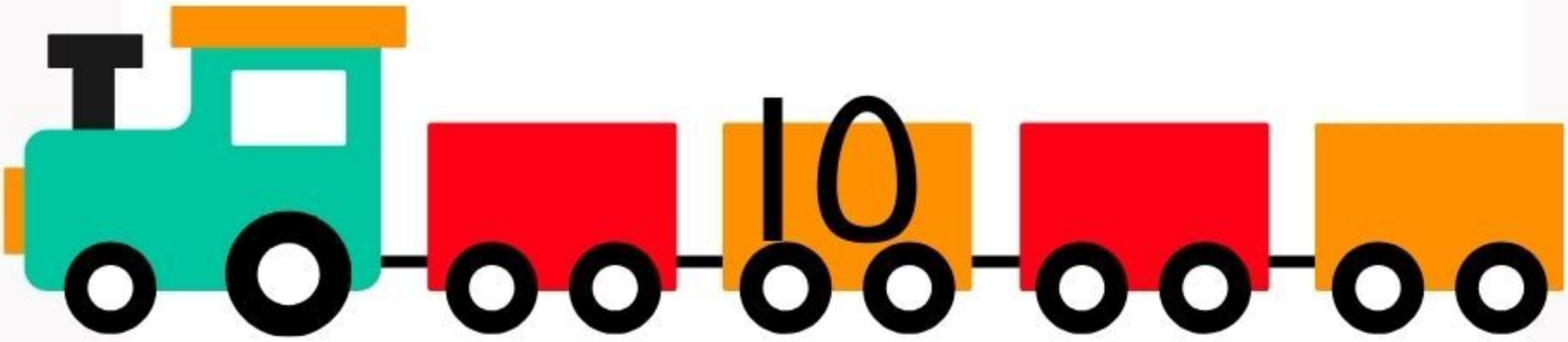

اكمل الارقام الناقصة

SHREM ARTS

www.shremarts.com

5+5=
8+1=
4+6=
3+4=

3+5=
4+6=
6+2=
7+3=

1+4=
4+2=
6+3=
7+1=

1+5=
4+4=
6+5=
7+4=

اكتب الإجابة الصحيحة يابطل

SHREM ARTS
www.shremarts.com

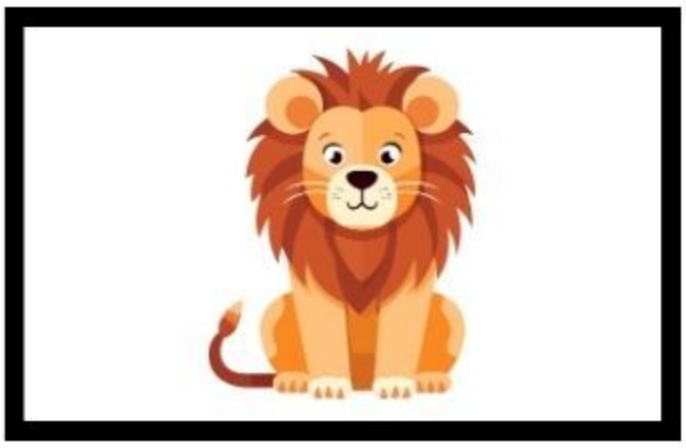

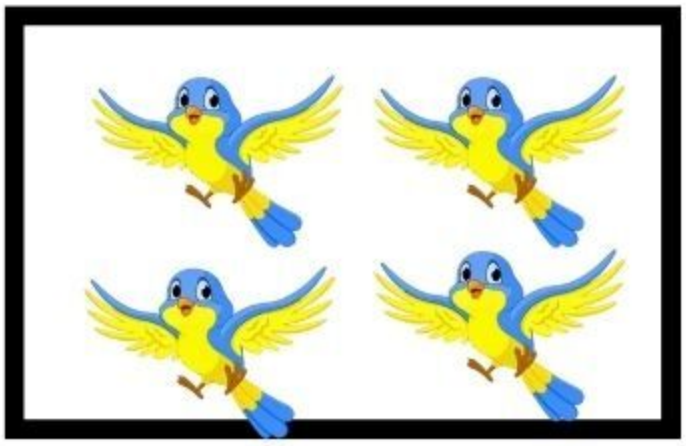

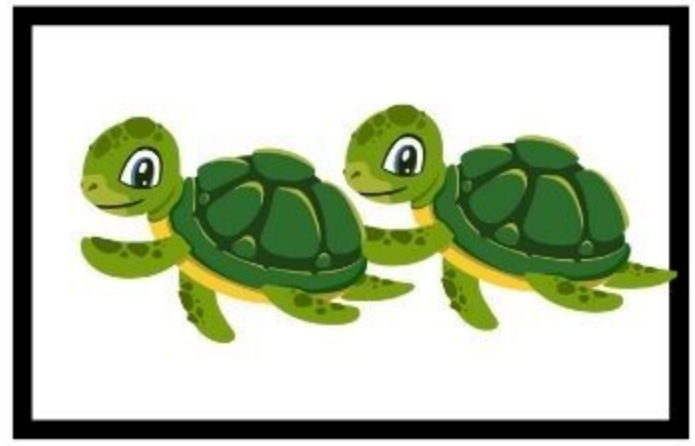

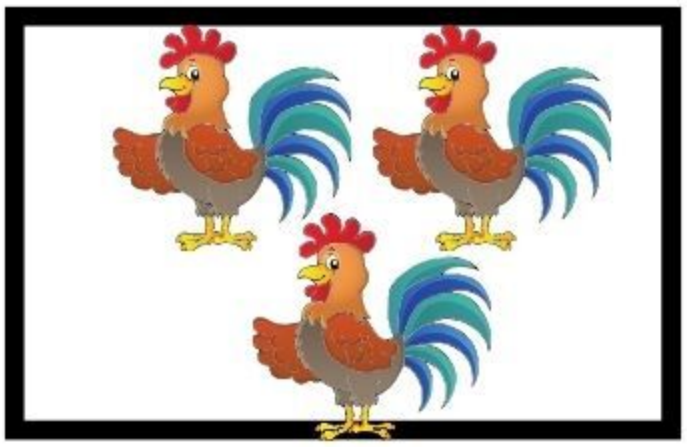

٣

٢

٤

١

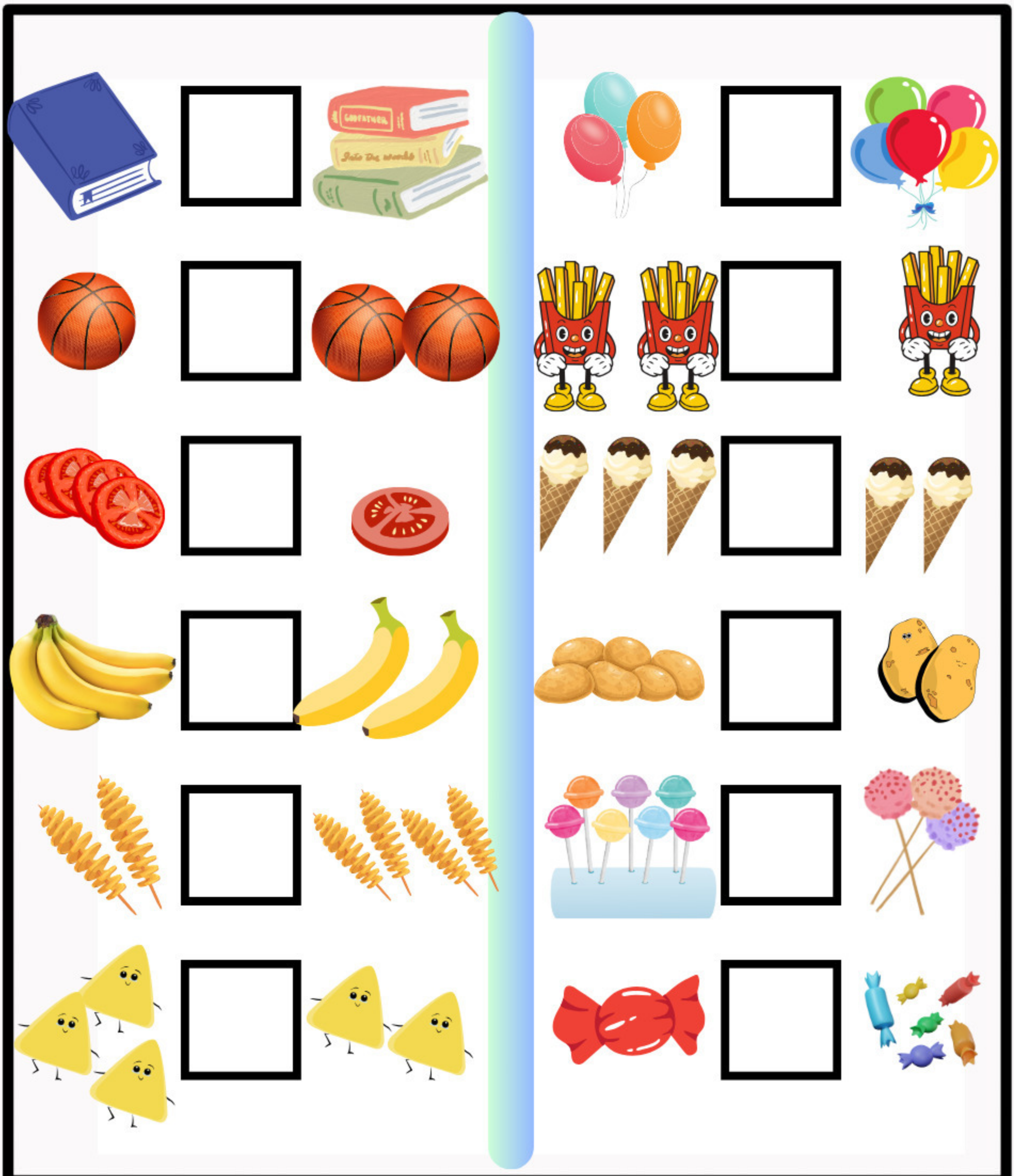

صل كل صورة بالرقم المناسب لها

SHREM ARTS
www.shremarts.com

ضع علامة < أو >

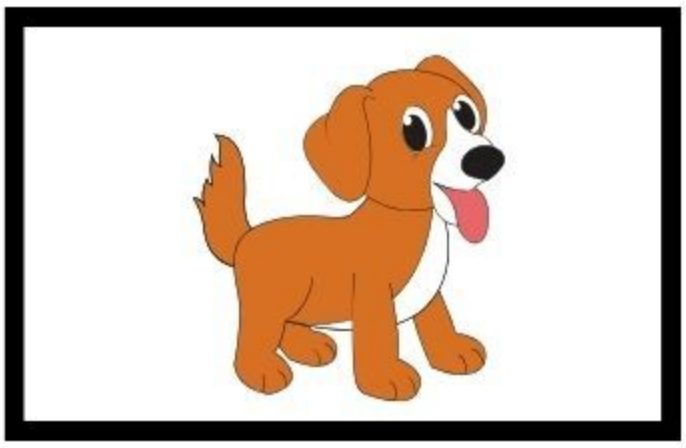

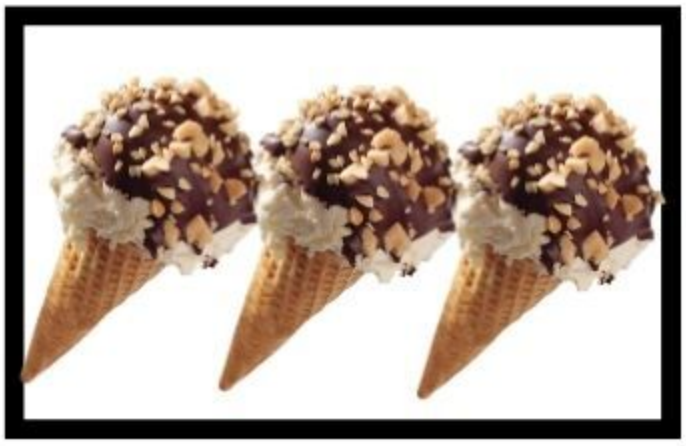

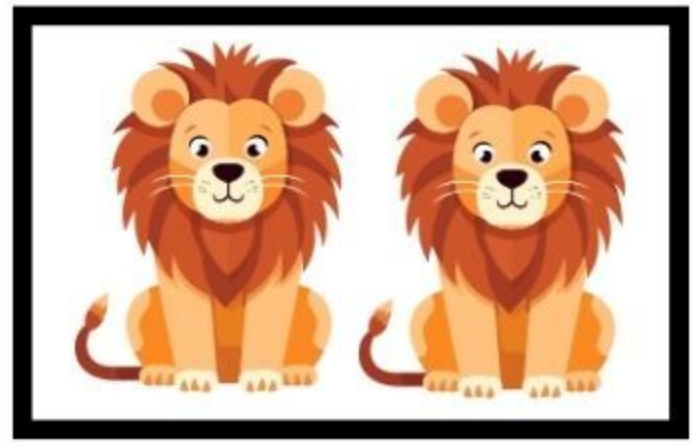

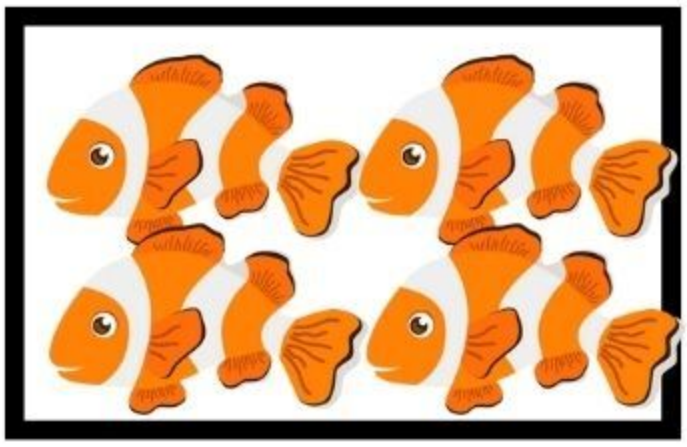

SHREM ARTS

www.shremarts.com

٣

٢

٤

١

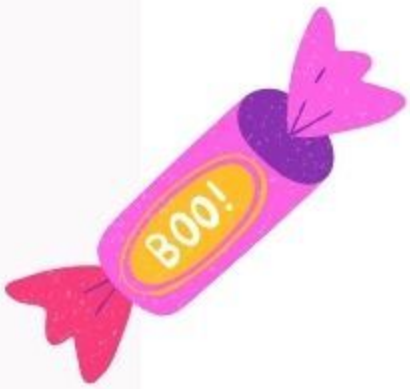

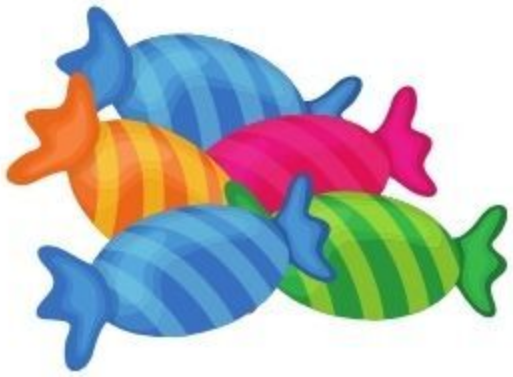

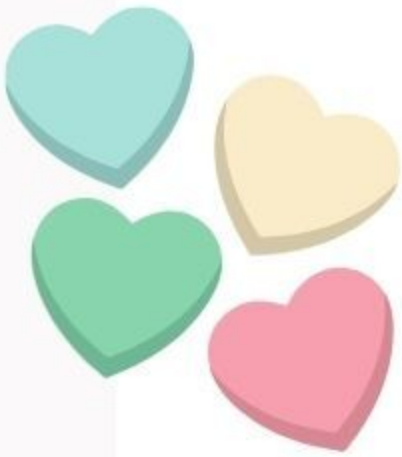

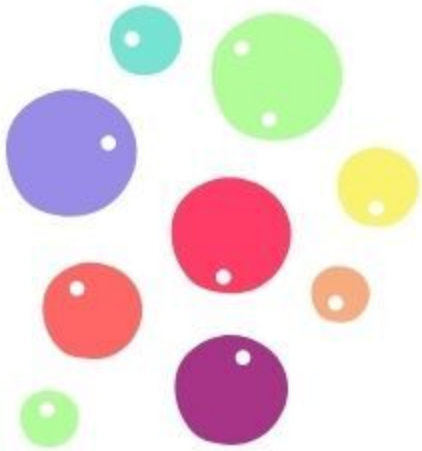

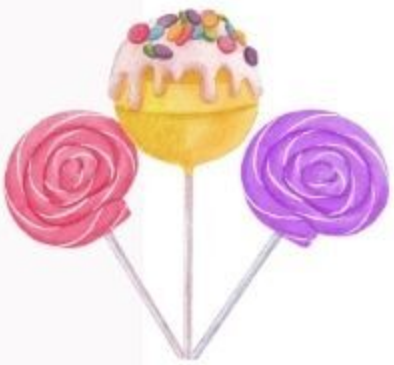

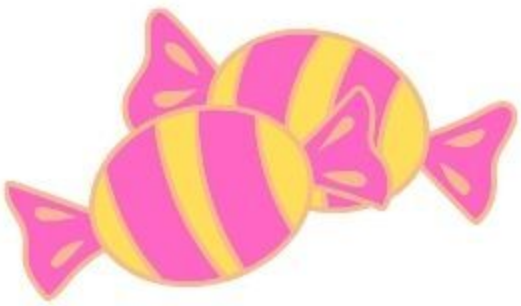

صل كل صورة بالرقم المناسب لها

SHREM ARTS
www.shremarts.com

اكتب عدد كل مجموعة

SHREM ARTS

www.shremarts.com