٣	←	
٥	←	
١٠	←	
٧	←	

أكتب العدد التالي للرقم

SHREM ARTS
www.shremarts.com

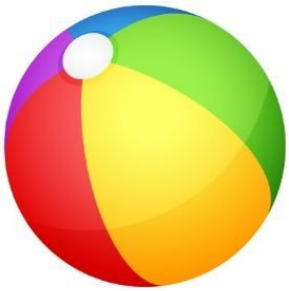

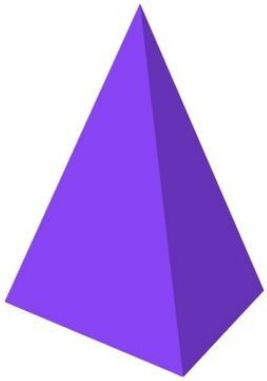

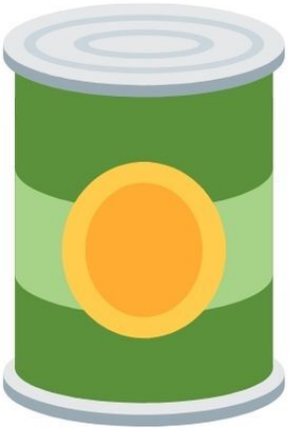

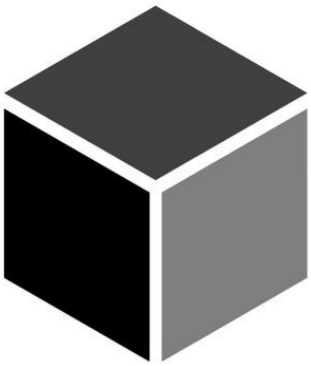

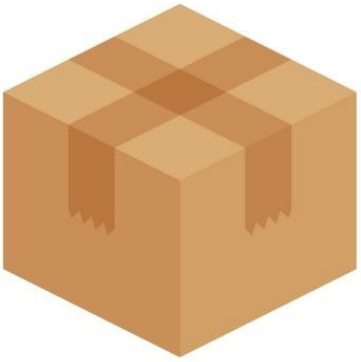

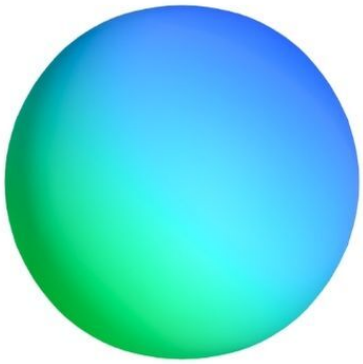

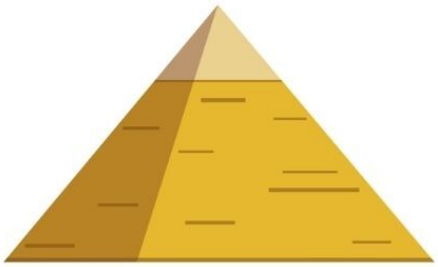

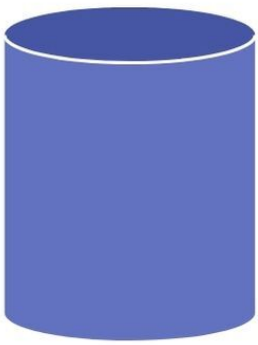

صل كل شكل بما يناسبه

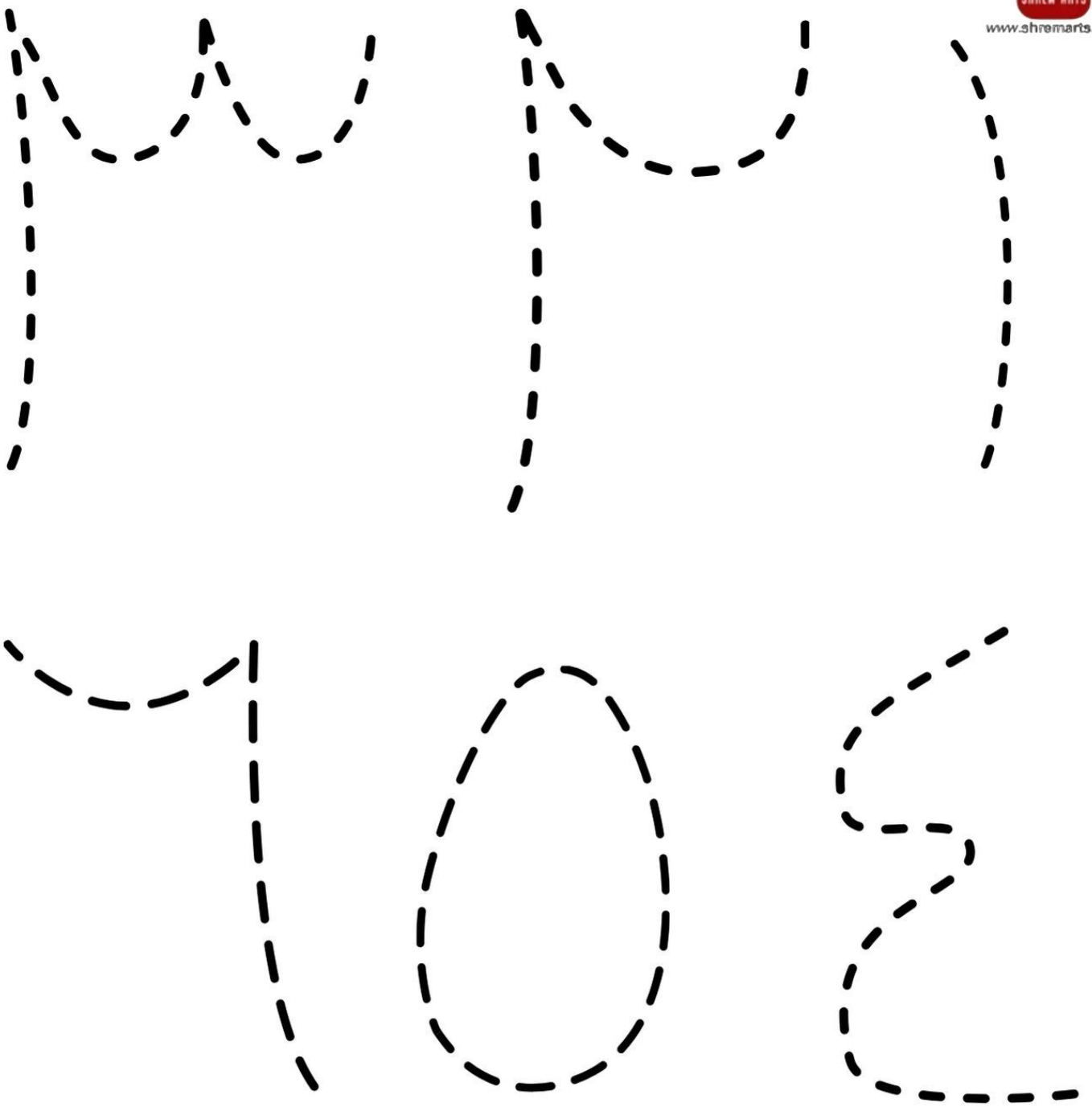

SHREM ARTS
www.shremarts.com

SHREM ARTS
www.shremarts.com

أكتب الرقم بشكل جميل

١٤	١٢
١١	٧
٨	١١
٧	٨
١٢	١٤

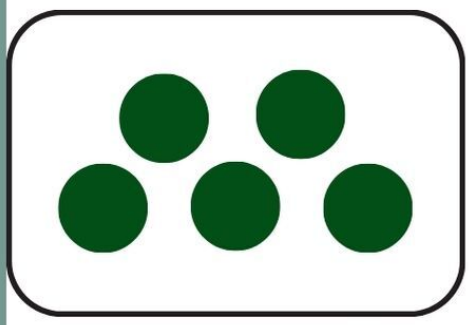

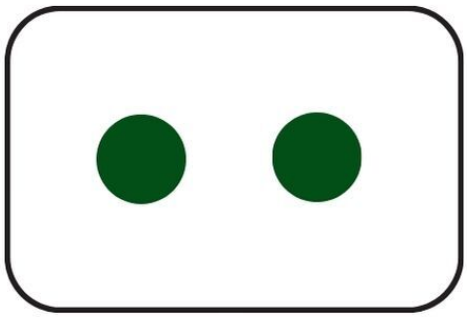

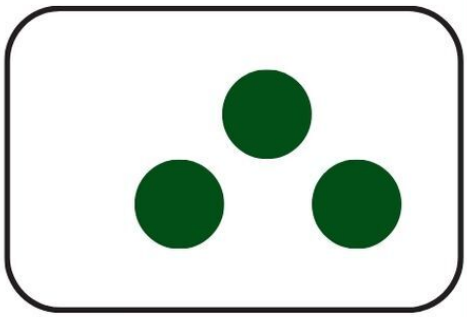

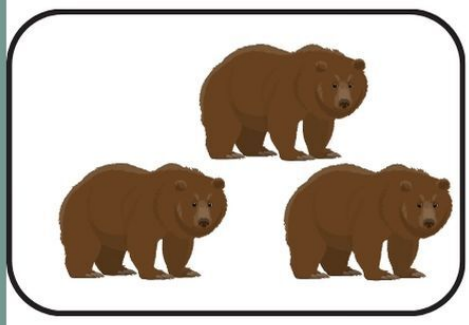

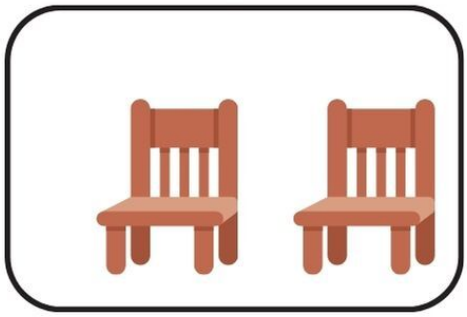

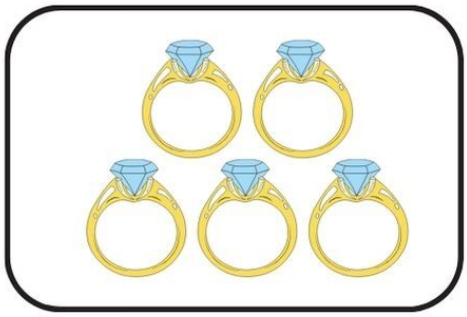

صل كل رقمين متشابهين

SHREM ARTS
www.shremarts.com

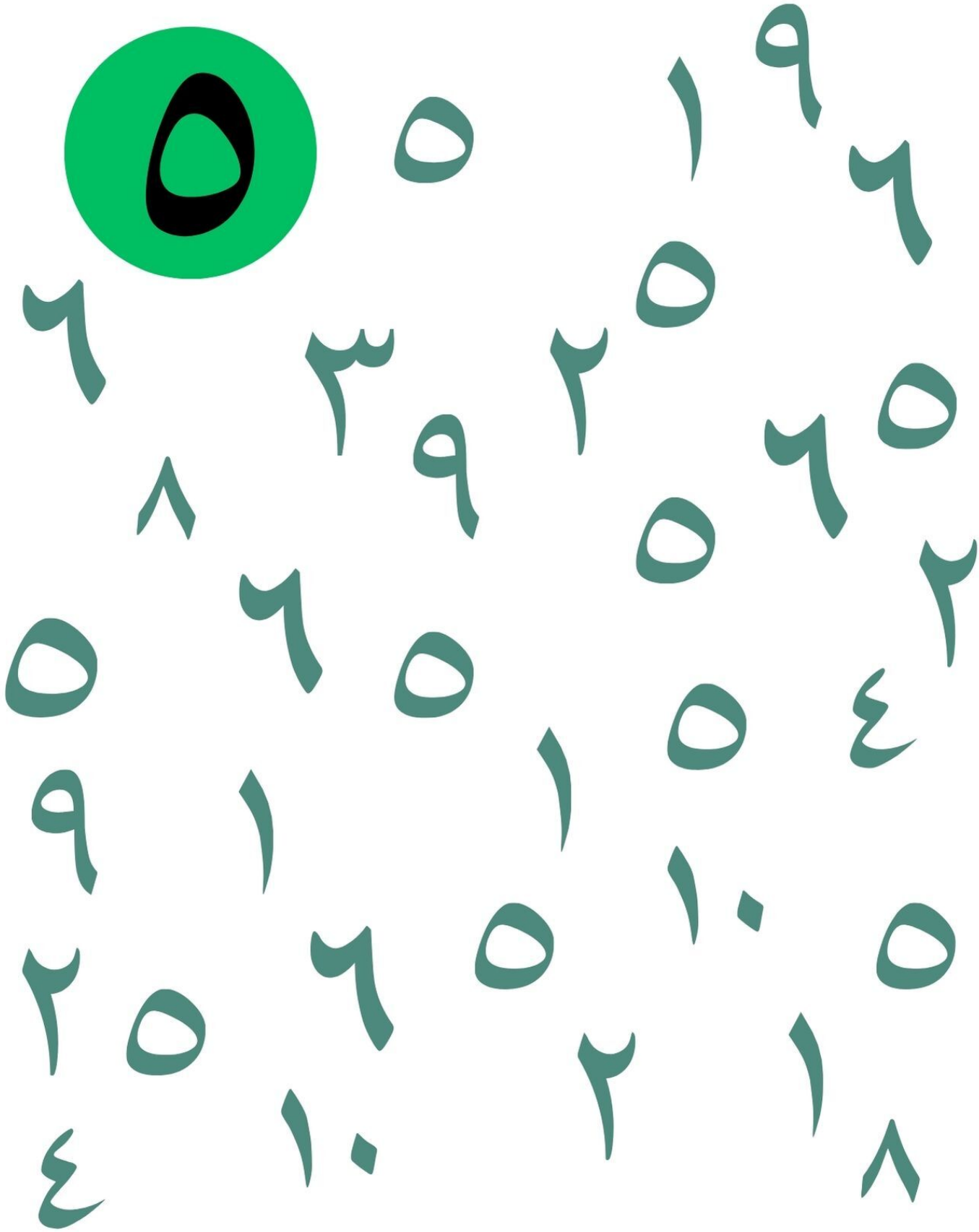

صل كل مجموعة بالعدد المناسب

SHREM ARTS
www.shremarts.com

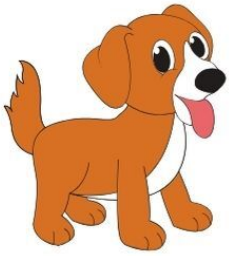

ضع دائرة حول الرقم ٥

SHREM ARTS
www.shremarts.com

١		
	٤	
	٩	

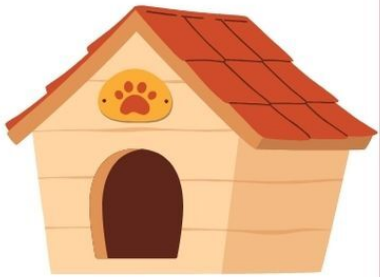

أكمل الرقم الناقص

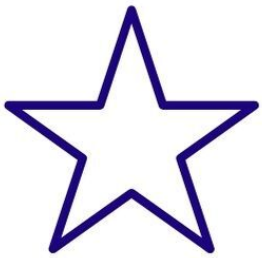

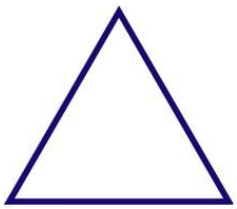

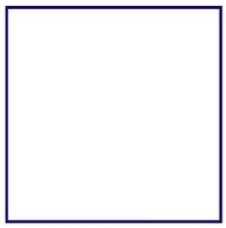

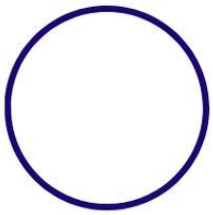

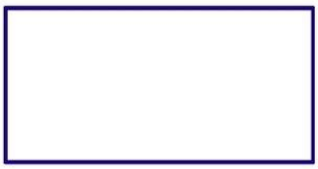

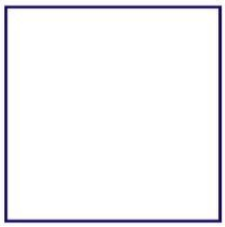

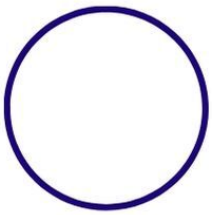

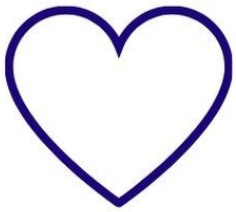

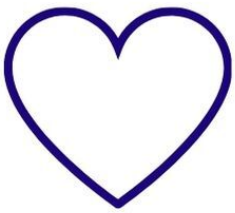

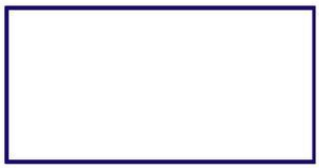

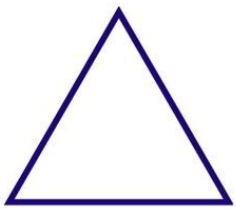

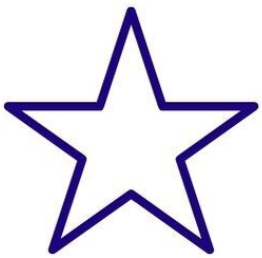

SHREM ARTS
www.shremarts.com

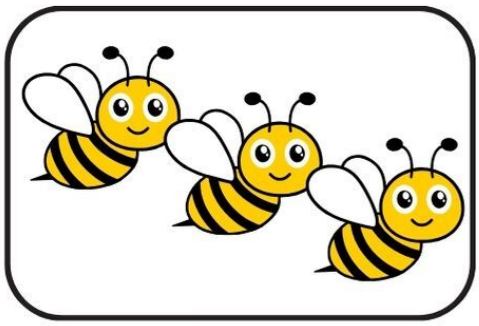

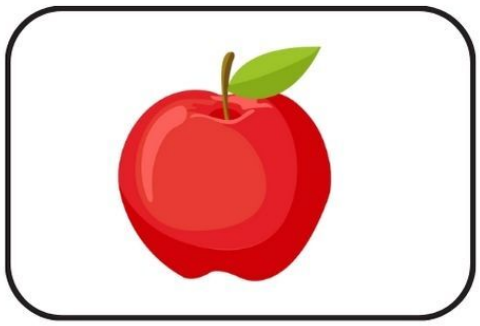

صل كل شكلين متشابهين

SHREM ARTS
www.shremarts.com

٣

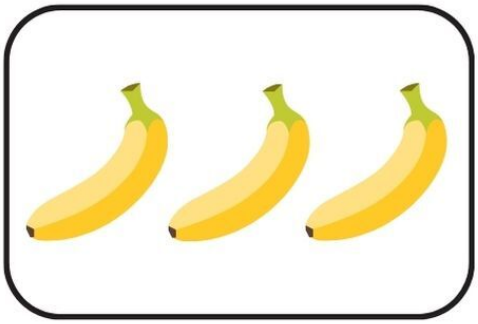

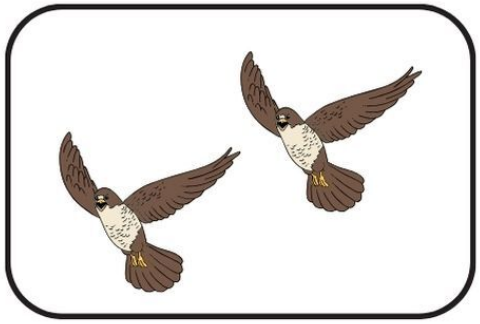

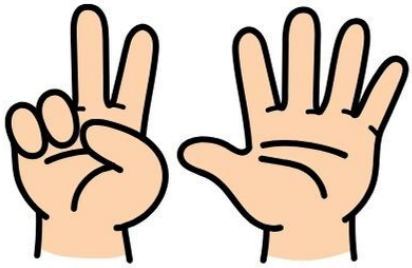

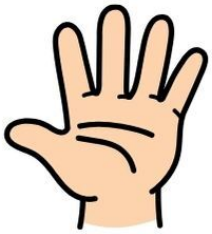

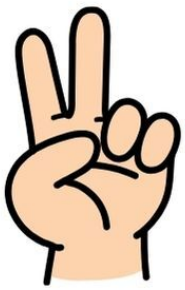

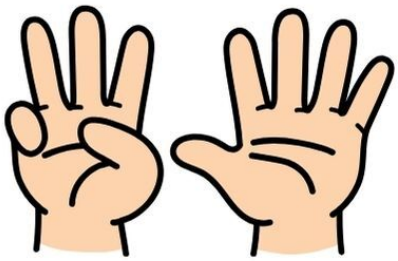

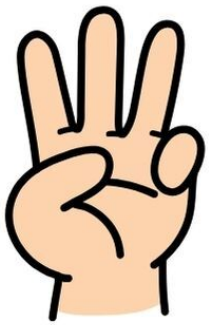

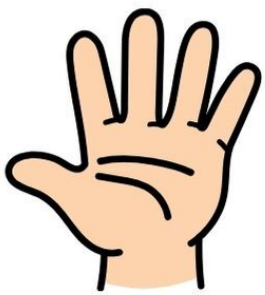

صل بين الرقم (٣) والمجموعة التي به (٣) عناصر

SHREM ARTS
www.shremarts.com

عد واكتب الرقم الصحيح

SHREM ARTS
www.shremarts.com

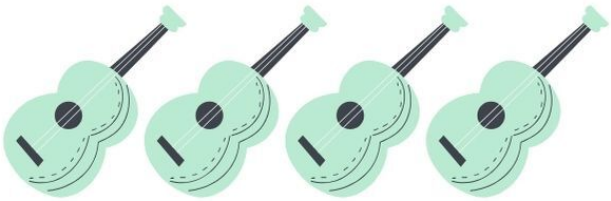

٣

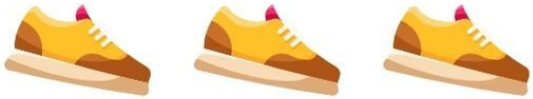

١

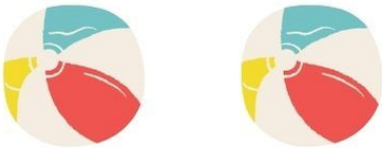

٥

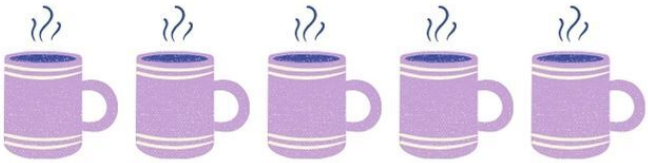

٤

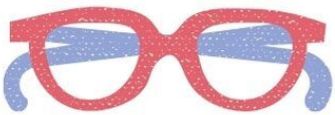

٢

صل بالعدد المناسب

SHREM ARTS
www.shremarts.com

٣

٥

٦

٩

٤

٨

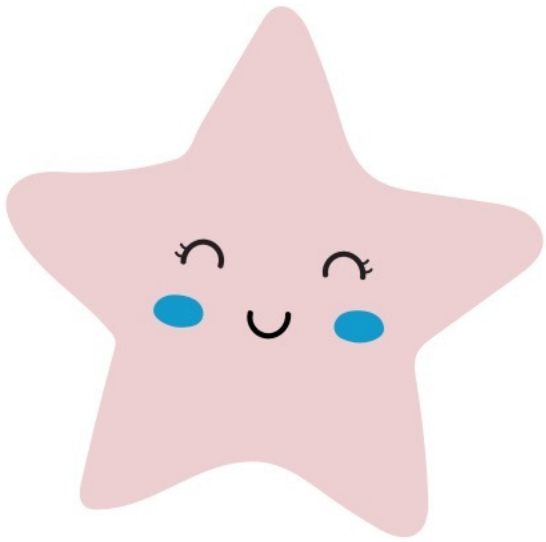

أرسم مثلثات طبقا للعدد

SHREM ARTS
www.shremarts.com

ارسم (١٠) نجوم

SHREM ARTS
www.shremarts.com

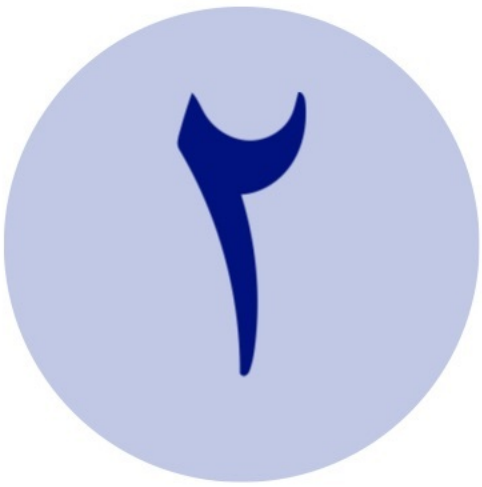

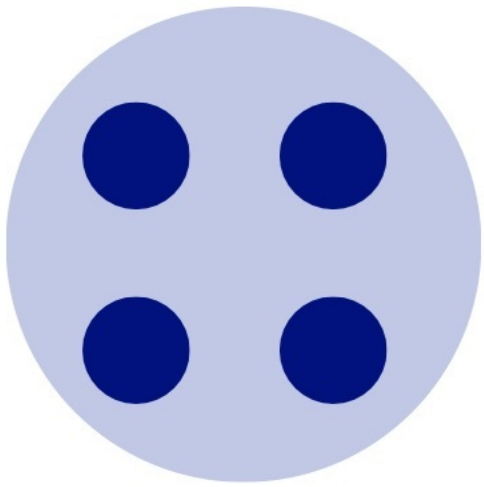

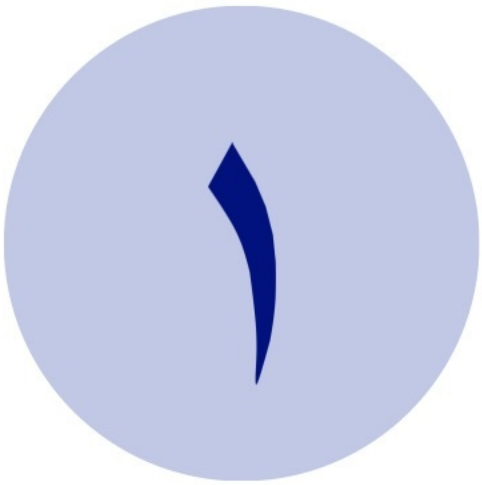

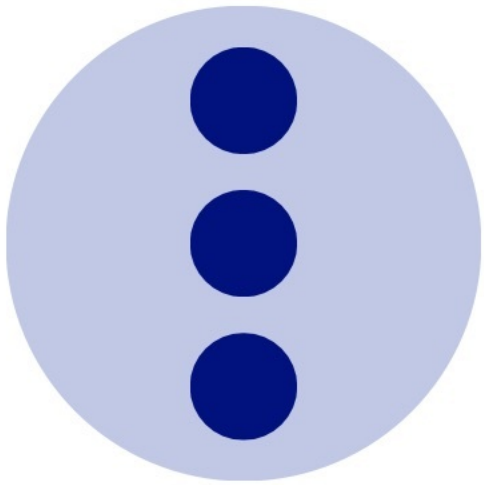

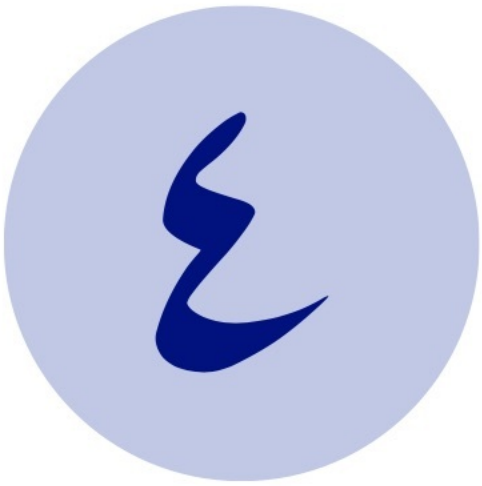

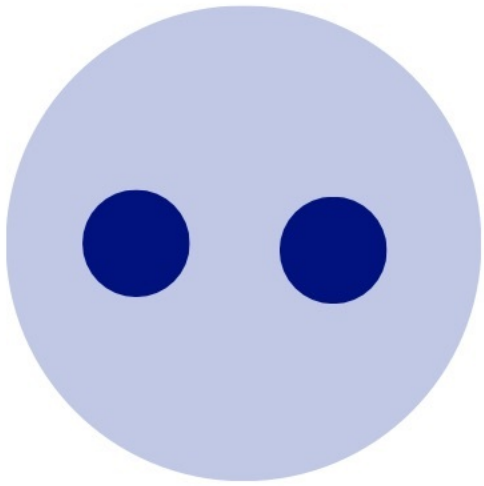

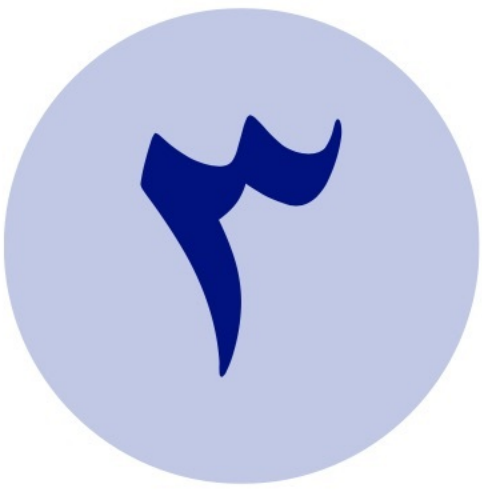

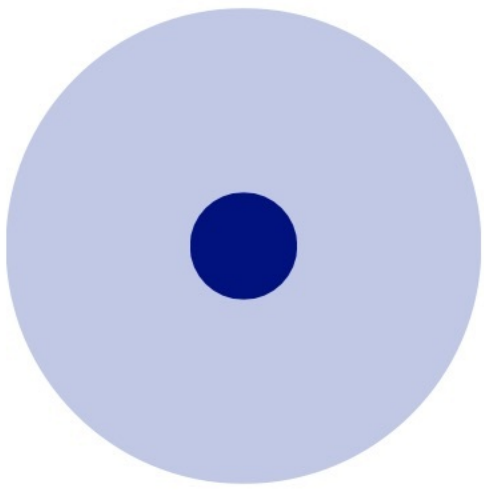

عد ثم صل

SHREM ARTS
www.shremarts.com