







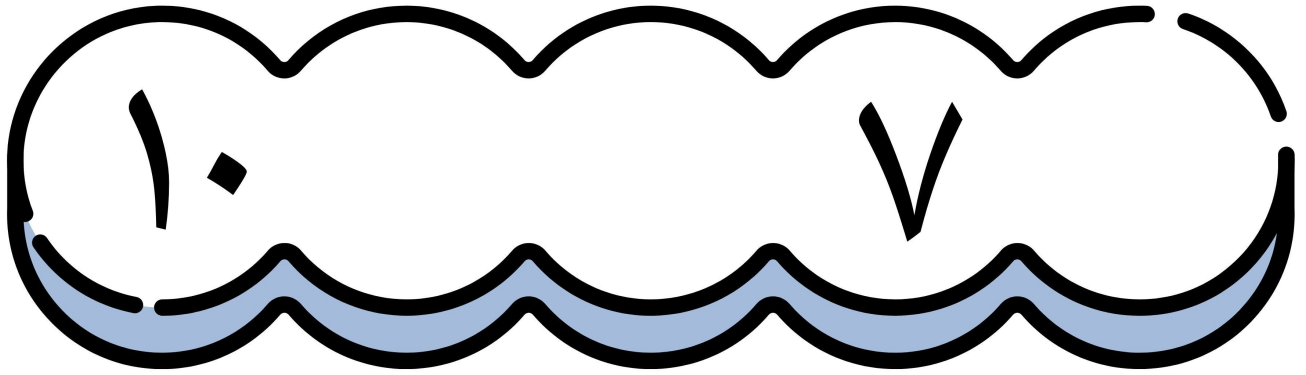

عد واكتب








اکمل



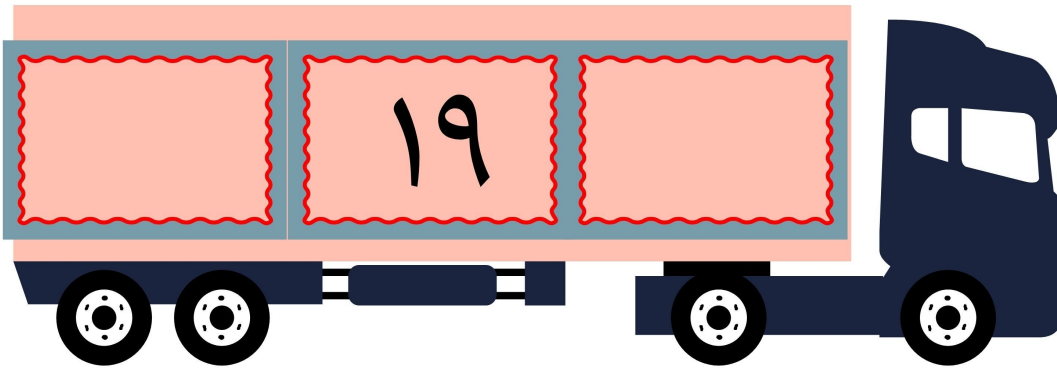
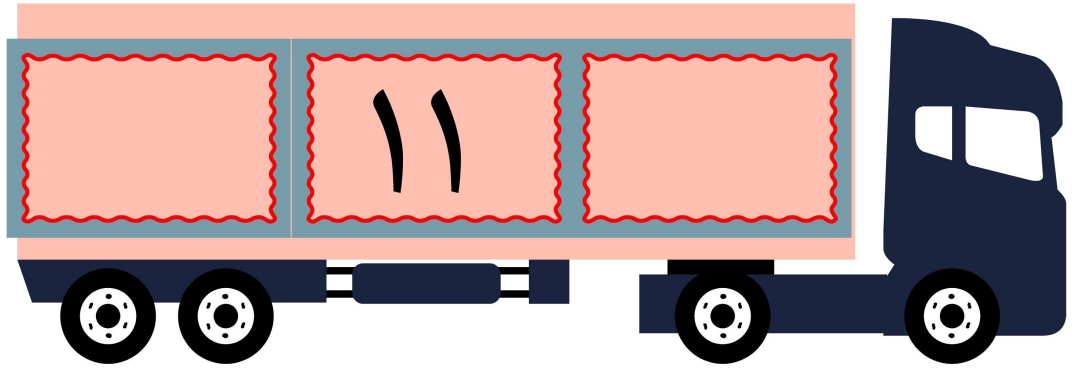
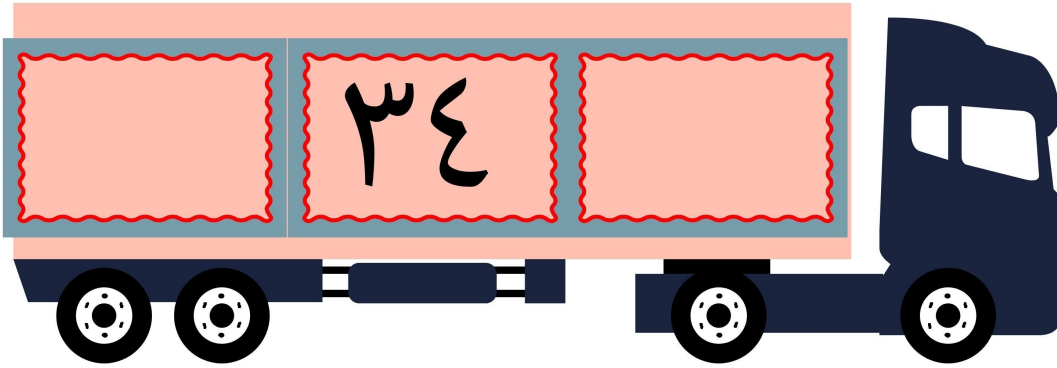
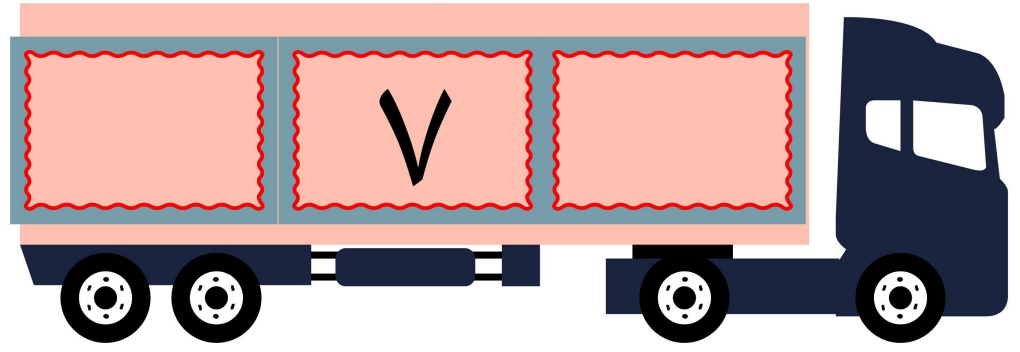


أكمل الشريط العددي













عد ثم أكتب العدد الصحيح





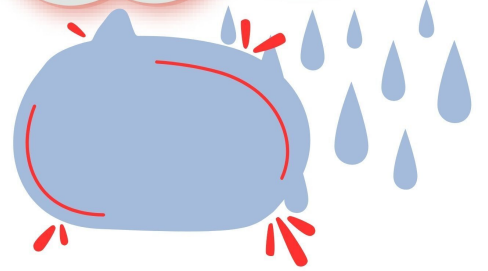
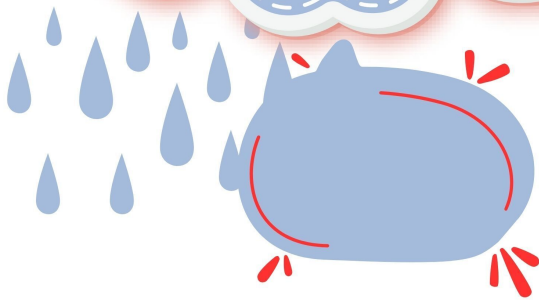

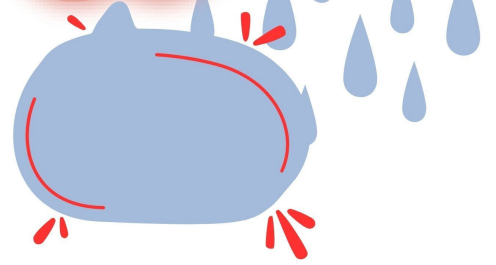

أكتب العدد السابق والعدد التالي













أرسم مثلثات حسب العدد المطلوب



أكتب العدد التالي



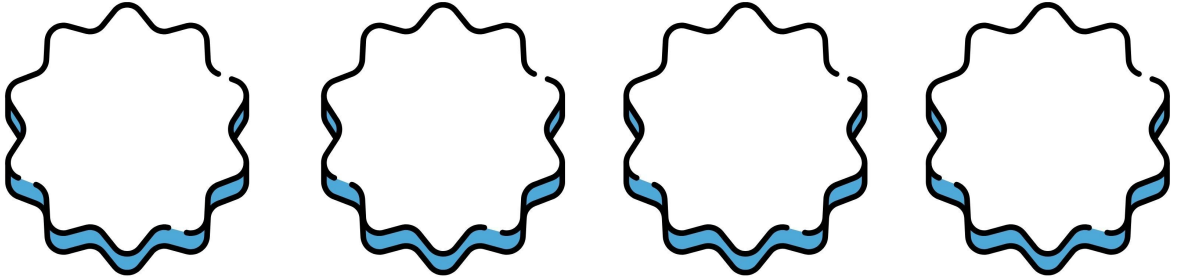
عد .. ثم اكتب الرقم الصحيح



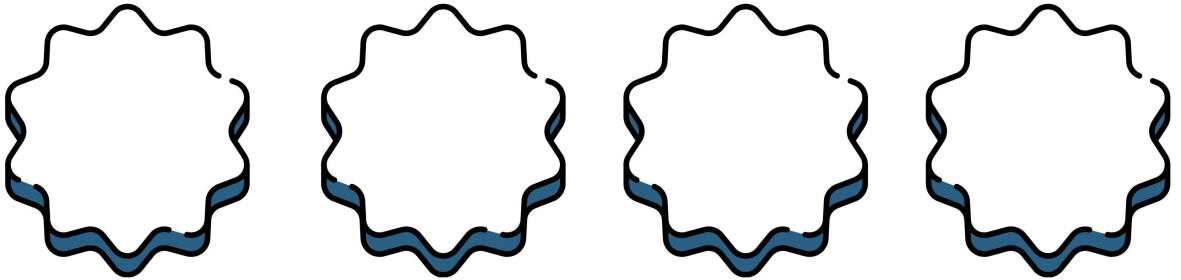
عد النقاط ثم صل بالعدد الصحيح



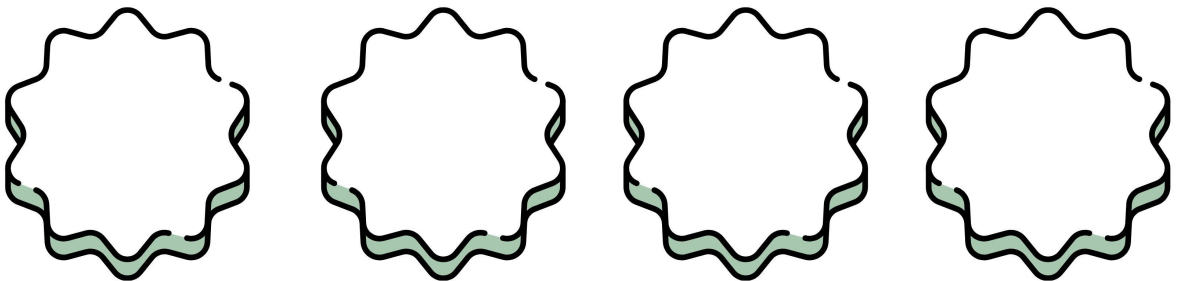
٧٥ - ١١ - ٤٦ - ٩٩



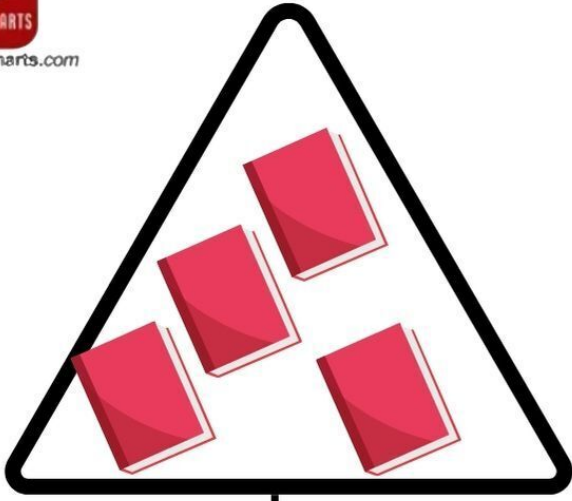
٥١ - ٩٢ - ٧٣ - ٤١



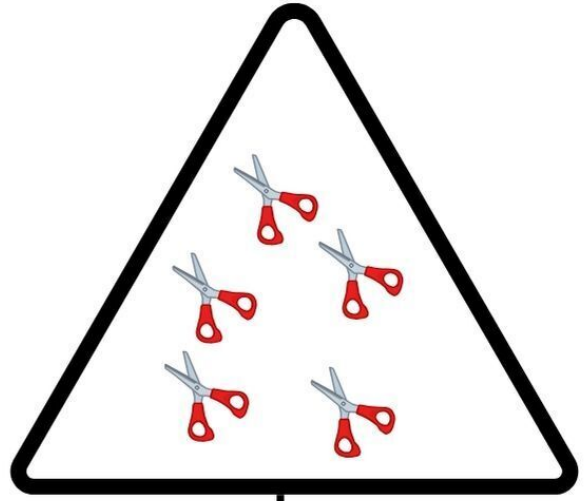
٣٤ - ١٠٠ - ٩٨ - ٦٥



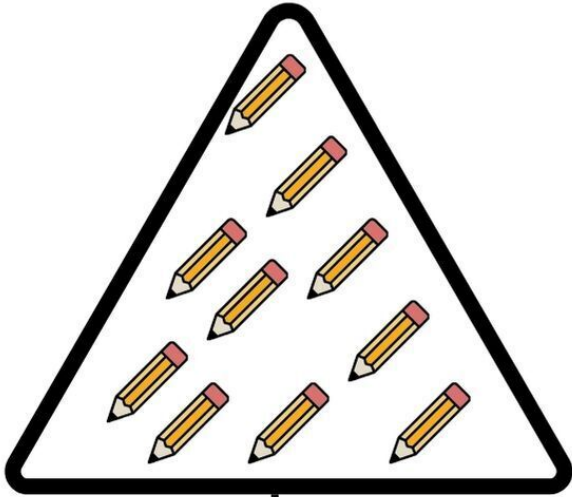
رتب الاعداد ترتيب تنازلي



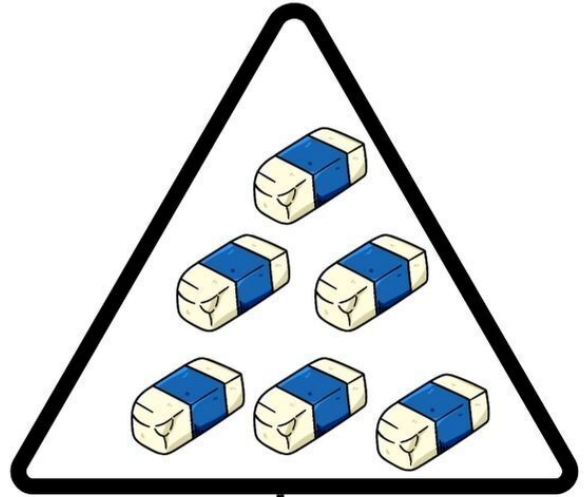
۱ ۴ ۳



۰ ۶ ۴







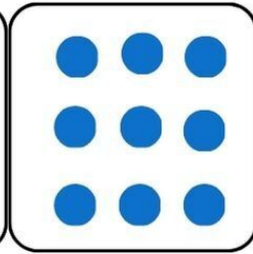





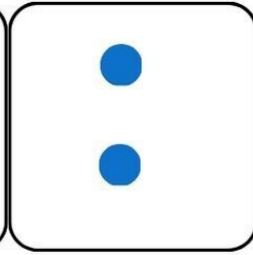







۱۰ ۶ ۸







۹ ۷ ۶

لون بطاقات العدد المناسب



Count then write



ساعد الباص ليصل إلى المدرسة







www.shremarts.com




أرسم نقاط حسب المطلوب




٧ ٣ ١




٨ ٧ ٦



٩ ٣ ١٢



٦ ٦ ٧






١ ٦ ٩







٥ ٦ ٤

عد ثم أختَر الرقم المناسب






عد كل مجموعة ثم صل بالمناسب



أكمل الارقام الناقصة

۳۵ - ۵ - ۶۰ - ۶۳







۶۱ - ۴۱ - ۹ - ۴۳



۴۵ - ۱۰ - ۵۳ - ۳



رتب الاعداد ترتيب تصاعدي



ضع دائرة حول العدد الاصغر



٣ - ٣ - ٩



٧ - ١٥ - ١٥



٨ - ٨ - ٤



١٥ - ٥ - ٥



٣٠ - ٣١ - ٣٠



٦٥ - ٦٥ - ٤٥

ضع دائرة حول العدد المختلف ثم اكتبه