20 | | 22 | |

| | 25 | | 27 |

28 | 29 | | |

32 | | 34 | |

| 37 | 38 | |

Complete the missing numbers in sequence.

SHREM ARTS
www.shremarts.com

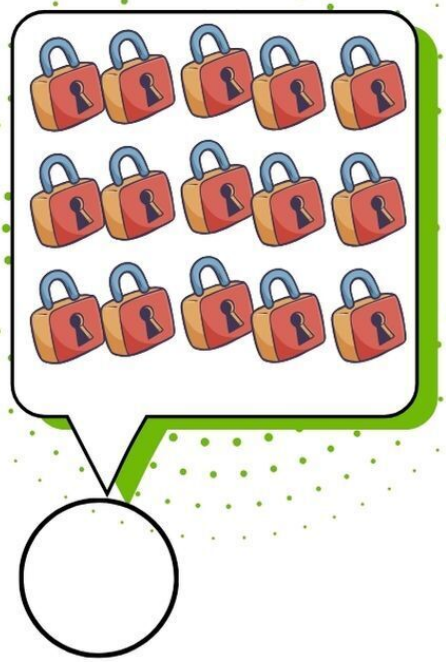

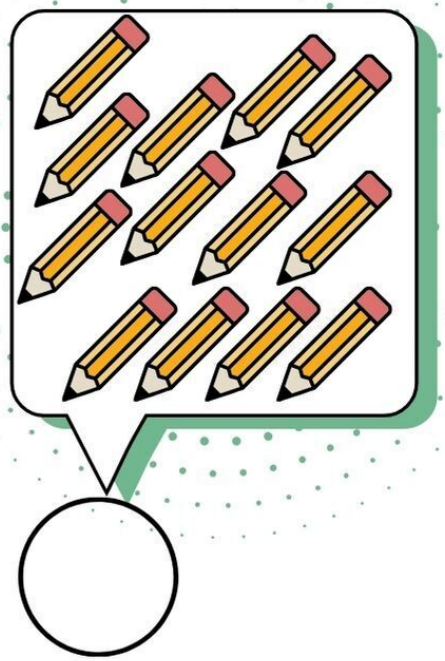

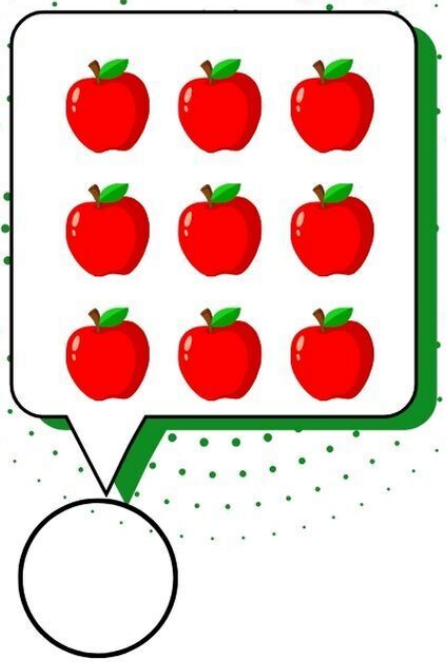

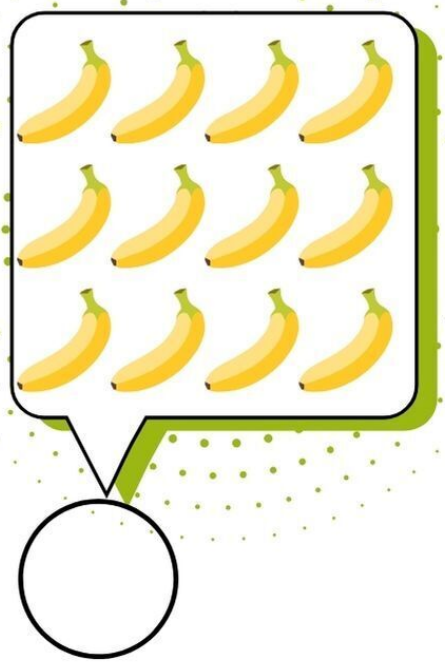

Count then write the correct numbers

SHREM ARTS
www.shremarts.com

99

82

76

15

Write the previous number and the next number

SHREM ARTS
www.shremarts.com

33

84

19

56

81

Write the previous number

SHREM ARTS
www.shremarts.com

7

6

3

5

Draw circles according to the required number.

SHREM ARTS
www.shremarts.com

٥٦ 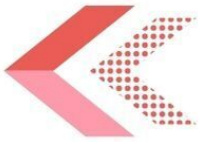 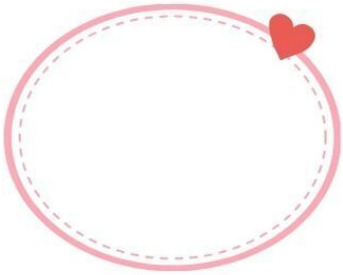

١٢ 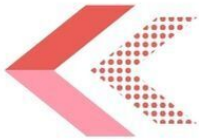 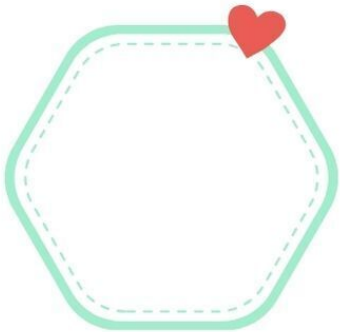

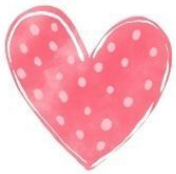

٨٤ 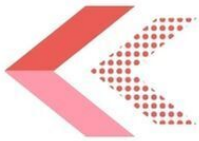 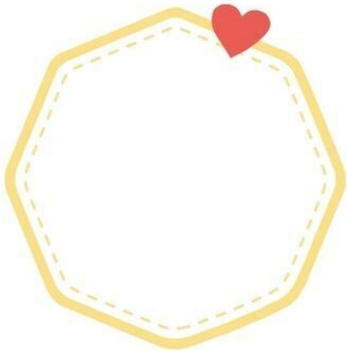

٨١ 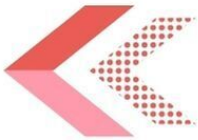 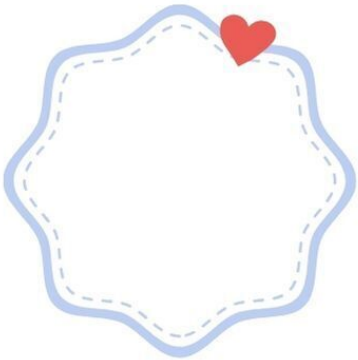

٢٠ 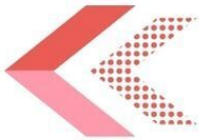 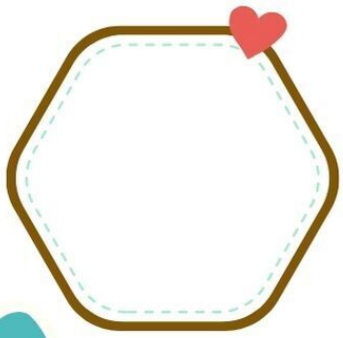

أكتب العدد التالي

SHREM ARTS
www.shremarts.com

56

12

84

81

20

Write the next number

SHREM ARTS
www.shremarts.com

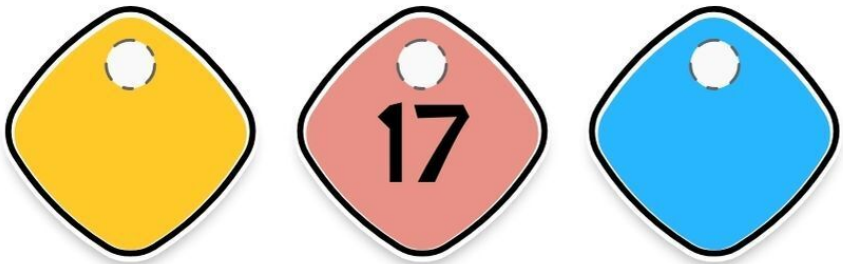

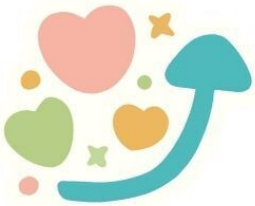

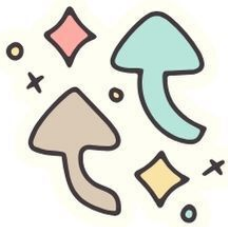

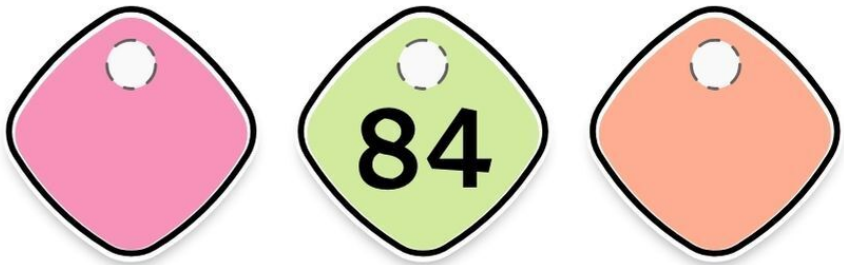

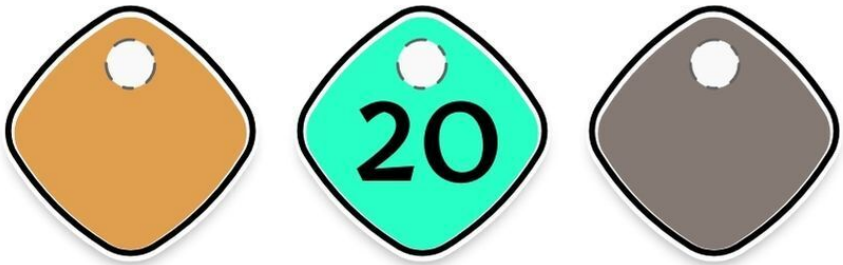

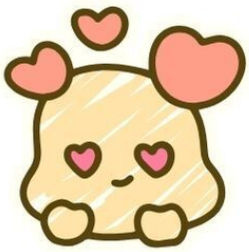

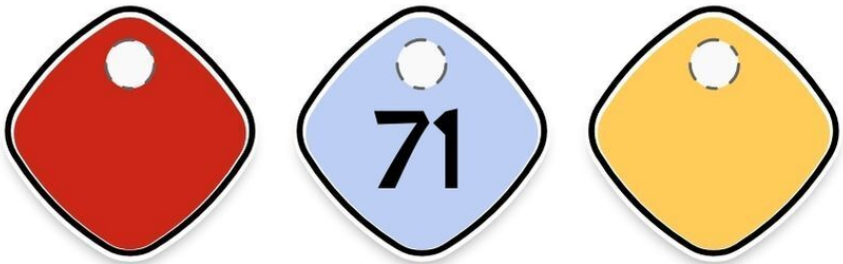

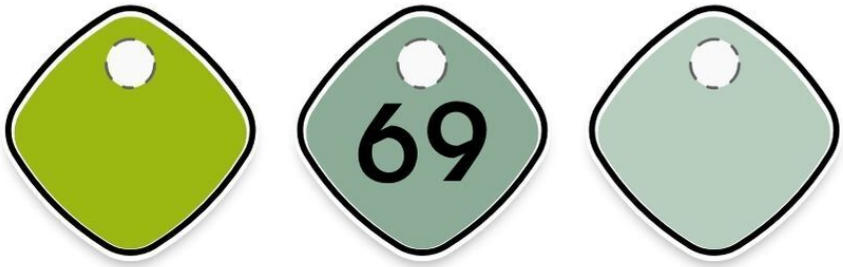

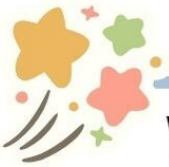

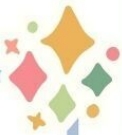

Write the next number and the previous number

SHREM ARTS
www.shremarts.com