٣

٩

٥

٤

٨

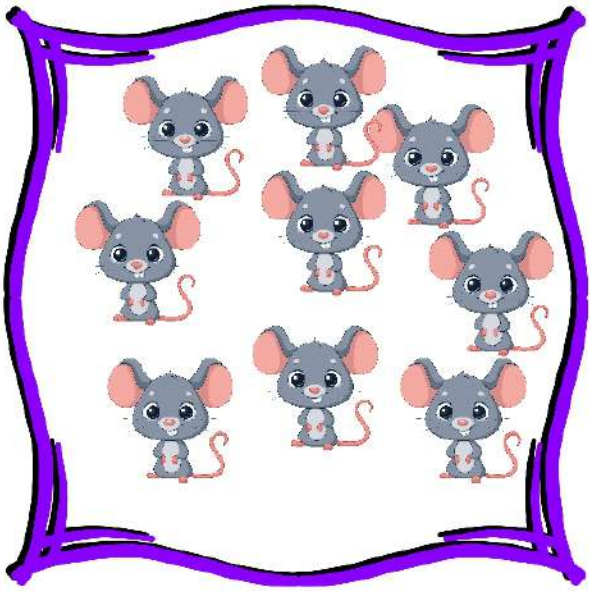

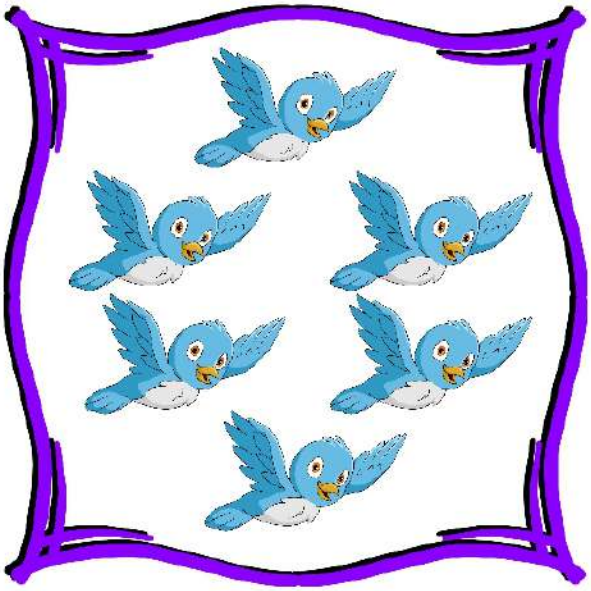

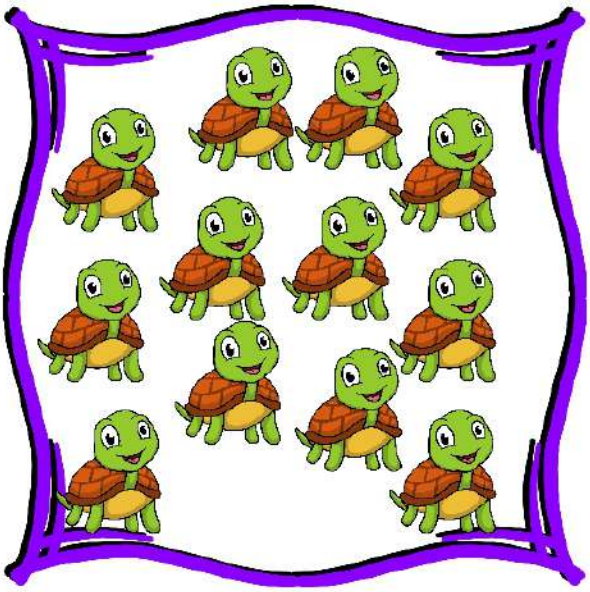

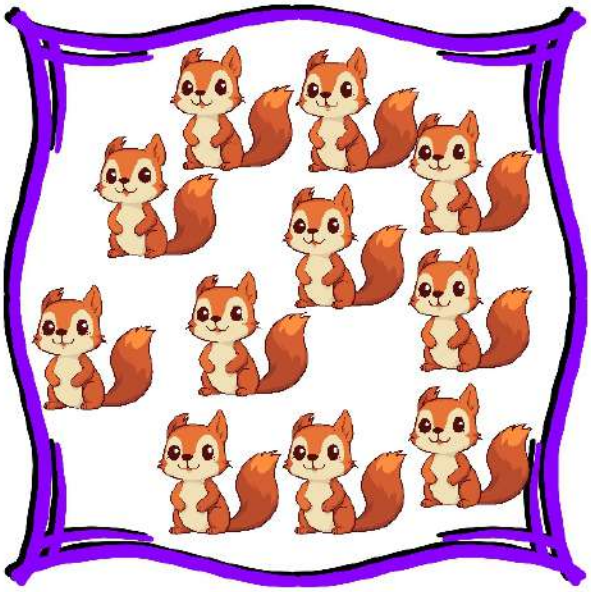

ارسم حسب الرقم المطلوب

SHREM ARTS
www.shremarts.com

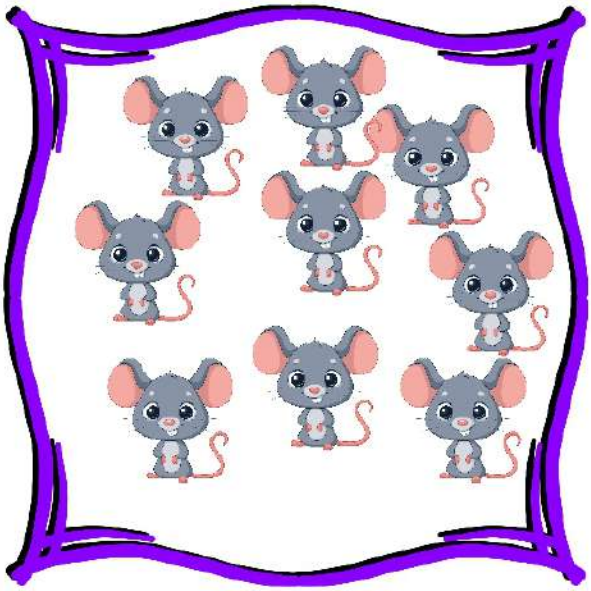

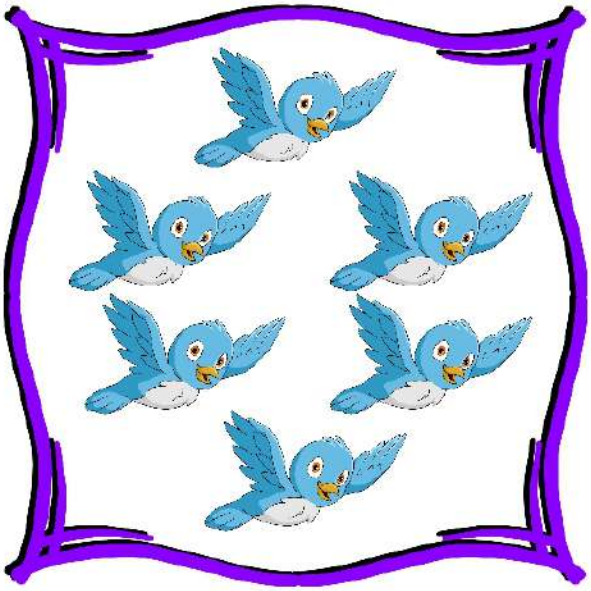

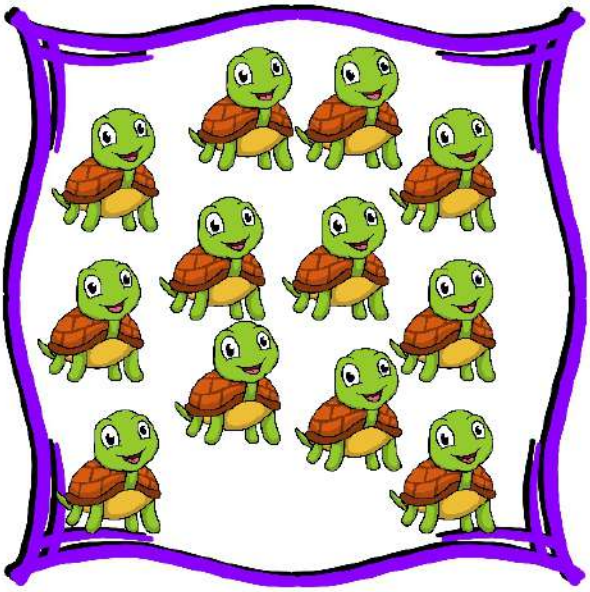

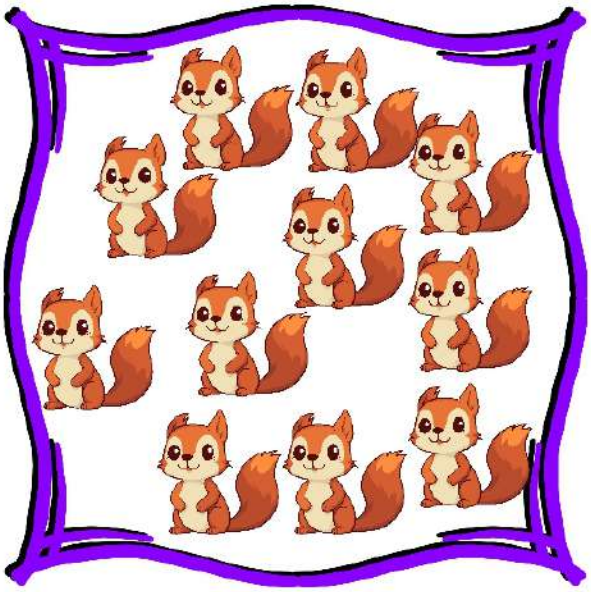

عد الكائنات ثم اكتب الناتج

SHREM ARTS
www.shremarts.com

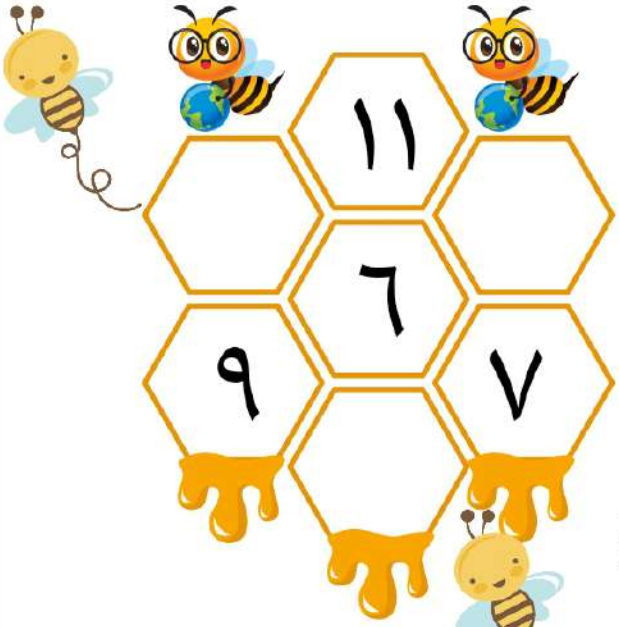

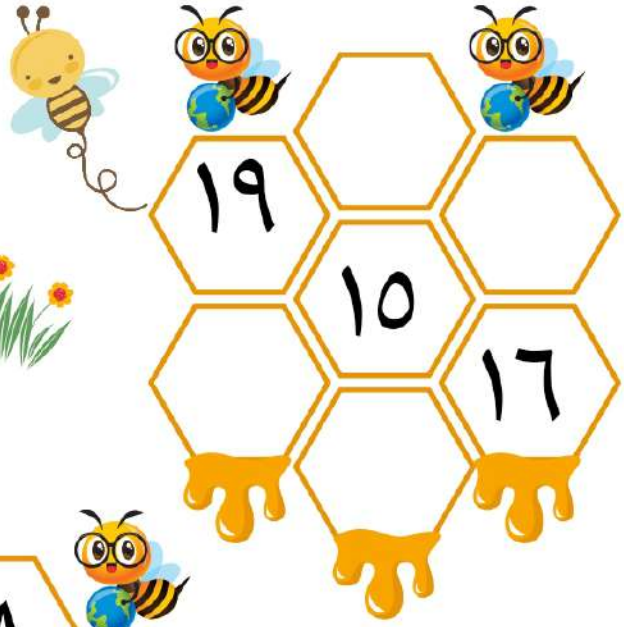

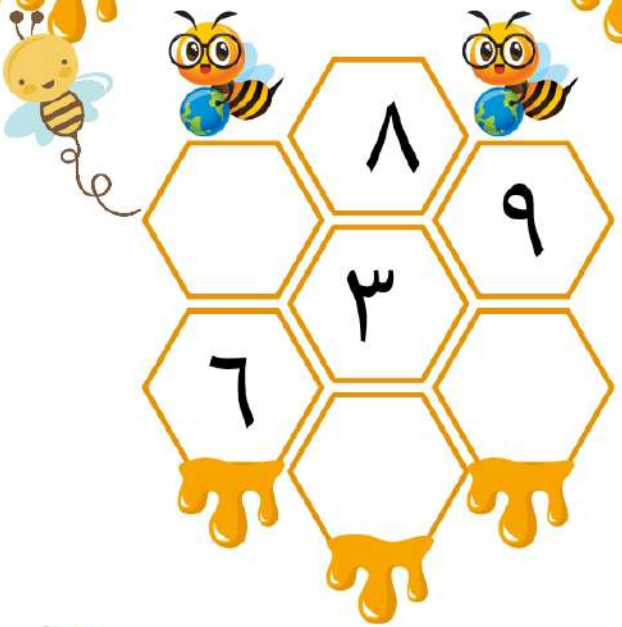

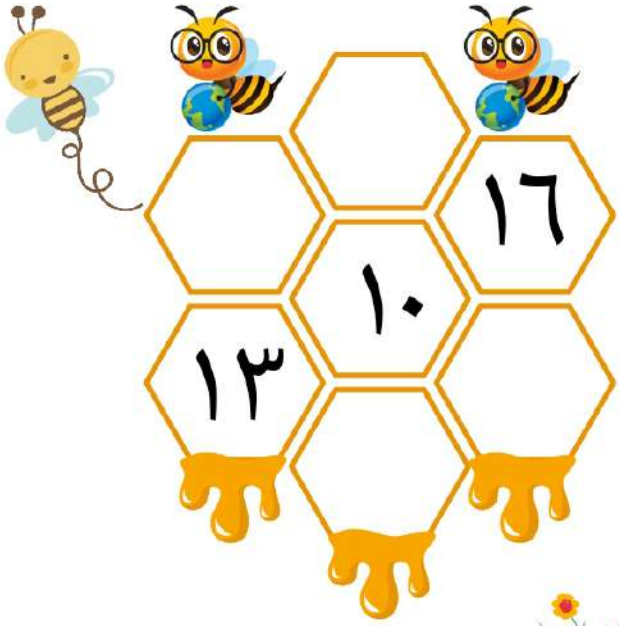

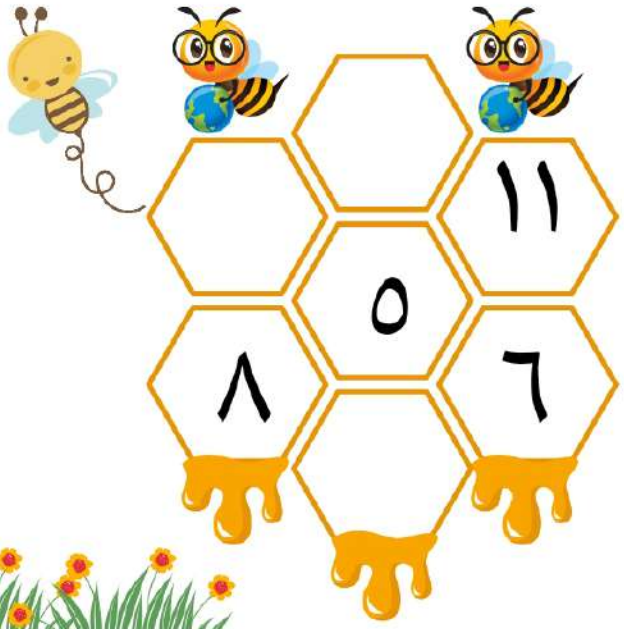

عد الكائنات ثم اكتب الناتج

SHREM ARTS
www.shremarts.com

أكمل الاعداد الناقصة في كل مجموعة

SHREM ARTS
www.shremarts.com

١٥		١٧	
	٢٠		
٢٣			٢٦
	٢٨	٢٩	
٣١			٣٤
	٣٦		

أكمل الاعداد الناقصة

SHREM ARTS
www.shremarts.com

٣

٦

٤

١

٥

أكتب الارقام بالحروف

SHREM ARTS
www.shremarts.com

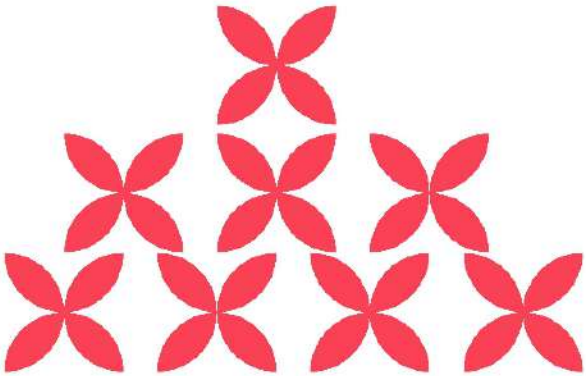

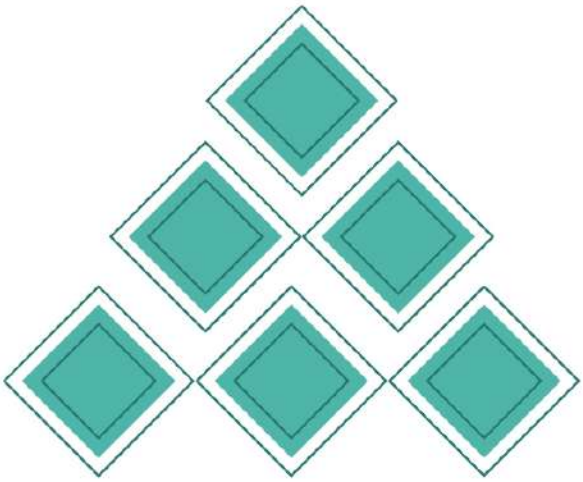

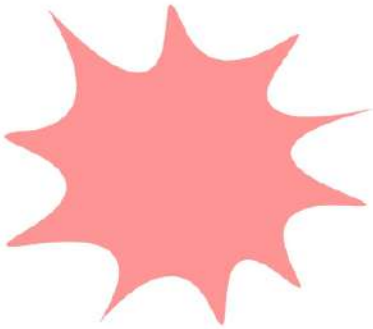

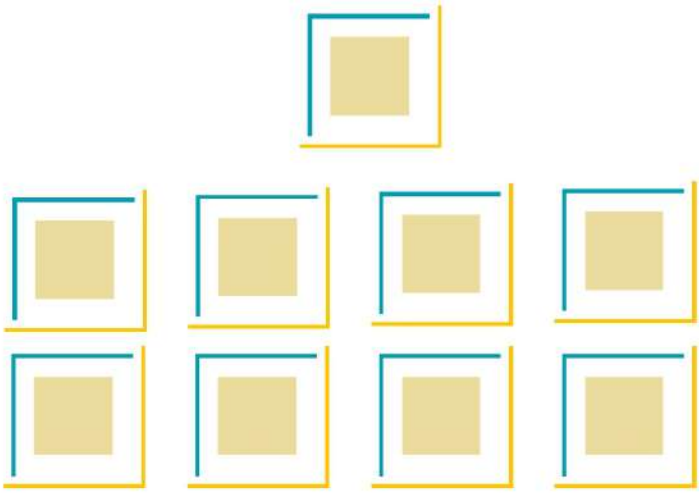

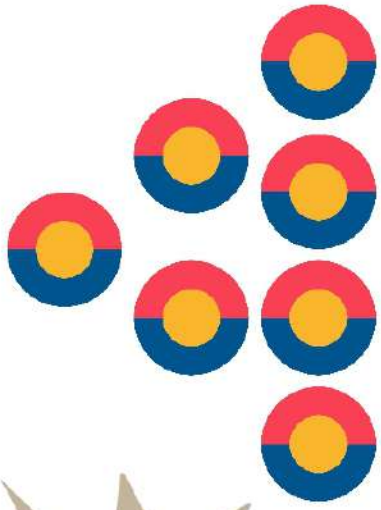

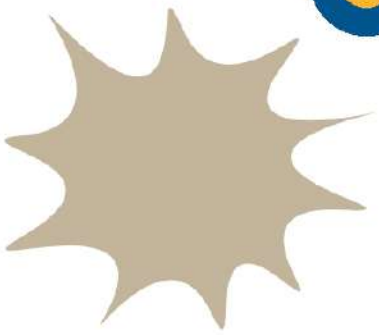

عد الاشياء ثم اكتب الرقم المناسب

SHREM ARTS
www.shremarts.com

١٠				١٤	
		١٨			
٢٢				٢٦	
		٣٠			٣٣
			٣٧		

اكمل الاعداد الناقصة

SHREM ARTS
www.shremarts.com

١٧

٣٥

٦٤

٧١

٨٦

اكتب العدد التالي

SHREM ARTS
www.shremarts.com

٤٤

٣٧

٦٣

٨٣

١٦

اكتب العدد السابق والعدد التالي

SHREM ARTS
www.shremarts.com