٩٨

١٩

٣٠

٧٧

٨٦

٢٦

٩٤

٦٧

أكتب العدد التالي

SHREM ARTS
www.shremarts.com

١٥ - ١٦

٦٦ - ١٦

٢٣ - ٦٢

٧٨ - ٧٠

٩٦ - ٨٣

٢٥ - ٥٢

٩٥ - ٥٦

٨٣ - ٨٥

٢٣ - ١٦

٦٧ - ٢٥

ارسم دائرة حول العدد الاكبر

SHREM ARTS
www.shremarts.com

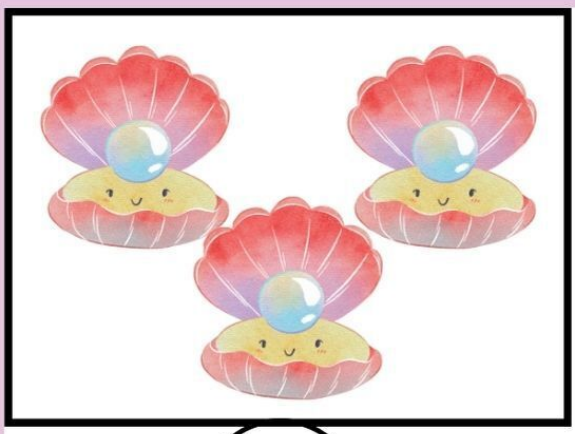

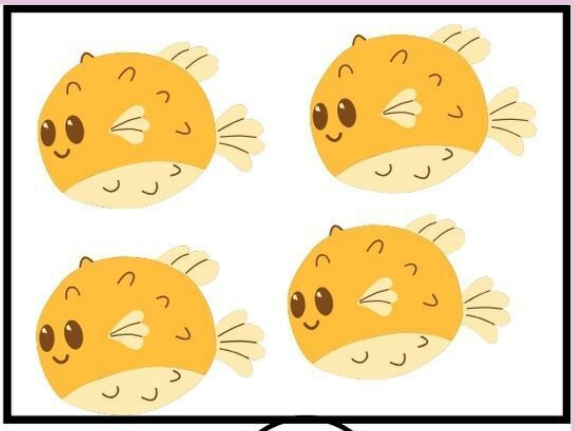

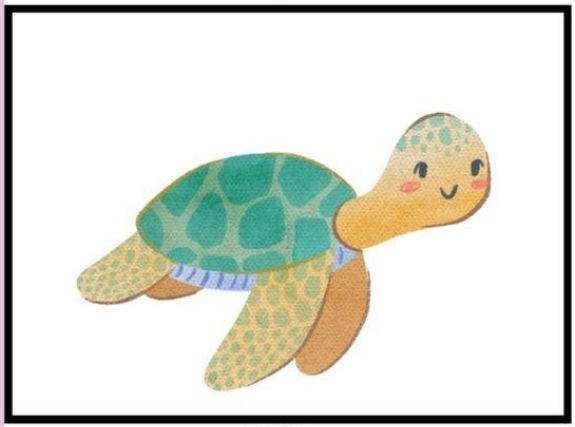

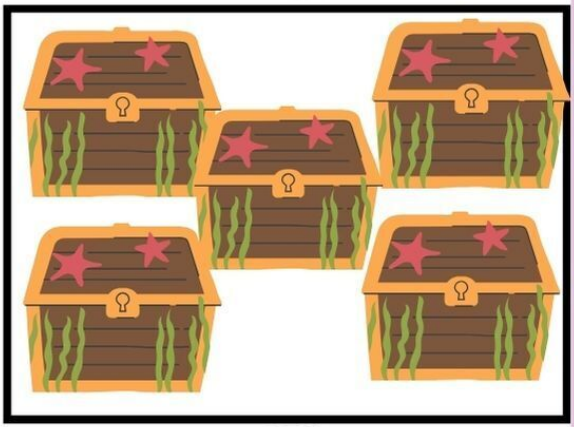

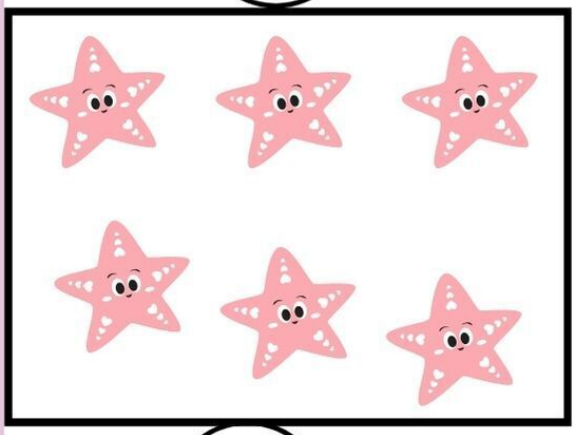

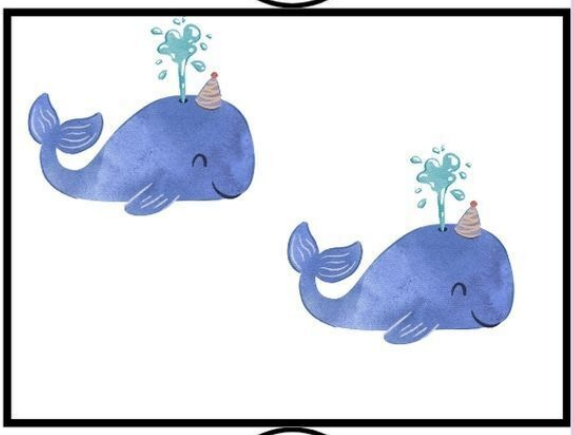

اكتب الرقم الصحيح

SHREM ARTS
www.shremarts.com

٣٢ - ٥٠ - ٥٠

٥٦ - ٥٦ - ١٥

٤٢ - ٤٥ - ٤٢

٢٤ - ٢٣ - ٢٤

٩ - ٩٥ - ٩

١٦ - ٥٦ - ١٦

٧٦ - ٤٥ - ٤٥

٧٢ - ٧٢ - ٩٨

٤٠ - ٩٩ - ٤٠

ضع دائرة حول العدد المختلف

SHREM ARTS
www.shremarts.com

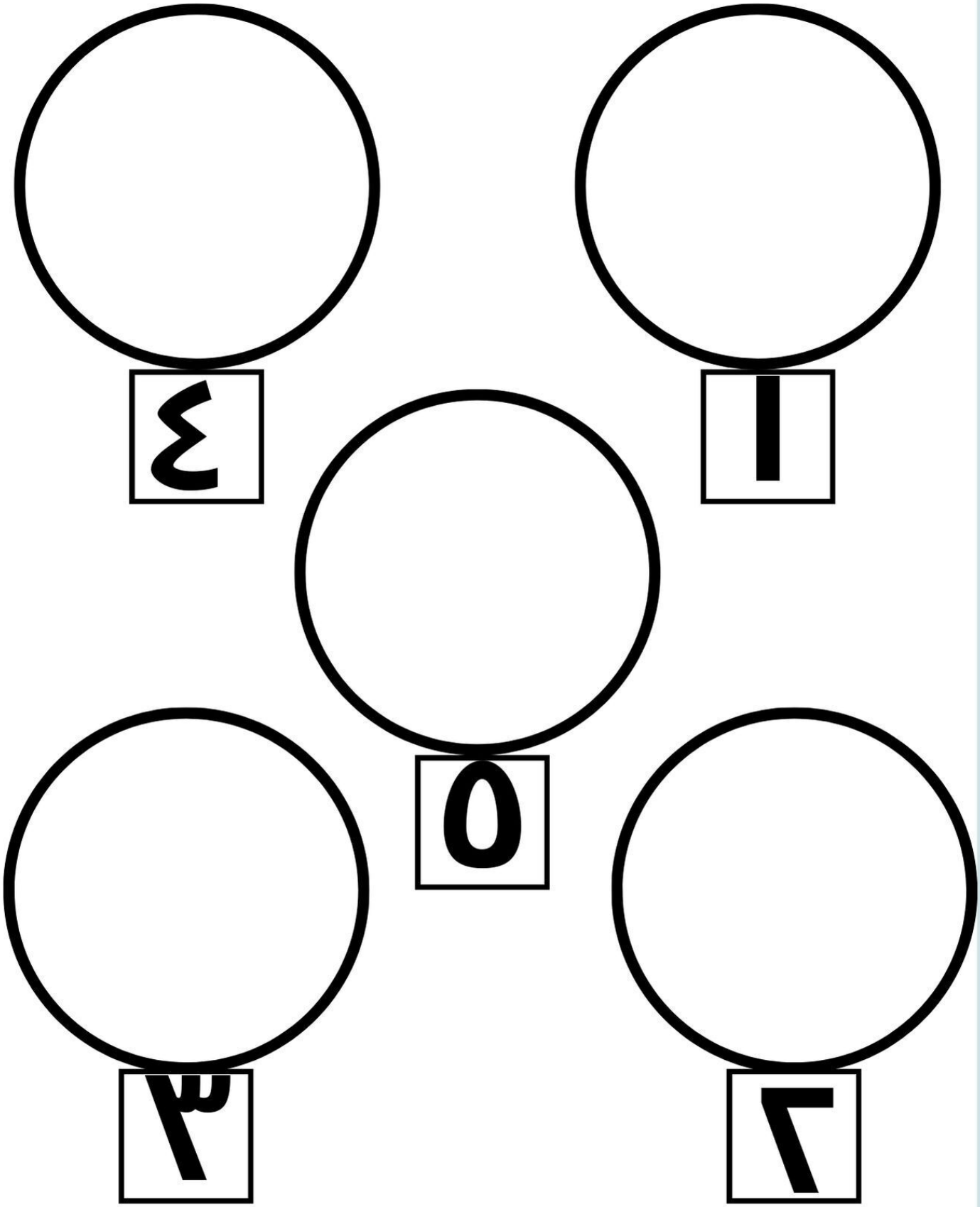

ارسم مربعات داخل كل دائرة حسب العدد المطلوب

SHREM ARTS
www.shremarts.com

١٥

٩٠

١٣

٧٨

٦١

٧٦

أكتب العدد السابق و العدد التالي

SHREM ARTS
www.shremarts.com

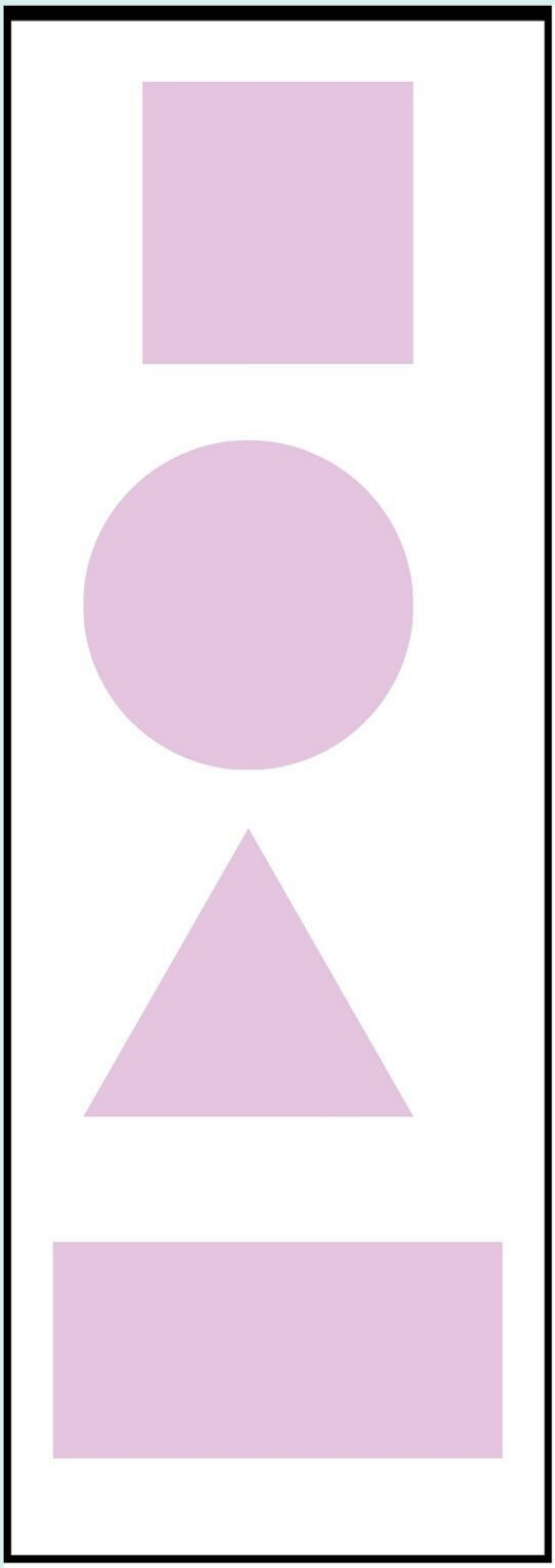

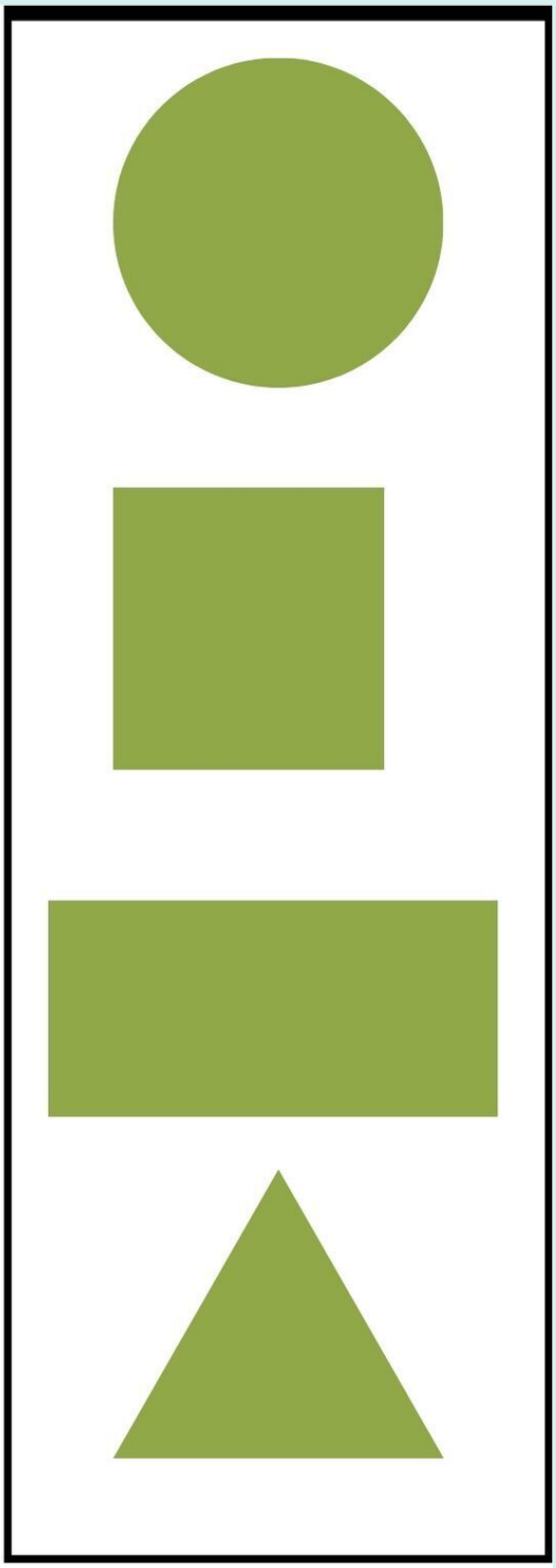

صل

SHREM ARTS
www.shremarts.com

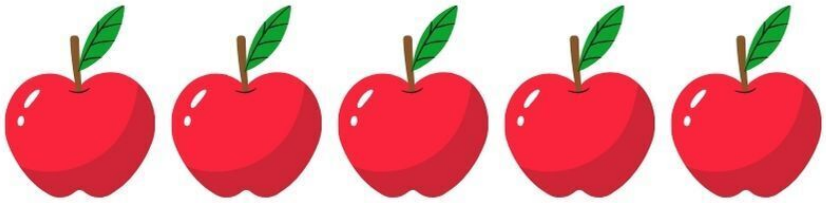

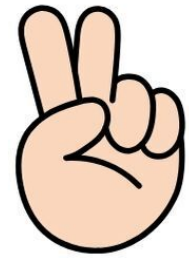

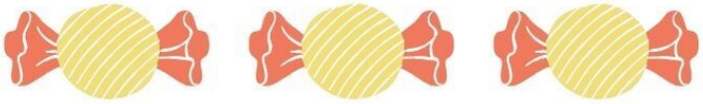

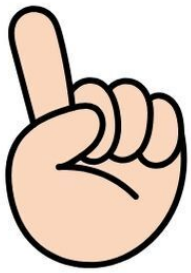

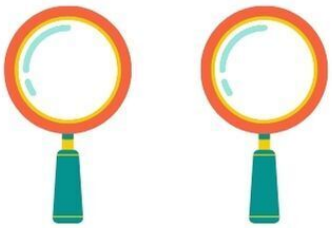

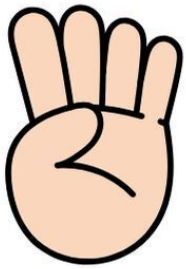

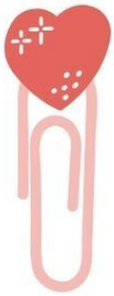

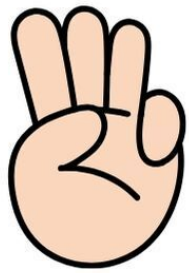

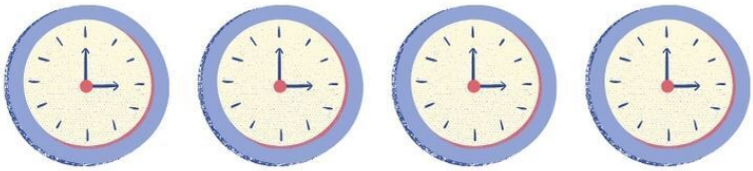

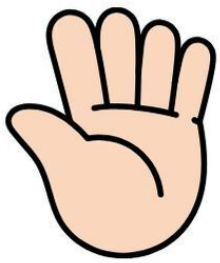

عد ثم صل بالعدد الصحيح

SHREM ARTS
www.shremarts.com

١٠ ٥ ١ ٨

٧ ٣ ٢ ٦

١١ ١٩ ١٧ ١٣

٩ ٣ ٥ ٦

١٥ ١٤ ١١ ٢٠

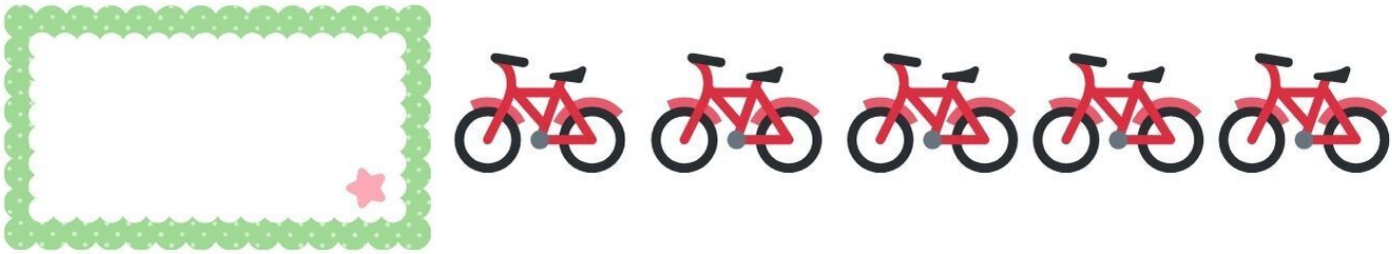

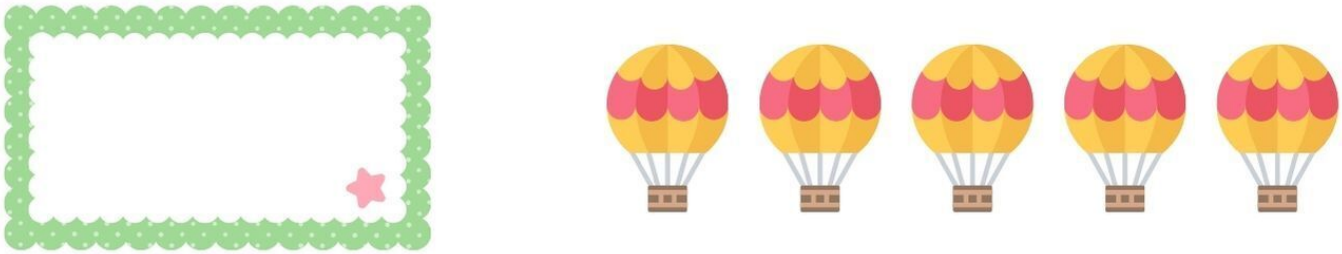

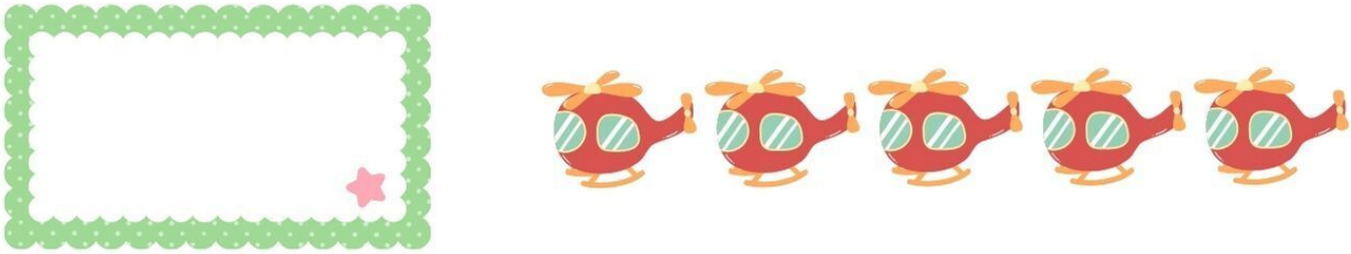

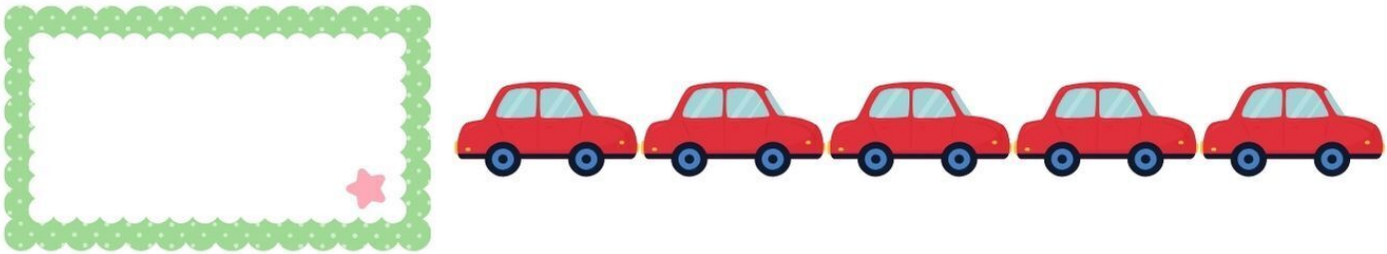

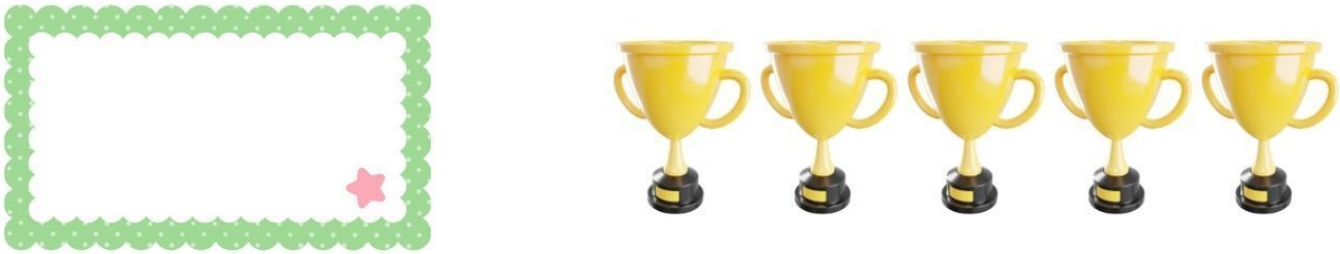

لون الرقم الأصغر

SHREM ARTS
www.shremarts.com

عد ثم اكتب الناتج

SHREM ARTS
www.shremarts.com

١٠ ٥ ١ ٨

٧ ٣ ٢ ٦

١١ ١٩ ١٧ ١٣

٩ ٣ ٥ ٦

١٥ ١٤ ١١ ٢٠

لون الرقم الأكبر

SHREM ARTS
www.shremarts.com

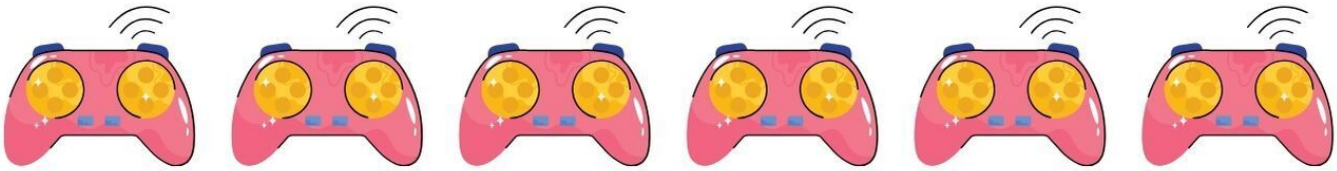

٥	٦	٧

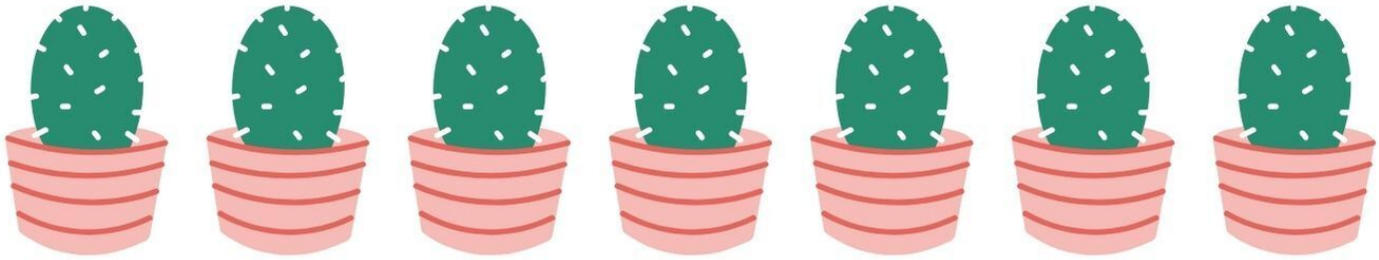

٥	٦	٧

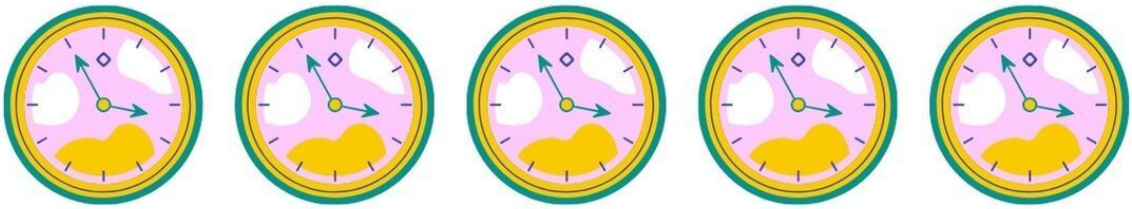

٥	٦	٧

عد ثم ظلل العدد المناسب

SHREM ARTS
www.shremarts.com

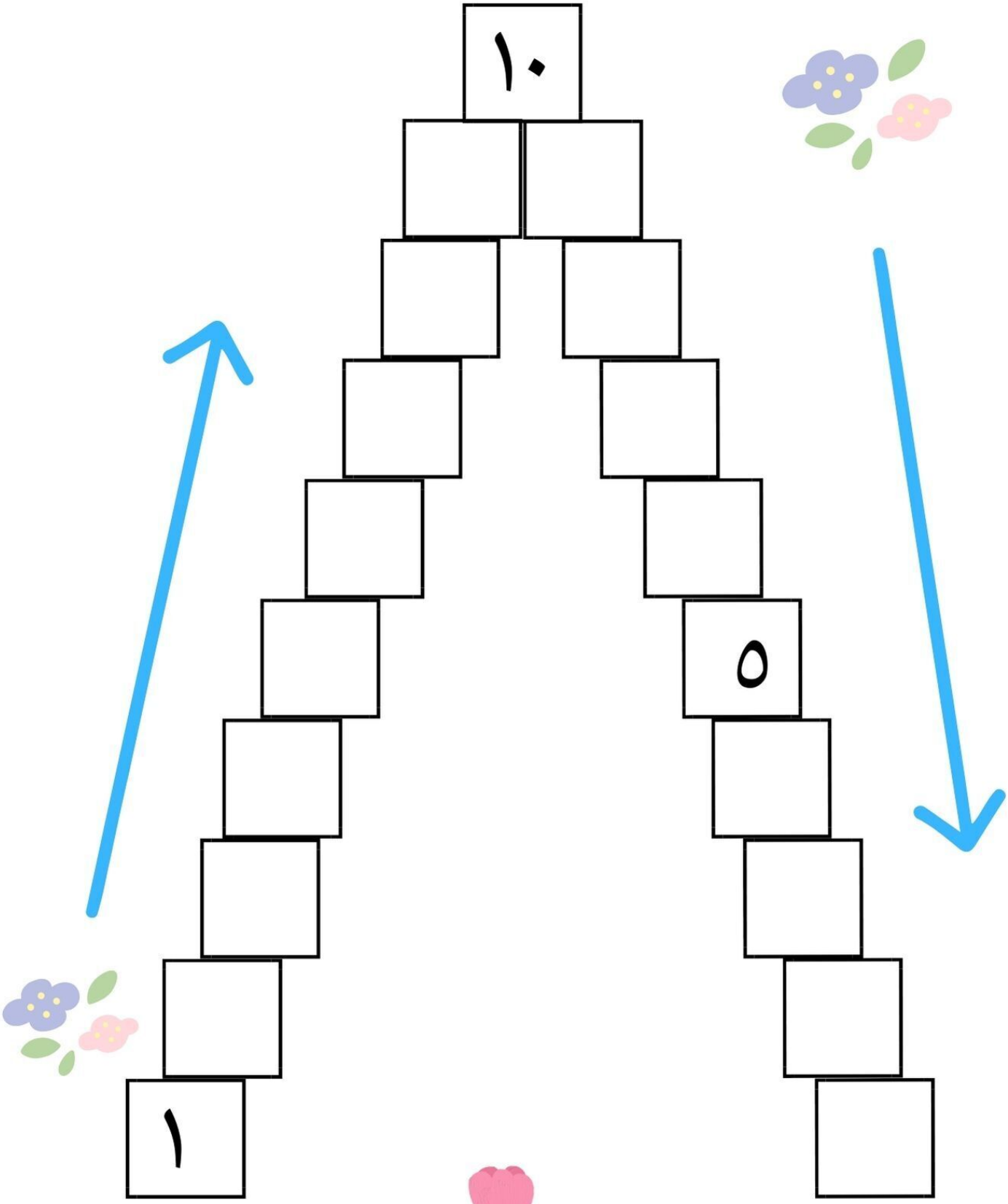

عد ثم أكمل العدد

SHREM ARTS
www.shremarts.com