٦٥		٥٥
٩		٣
١٥		١٥
٣+ ٢		٩+٤
٢٣		٢٠

ضع علامة < ، > ، =

SHREM ARTS
www.shremarts.com

٣٥ ..... ٢٤ ..... ٤٩ ..... ٣٨ ..... ١٧ ..... ١٦ ..... ٢٤ .....

أوجد القيمة المكانية للرقم المحاط بالدائرة

SHREM ARTS
www.shremarts.com

٣٥ _ ٤ _ ١ _ ١٣ _ ٤١

٣٠ _ ٣ _ ٧ _ ١٥ _ ٤

١٨ _ ١١ _ ٩ _ ٧ _ ٤٥

رتب الاعداد ترتيبا تنازليا

SHREM ARTS
www.shremarts.com

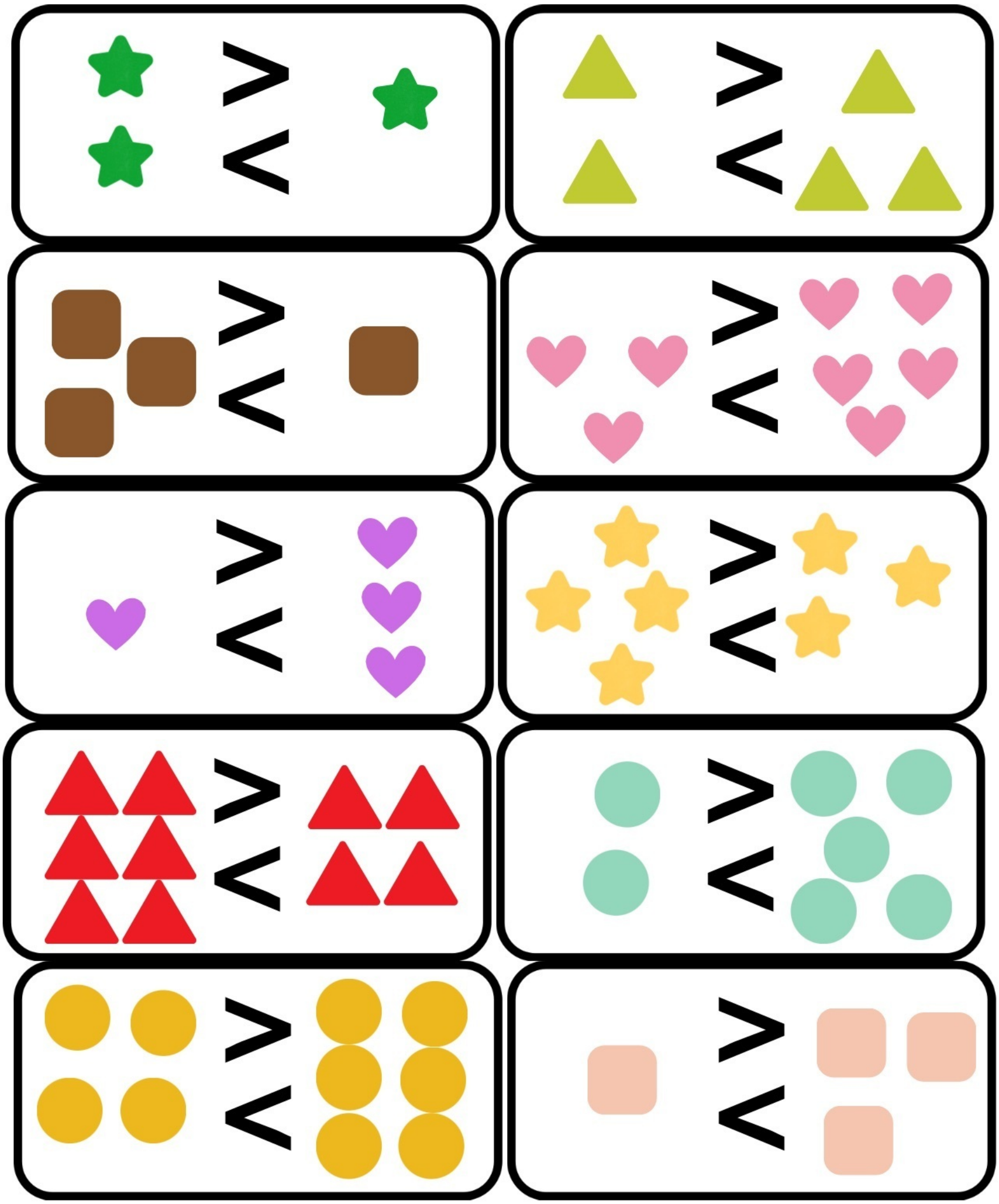

ضع دائرة حول العلاقة المناسبة

SHREM ARTS
www.shremarts.com

SHREM ARTS
www.shremarts.com

	١٦	

	٧	

	٣١	

	٥	

	٢٥	

	١٠	

اكتب العدد السابق والعدد التالي

٩ - ٥ - ١

٧ - ٨ - ٩

٣٠ - ٤٠ - ١٠

٣ - ٤ - ٥

٨ - ٧ - ١٠

١٧ - ١٩ - ٣٠

١ - ٣ - ٤

١٥ - ٥ - ١٠

١٠ - ٢٠ - ١١

٨ - ٥ - ٩

٣ - ١١ - ٧

٤ - ٧ - ١٠

٩ - ١٣ - ١٤

٣ - ٤ - ٨

ضع دائرة حول الرقم الاصغر

SHREM ARTS
www.shremarts.com

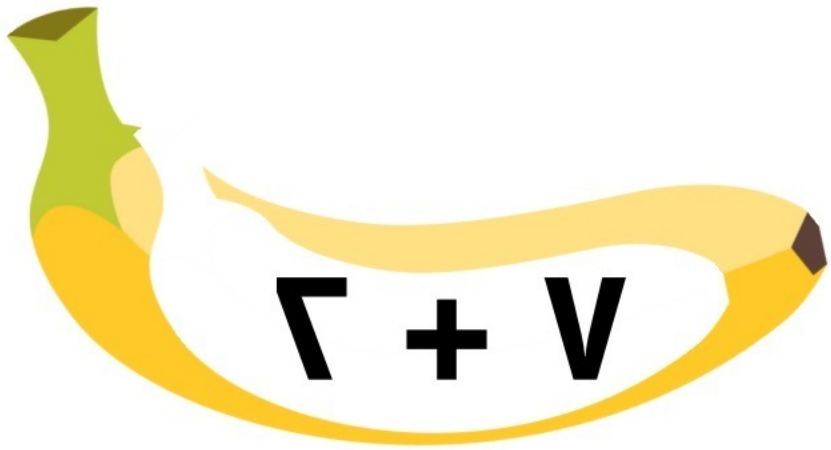

= ☐

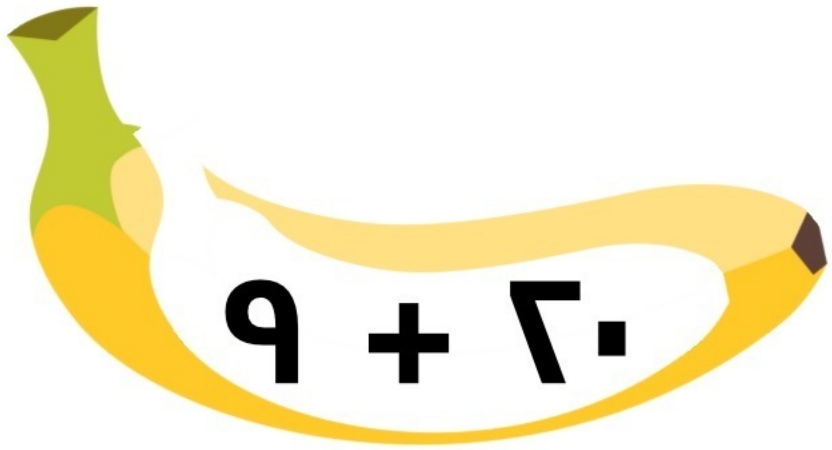

= ☐

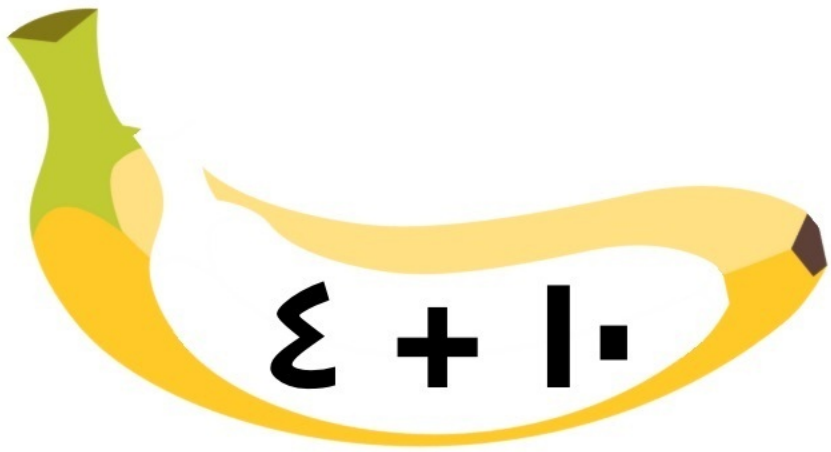

= ☐

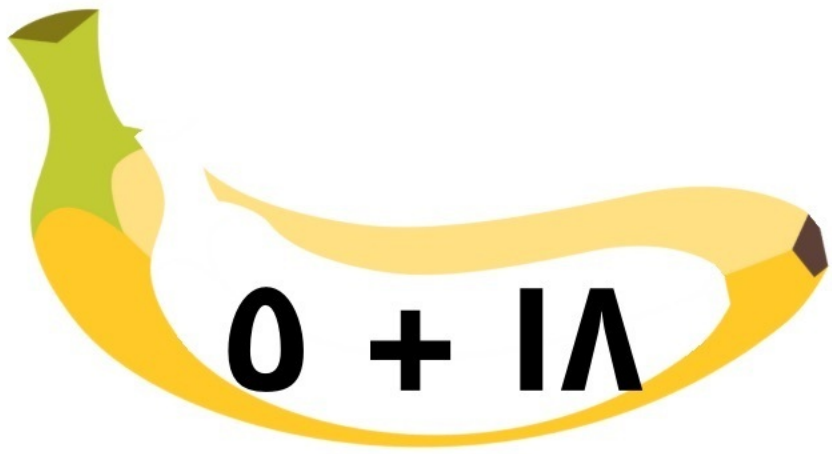

= ☐

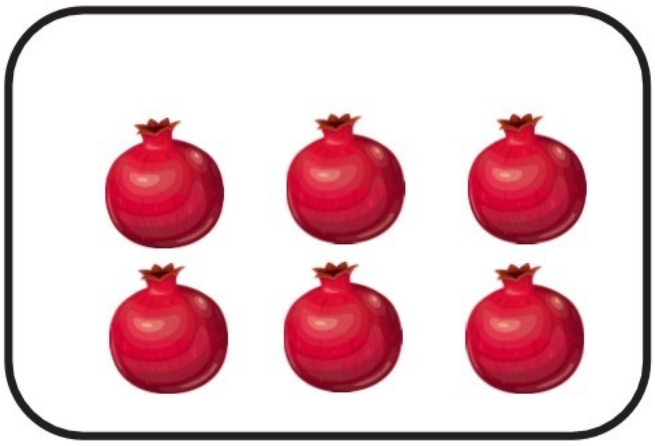

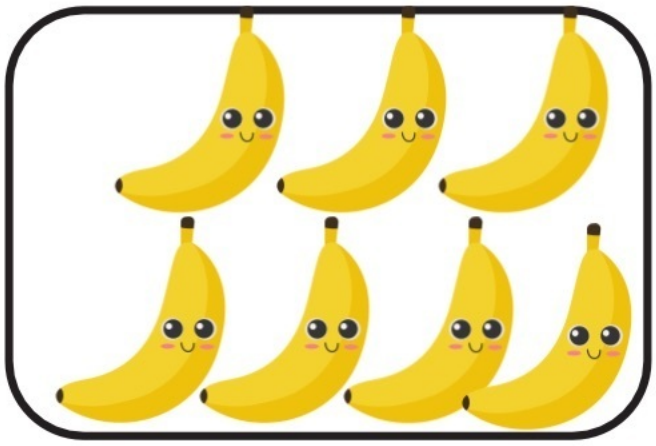

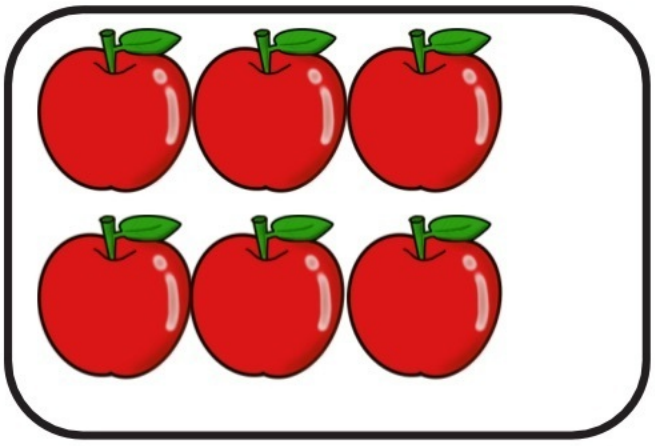

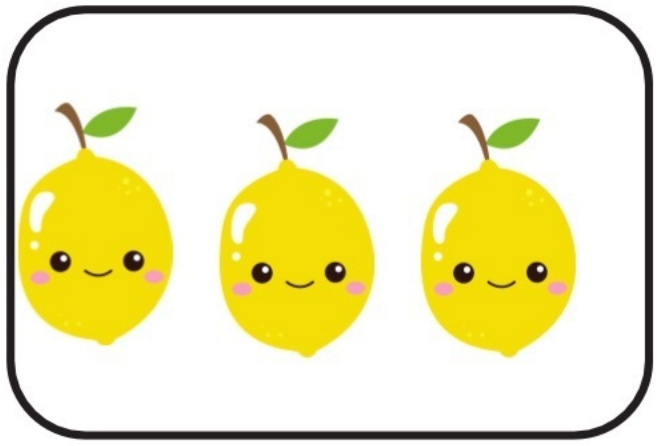

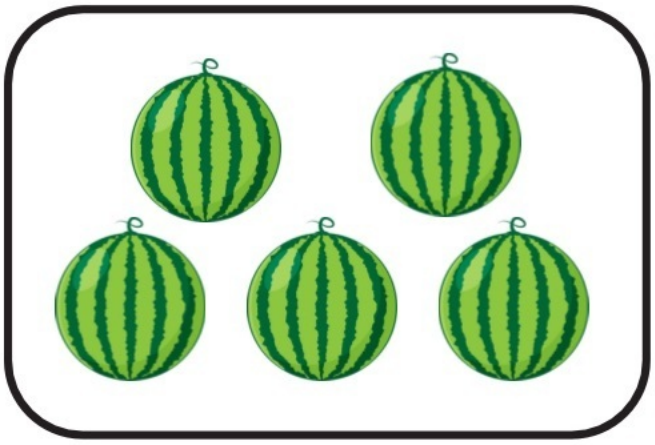

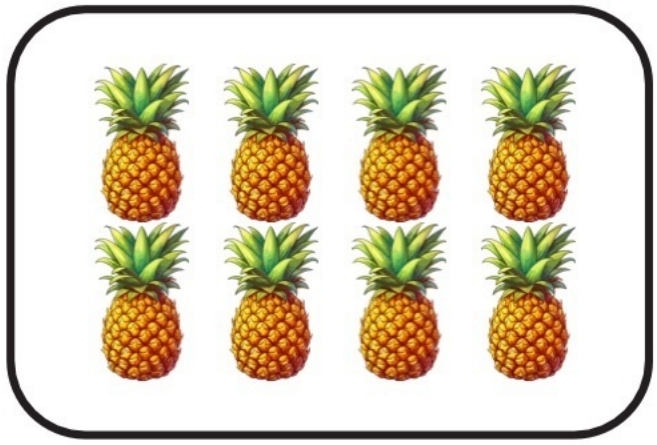

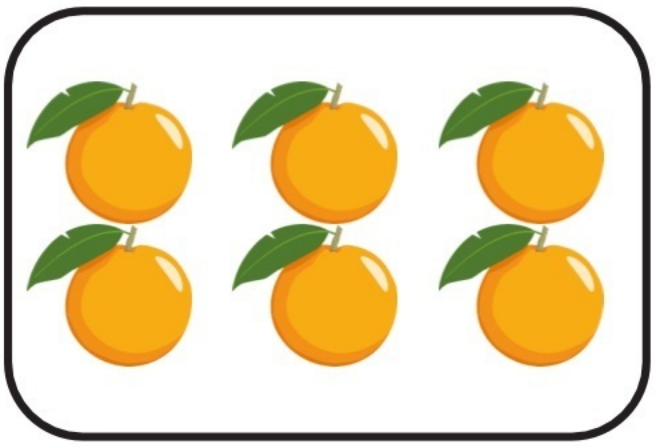

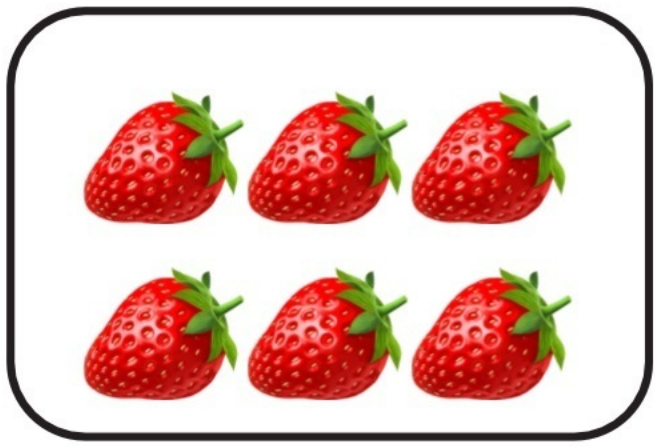

اجمع الارقام ثم اكتب الناتج الصحيح

SHREM ARTS
www.shremarts.com

ضع علامة < ، > ، =

SHREM ARTS
www.shremarts.com

SHREM ARTS
www.shremarts.com

٩ ٩ ٣ ٧

٥ ١٠ ٦ ٦

٧ ٣٠ ١ ٩

ضع علامة < , > , =

١٥
- ١٣

٣٦
- ٢٤

٦٦
- ٣٣

٢٦
- ١٢

٨٢
- ١٥

٧٤
- ٣١

٧٨
- ٦٤

٨٢
- ٤١

٧٥
- ٥٥

إطرح,, ثم أكتب الناتج الصحيح

SHREM ARTS
www.shremarts.com

SHREM ARTS
www.shremarts.com

	١٥	
	٣١	
	٤٦	
	١٩	
	٥٣	
	٣٧	

اكتب العدد التالي والعدد السابق

١٥ + ١٣ = ○

٣٥ + ١٦ = ○

٣٦ + ٩ = ○

٨ + ٤ = ○

اجمع ،، ثم أكتب الناتج الصحيح

SHREM ARTS
www.shremarts.com

SHREM ARTS
www.shremarts.com

٤٦
+ ٣٣
_____

٧٤
+ ١٥
_____

٢٦
+ ١١
_____

٥٢
+ ٥٢
_____

٦١
+ ٣٢
_____

٧٥
+ ١٢
_____

اجمع ,, ثم أكتب الناتج الصحيح

SHREM ARTS
www.shremarts.com

٧ ٣٠ ١٥ ٤

٨ ١٠ ١٦ ٥

١٩ ١٤ ٣٥ ٣

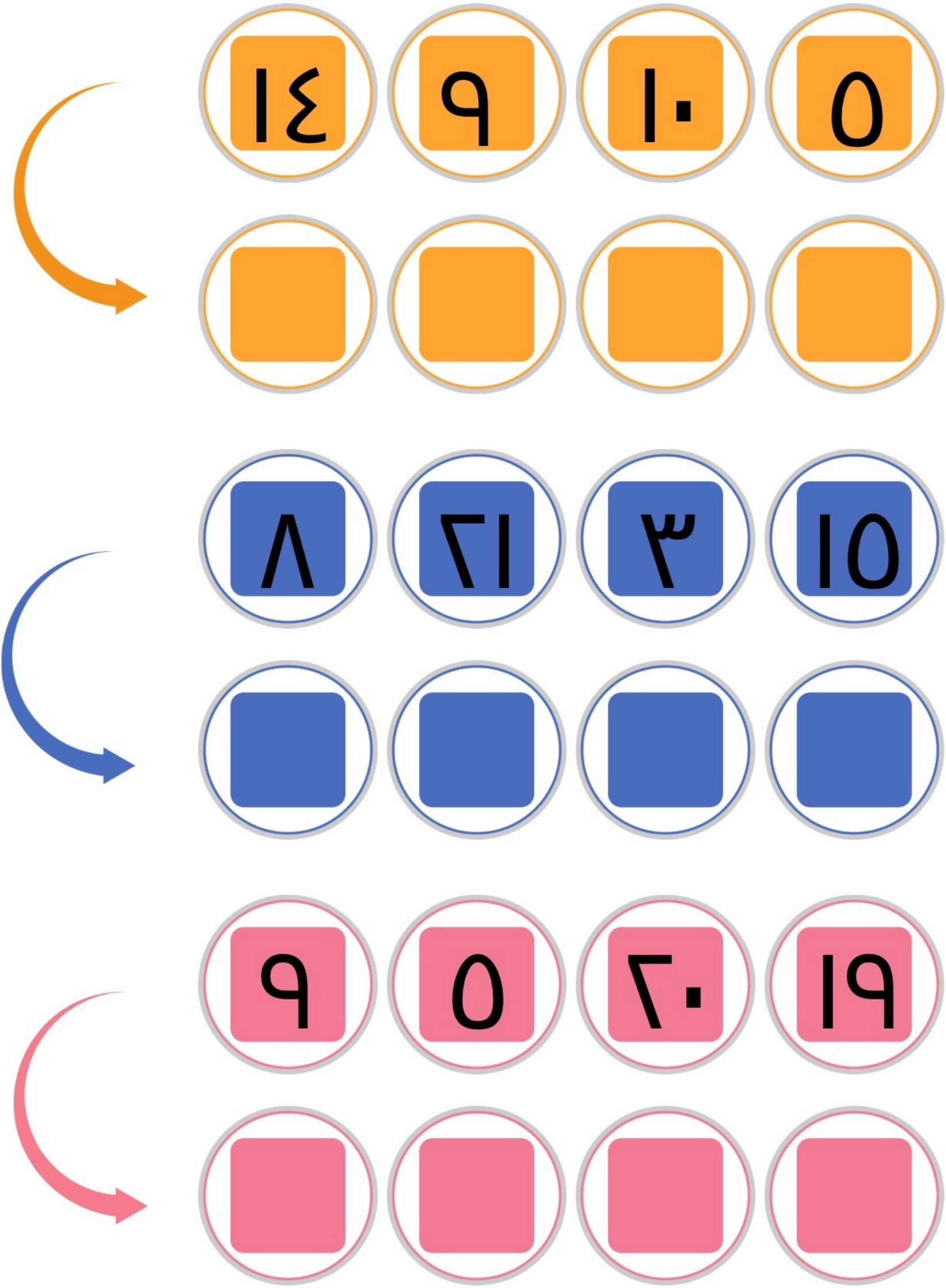

رتب الاعداد ترتيب تصاعدي

رتب الاعداد ترتيب تنازلي

SHREM ARTS
www.shremarts.com

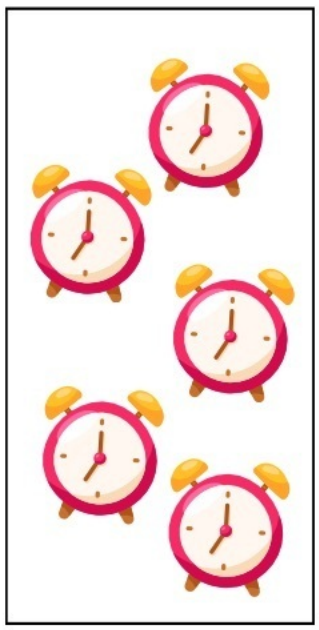

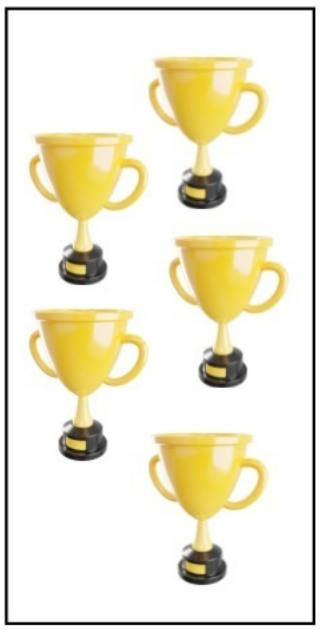

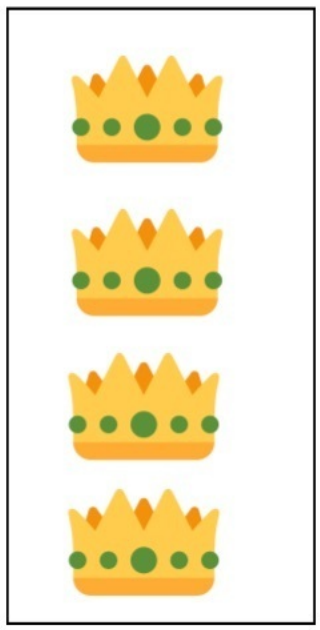

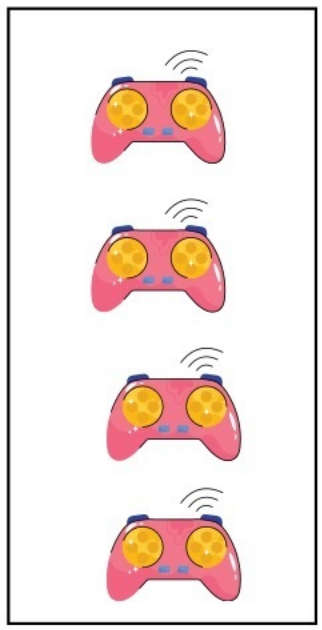

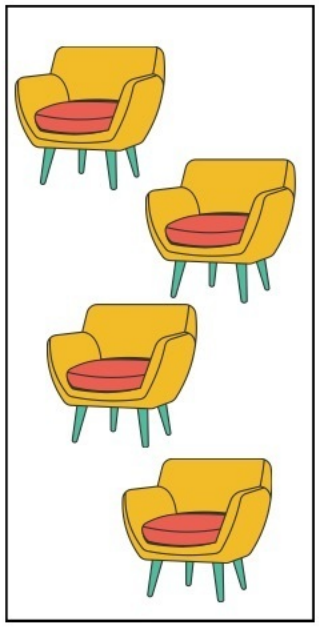

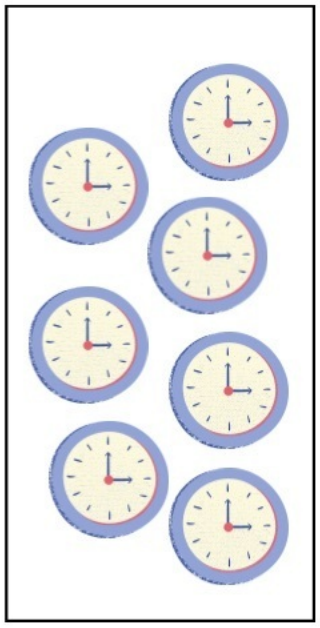

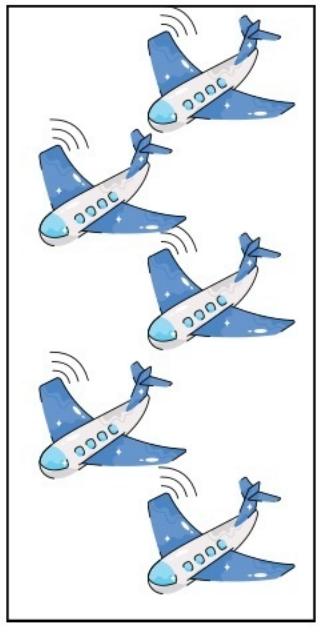

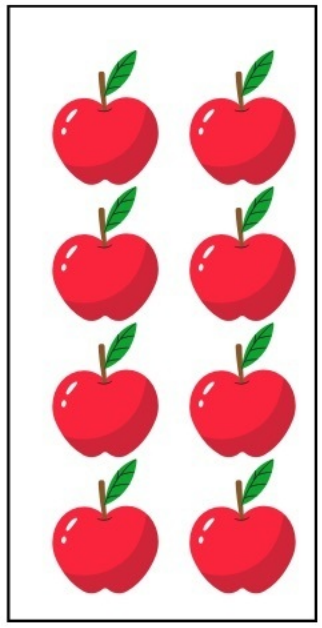

عد ,, ثم ضع علامة < , > , =

SHREM ARTS
www.shremarts.com

٢١		١٢
٥		٩
٢٠		١٢
٥٤		٤٥
٢٦		٣٧
٦		٦

ضع علامة < ، > ، =

SHREM ARTS
www.shremarts.com

١	٥	٨	٣
١٢	١٧	١٠	١٦
٧٠	٤٠	١٠٠	٦٠
١٨	١٤	١٩	١٥
٢٠	٤٠	١٠	٥٠
٩	٧	٨	٦
٢٠	١٥	١٠	٥
٠	٢	٣	٤
١١	١٥	١٧	١٣

ضع دائرة حول الرقم الأكبر

SHREM ARTS
www.shremarts.com

SHREM ARTS
www.shremarts.com

٧ + ٧	٥ + ٠
٣٠ + ١٥	١٩ + ٧
٢٠ + ١٠	٩ + ٥

اجمع الارقام ثم اكتب الناتج الصحيح

١ - ٥ - ٨ - ٣
١٢ - ١٧ - ١٠ - ١٦
٧٠ - ٤٠ - ١٠٠ - ٦٠
١٨ - ١٤ - ١٩ - ١٥
٢٠ - ٤٠ - ١٠ - ٥٠
٩ - ٧ - ٨ - ٦
٢٠ - ١٥ - ١٠ - ٥
٠ - ٢ - ٣ - ٤
١١ - ١٥ - ١٧ - ١٣

ضع دائرة حول الرقم الأصغر

SHREM ARTS
www.shremarts.com

العدد السابق	
١٩	
١	
٣٠	
٨	
٣٥	
١٧	
٥	
١٠	

العدد التالي	
١٠	
٧	
١٩	
٢٧	
٣٢	
٤٤	
١٦	
١٢	

أكمل الجدول حسب المطلوب

SHREM ARTS
www.shremarts.com

١	خمسة	واحد
٣	تسعة	ثلاثة
٦	ستة	عشرة
٨	ثمانية	خمسة
٤	ثلاثة	أربعة
٧	اثنان	سبعة

لون الخانة الصحيحة حسب العدد المطلوب

SHREM ARTS
www.shremarts.com

SHREM ARTS
www.shremarts.com

٩+

٨ = ☐

٣ = ☐

٧ = ☐

١٠+

٩ = ☐

٦ = ☐

١ = ☐

٥+

٤ = ☐

٥ = ☐

٢ = ☐

اجمع الارقام ثم اكتب الناتج الصحيح

SHREM ARTS
www.shremarts.com

٧ - ٥ - ٣

١٠ - ٣ - ٢

٦ - ٤ - ١

٣١ - ٣ - ٣٣

٢١ - ٤ - ٣١

١٣ - ٣٤ - ٢٠

ضع دائرة حول العدد الاصغر

٩ - ٨ - ٣

١٠ - ٦ - ٧

٢٠ - ٢٤ - ١٩

٤٤ - ٥٢ - ٦٠

٢٢ - ٤٥ - ١

ضع دائرة حول العدد الاكبر

SHREM ARTS
www.shremarts.com

١٣

١٠

١٤

٧

٩

اكتب العدد التالي

SHREM ARTS
www.shremarts.com