	٢	
	٥	
	١٨	
	٤٤	
	٢٦	
	٩	

	١٠	
	٢٤	
	١٣	
	٣	
	٧	
	١٥	

اكتب العدد التالي والعدد السابق للرقم

SHREM ARTS
www.shremarts.com

٥٢ ١٤ ٨ ٩

١٣ ٩ ٥٢ ٢٠

٤٣ ٥ ٣٣ ١

٢١ ٦ ٢٩ ١٤

١٩ ٣ ١٧ ١١

١٢١ ٢٥ ٤ ١٢

ضع دائرة حول العدد الاكبر

SHREM ARTS
www.shremarts.com

		٣٢
	٥	

	٩	
	٤٢	

١٣		
	٢٢	

	٢٥	
	٣٥	

٢٥		٢٧
	١٤	

اكمل الشريط الاعداد فى كل مجموعة

SHREM ARTS
www.shremarts.com

SHREM ARTS
www.shremarts.com

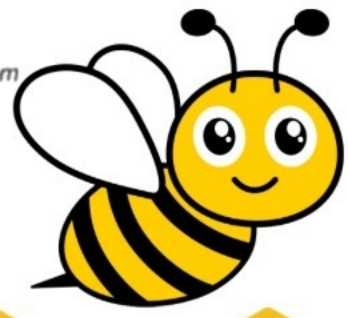

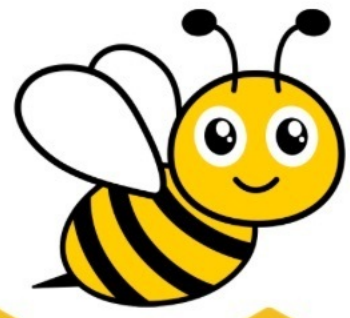

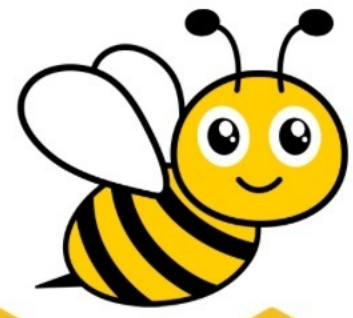

٧	٢٠
	٢٢

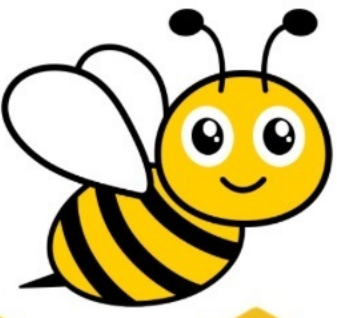

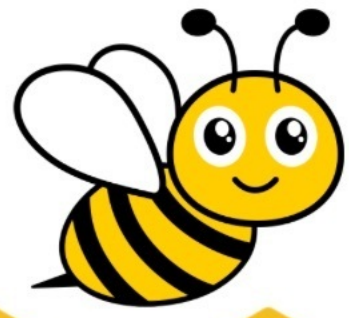

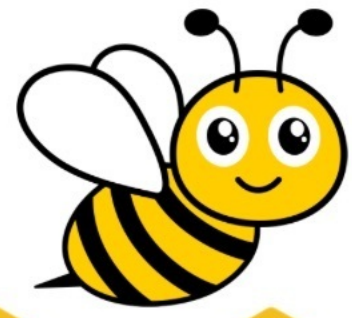

١٢	٤
	٩

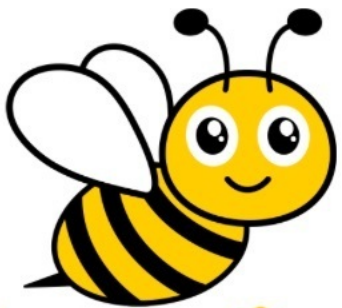

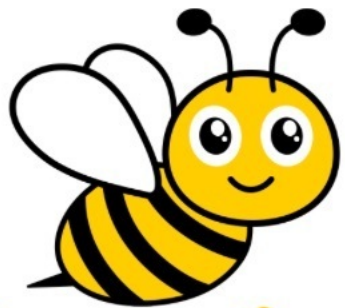

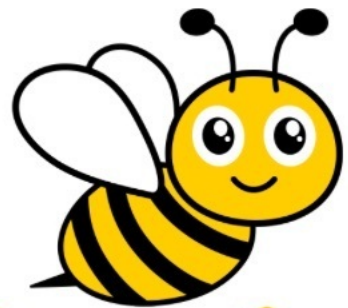

٣	١٥
	٥

اكتب العدد السابق للرقم

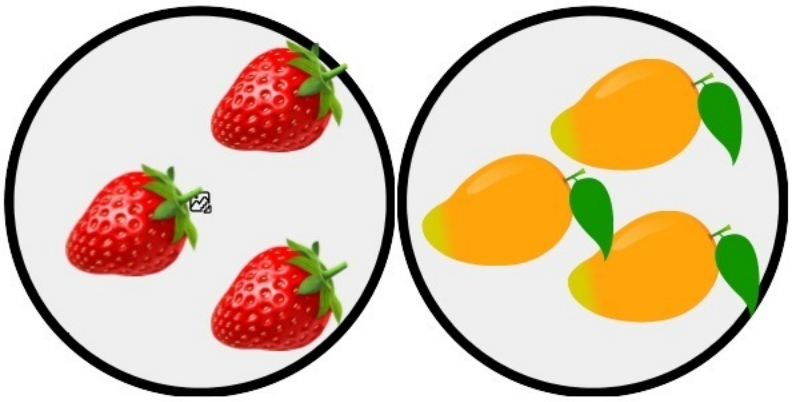

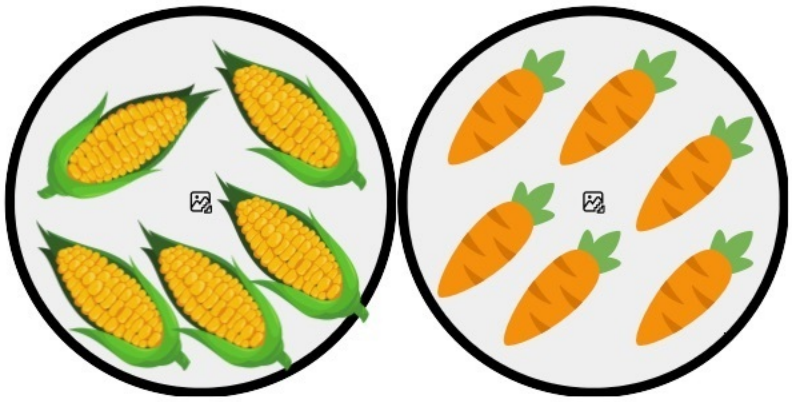

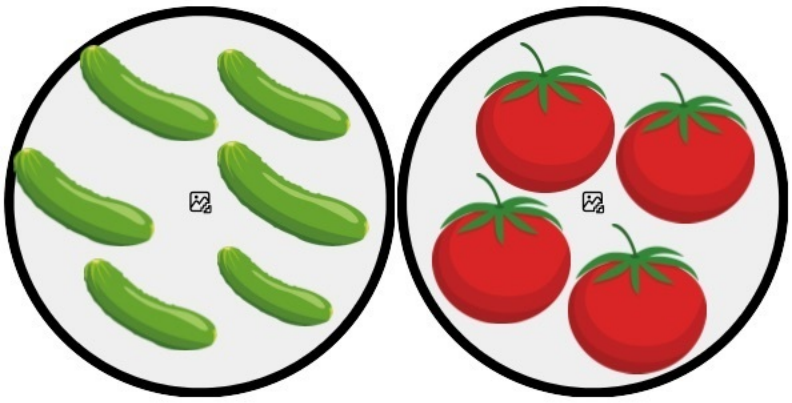

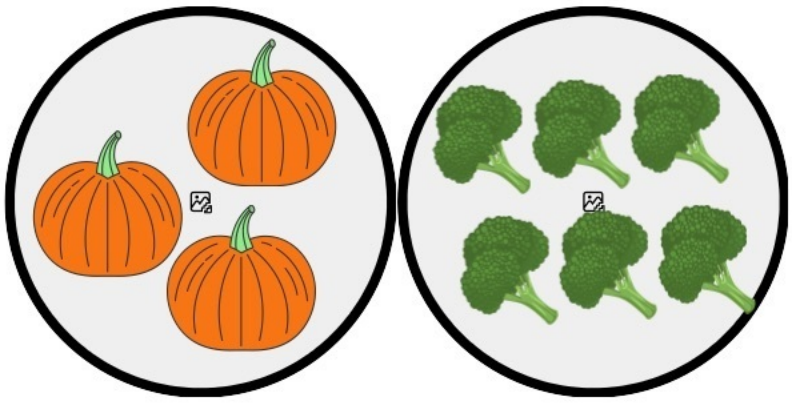

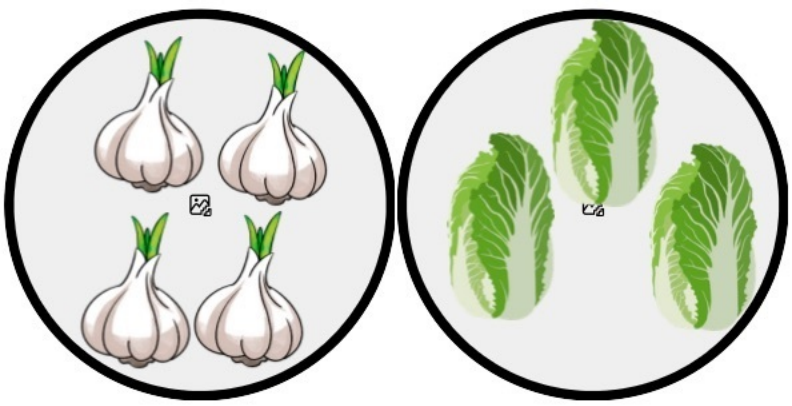

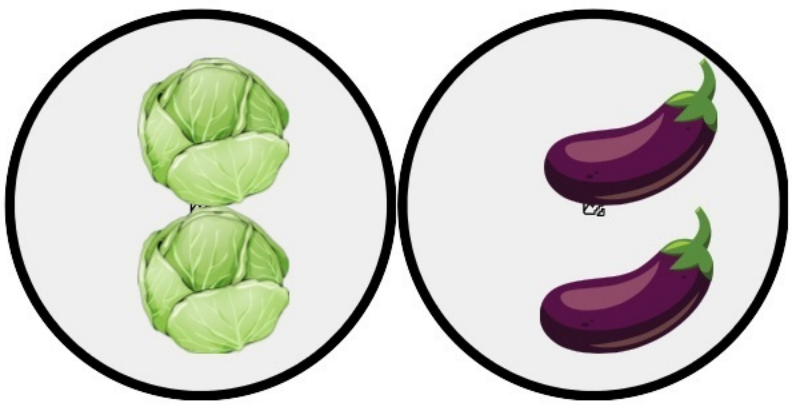

اكتب عدد عناصر كل مجموعة وضع علامة <،>،=

SHREM ARTS
www.shremarts.com

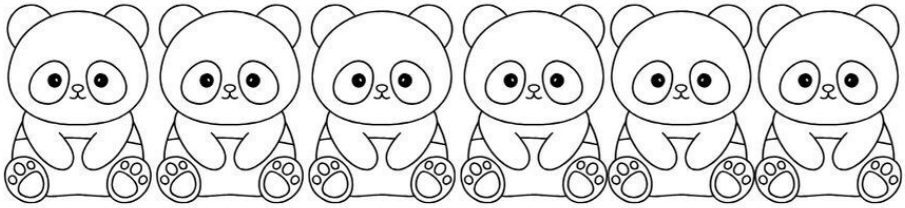

٣+٣

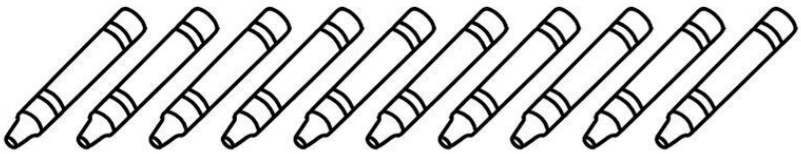

٥+٤

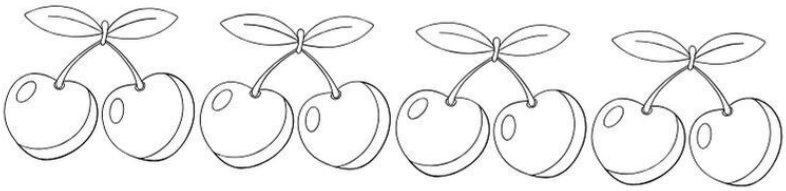

٢+١

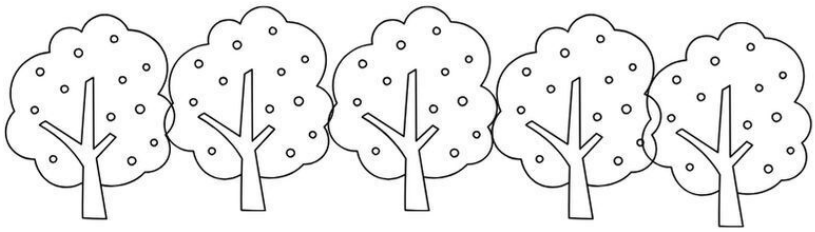

٣+٢

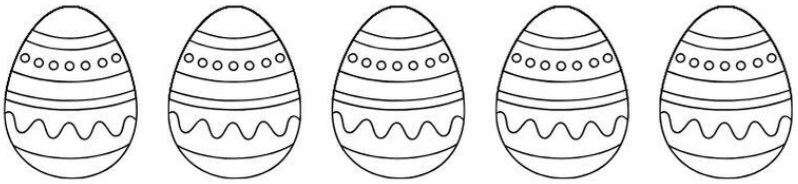

٢+٢

اجمع الارقام ثم لون الاشكال حسب الناتج

SHREM ARTS
www.shremarts.com

٥٧
+ ٣١

٦٧
+ ٣٢

١٥
+ ١٠

٣٥
+ ٣٣

اجمع ثم اكتب الناتج الصحيح

SHREM ARTS
www.shremarts.com

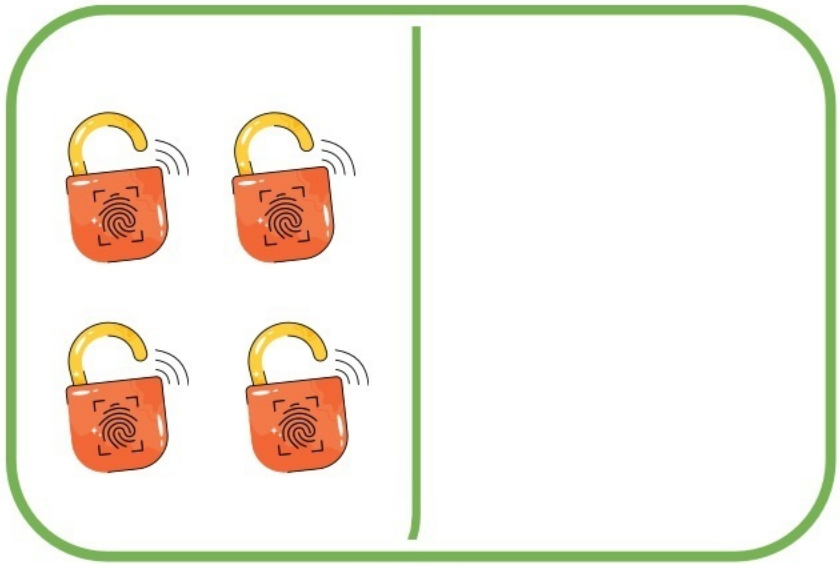

	>	٤

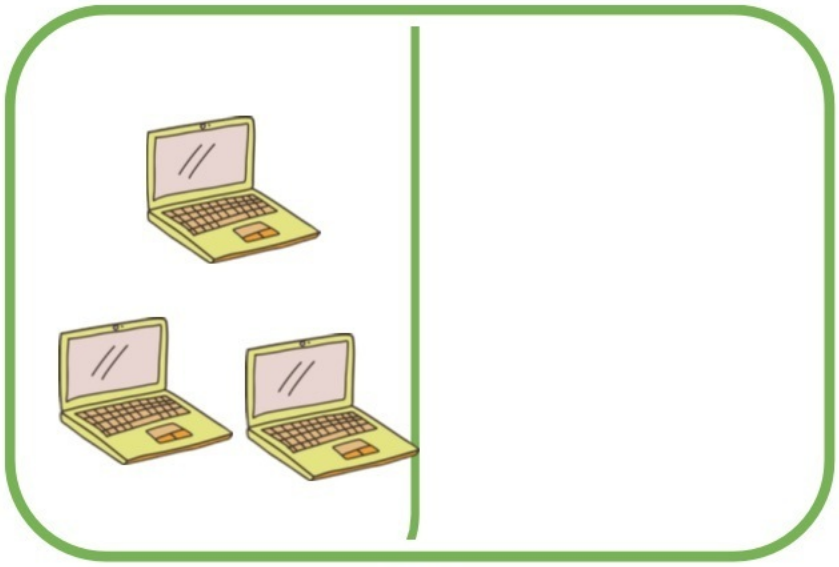

	<	٣

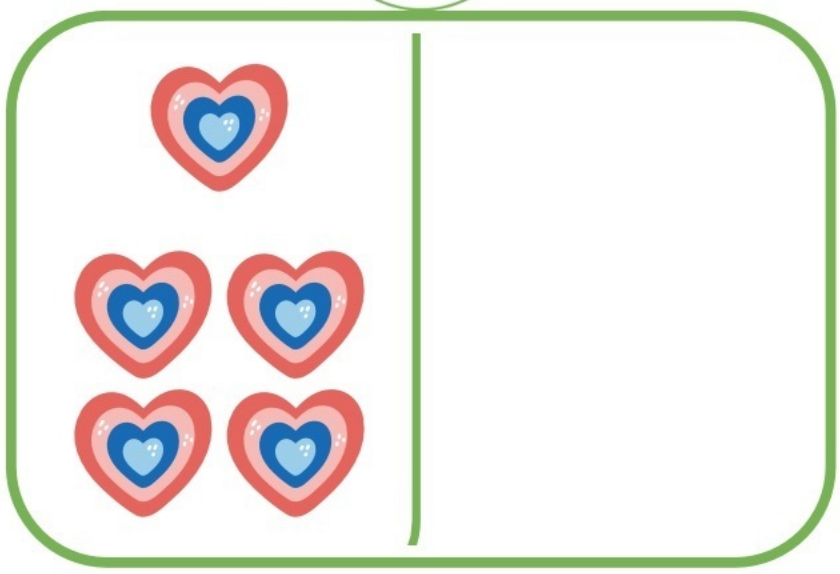

	>	٥

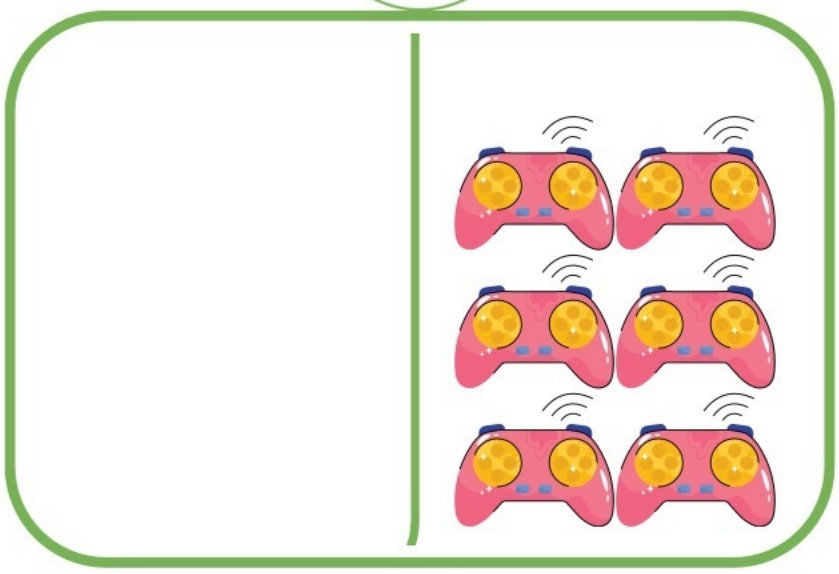

	=	٦

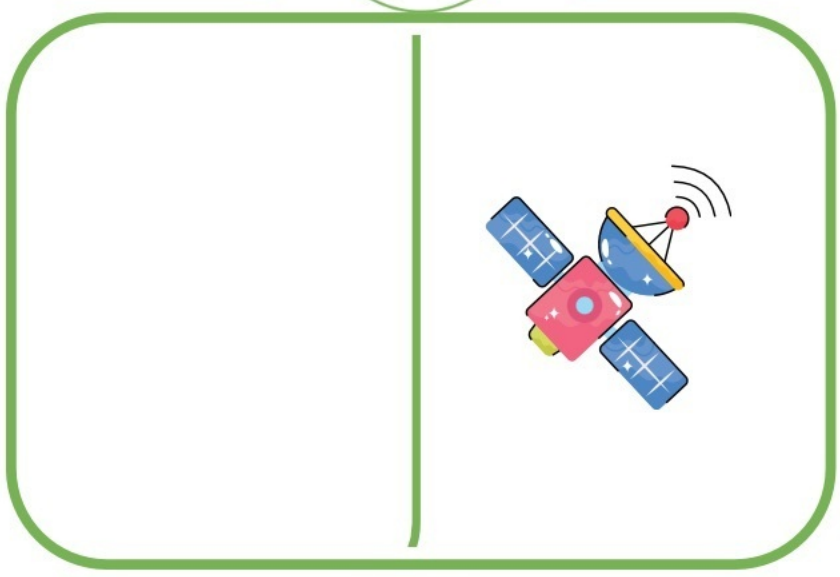

	>	١

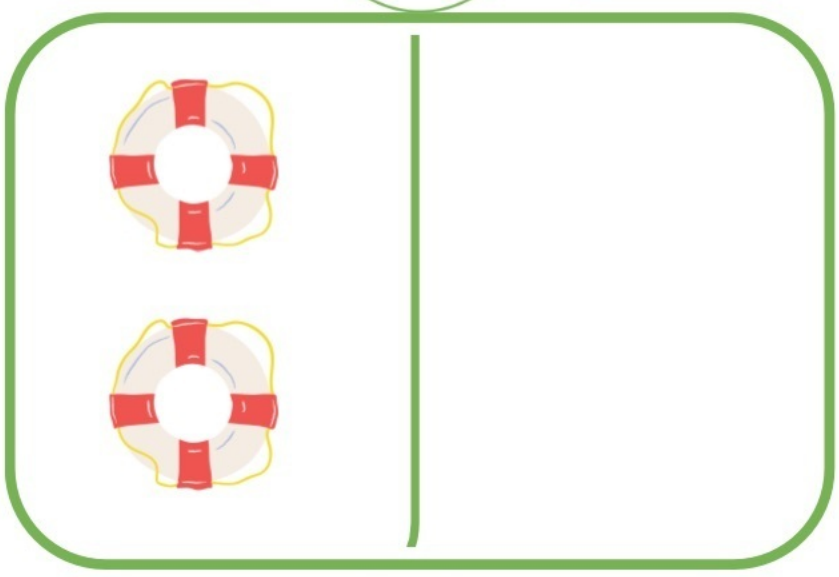

	<	٢

ارسم عناصر لتكون المقارنة صحيحة

SHREM ARTS
www.shremarts.com

٩ - ٣ = ◯ ٣ - ٢ = ◯

٦ - ٣ = ◯ ٥ - ٢ = ◯

١٠ - ٦ = ◯ ٨ - ٤ = ◯

٦ - ٠ = ◯ ١٣ - ٥ = ◯

٧- ١ = ◯ ٤ - ٤ = ◯

اطرح ، ثم اكتب الناتج الصحيح

SHREM ARTS
www.shremarts.com

٣٥ _ ٥ _ ٩ _ ٨ _ ١٥

٥ _ ١٧ _ ٤ _ ١ _ ٠

١٥ _ ٥ _ ٨ _ ٣ _ ١٠

رتب الاعداد ترتيبا تصاعديا

SHREM ARTS
www.shremarts.com

٧ = ٦

٠ = ٠

٠ = ٦

٣ = ٠

١٠ = ١٠

١ = ٨

اختر العلامة المناسبة في كل مجموعة

SHREM ARTS
www.shremarts.com

١	>	☐	٧	>	☐
٢	=	☐	☐	<	٩
☐	>	٣	١٤	=	☐
١١	=	☐	☐	<	١٣
١٢	=	☐	☐	<	٨
١٠	>	☐	☐	>	٥
☐	=	٤	٦	>	☐

اكتب عدد مناسب لتصبح المقارنة صحيحة

SHREM ARTS
www.shremarts.com

٢٥
+ ٣
.....

١٤
+ ٥
.....

١٥
+ ٩
.....

٤
+ ٢
.....

٩
+ ٢
.....

٦
+ ٤
.....

اجمع الارقام ثم اكتب الناتج الصحيح

SHREM ARTS
www.shremarts.com

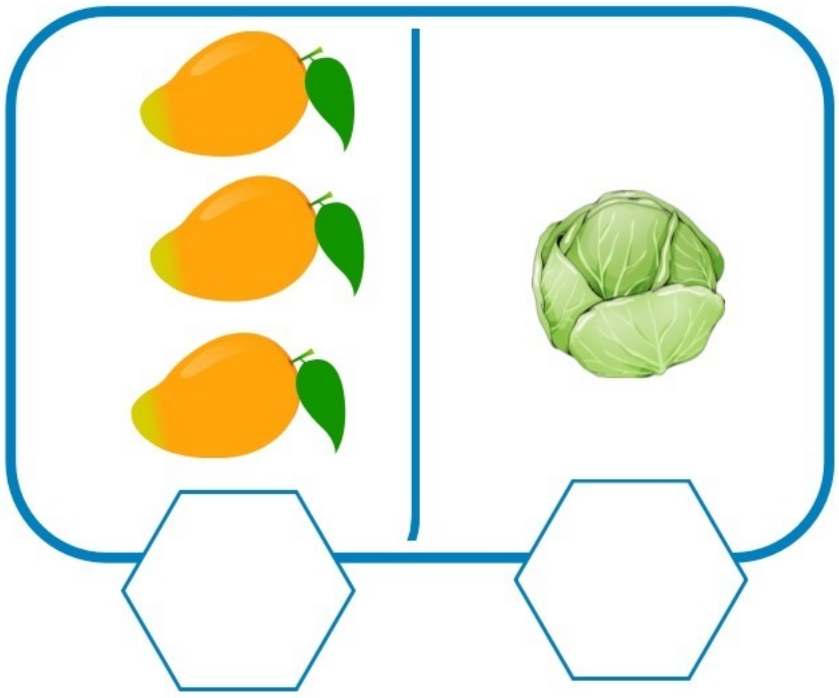

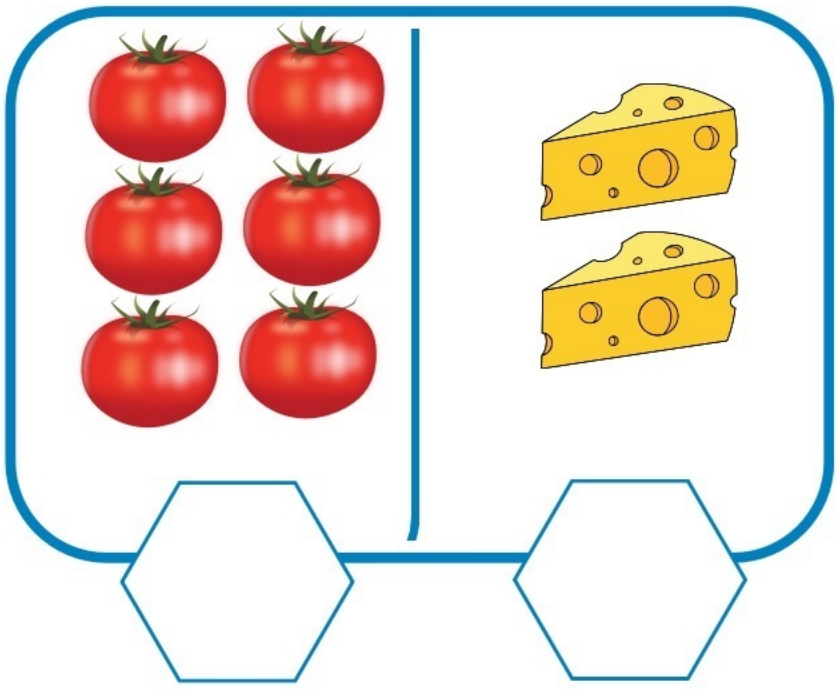

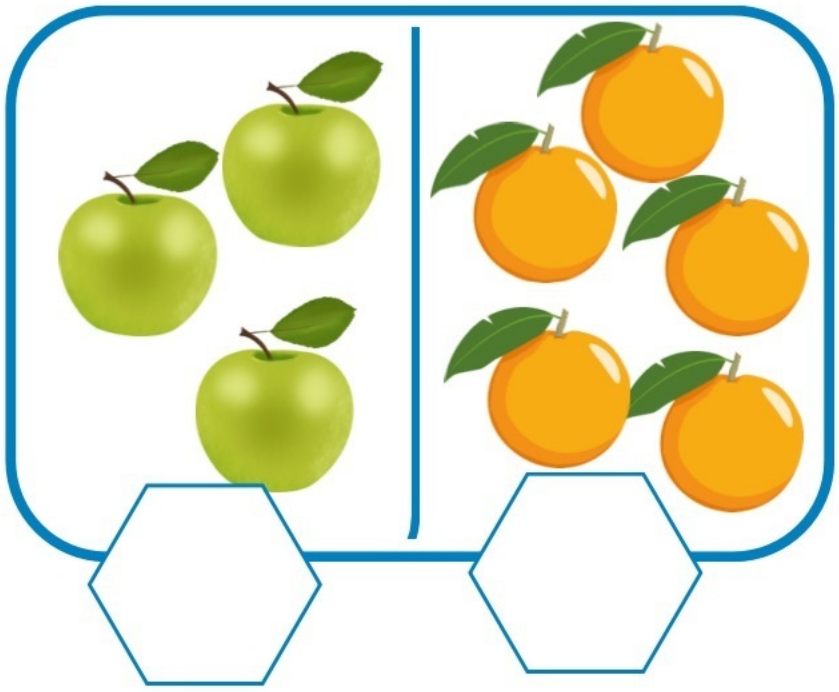

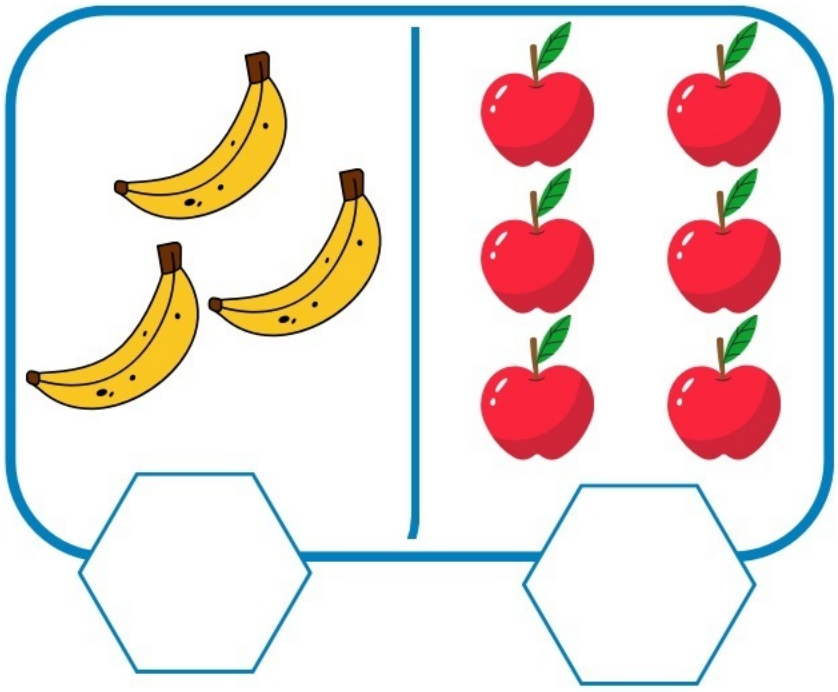

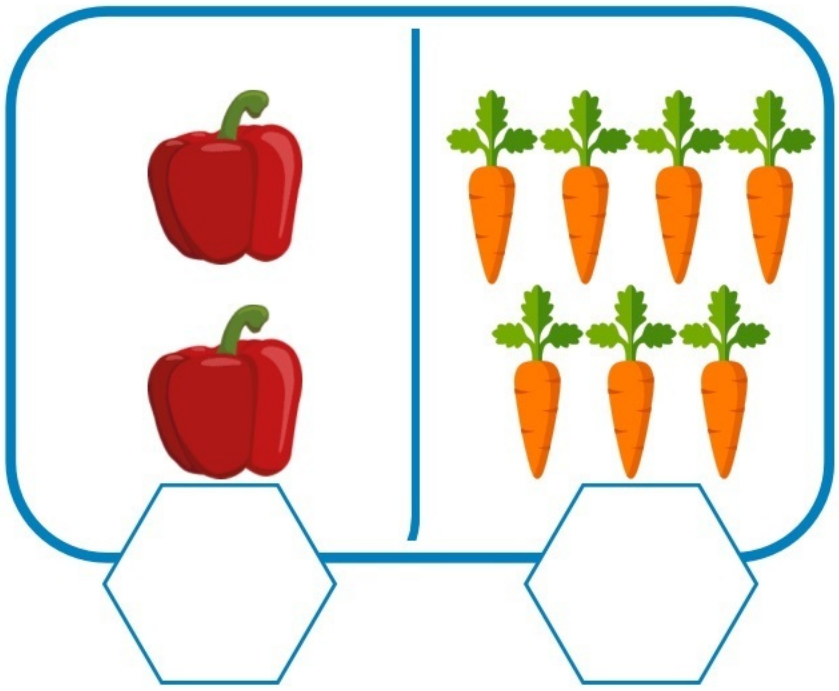

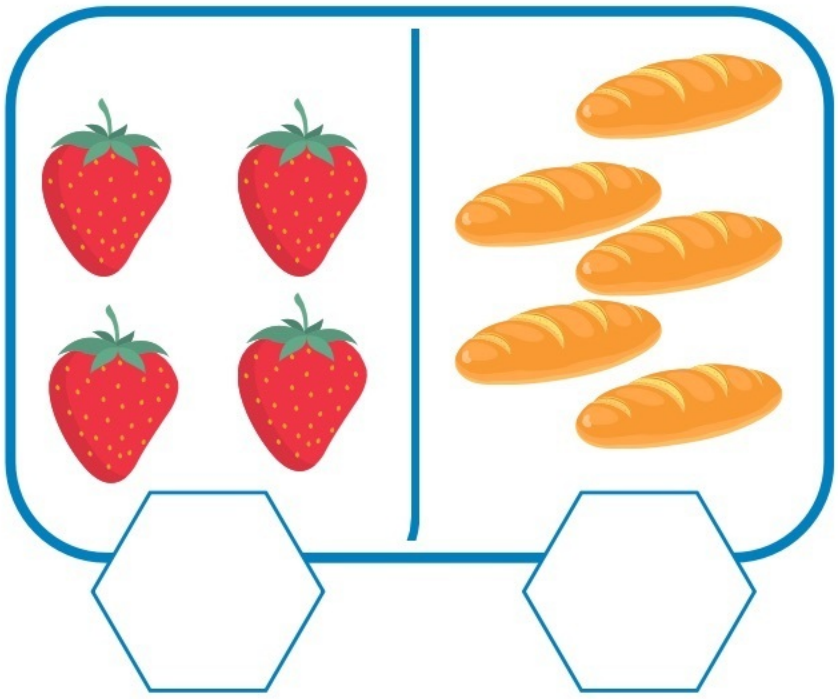

ضع علامة (√) اسفل المجموعة الاقل عددا

SHREM ARTS
www.shremarts.com

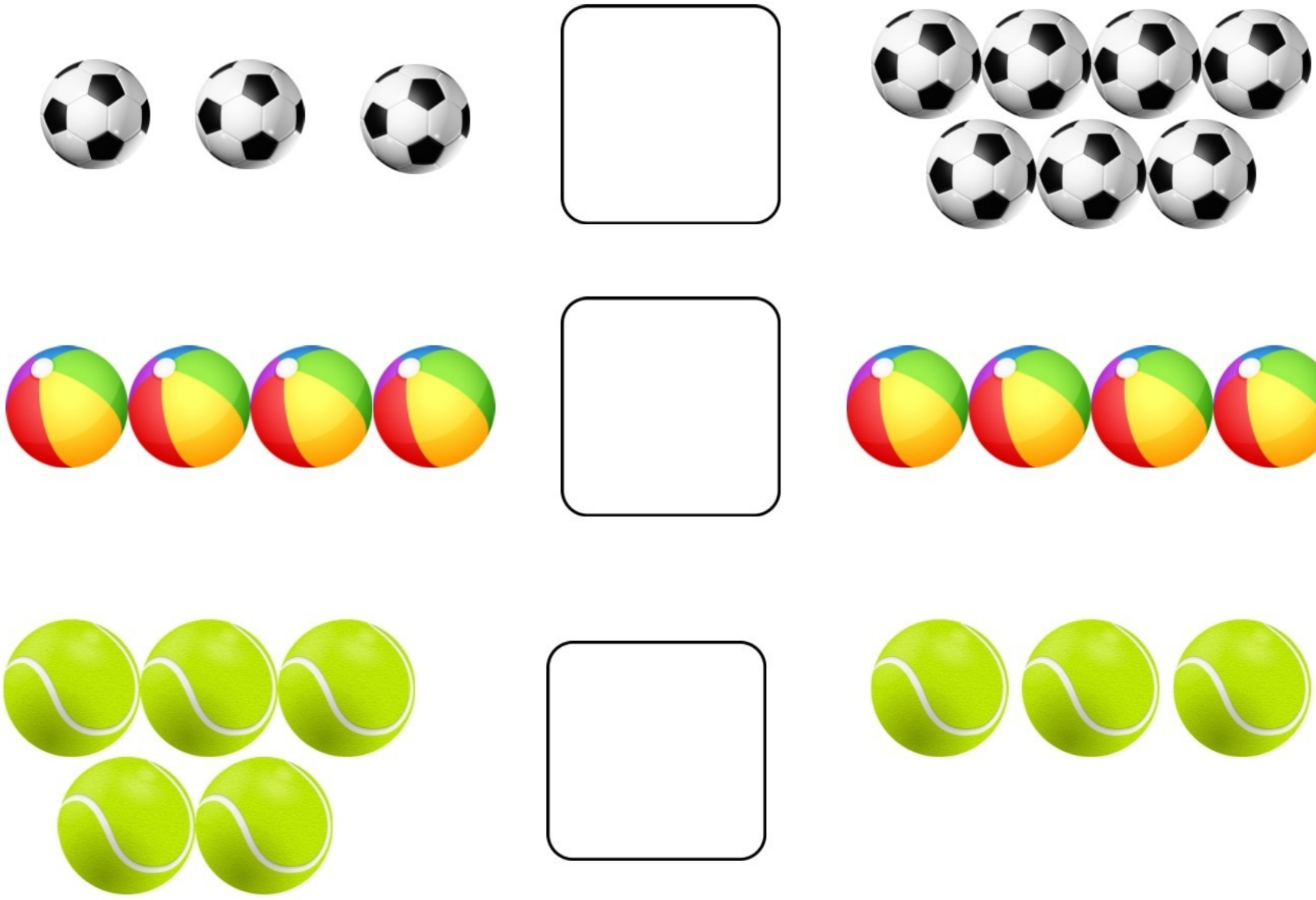

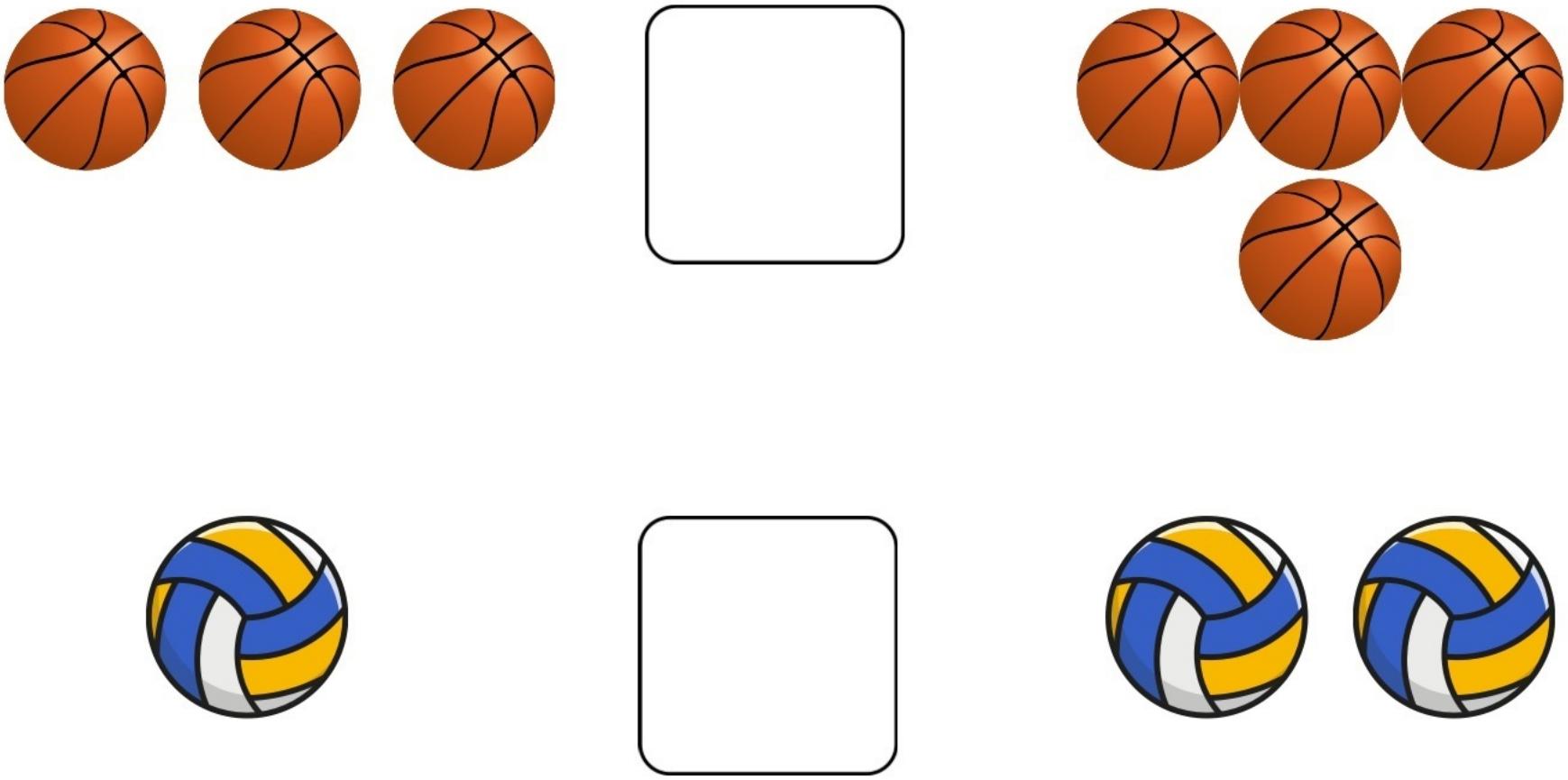

ضع علامة > ، < ، =

SHREM ARTS
www.shremarts.com