SHREM ARTS
www.shremarts.com

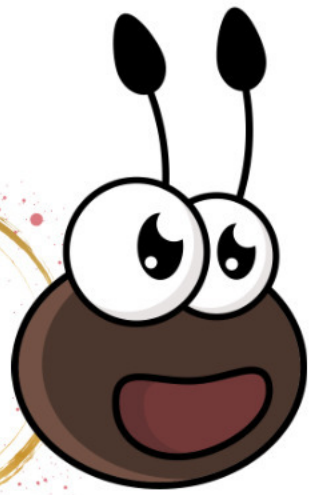

٦٠ ٦٣

٦٦

٦٩

٧٢ ٧٤

اكمل الاعداد الناقصة

٣٩ ٤٥ ٧٣ ٥٧

٢٣ ٨٤ ١٦ ٦١

٥٥ ٥٠ ٥٩ ٩٠

٢٤ ١٣ ٣٠ ٢٠

رتب الاعداد ترتيب تصاعدي

SHREM ARTS
www.shremarts.com

٨٧	٨٦
٢١	٥٧
٤٥	٣٨
٥٨	٤٤
٣١	٢٠
٣٩	٣٠

صل العدد بالعدد التالي

SHREM ARTS
www.shremarts.com

٧٠ ٣٦ ٤٤ ٩٩

٢٠ ٨٩ ١٩ ٧٦

٣٦ ١٧ ٤٣ ٥٥

٢٩ ٥٥ ٤٥ ٣٧

رتب الاعداد ترتيب تنازلي

SHREM ARTS
www.shremarts.com

٢٥ - ١٠ =	١٣
٤٦ - ٢٣ =	١٢
٨٥ - ٣٤ =	٣٥
٩٦ - ٣٤ =	١٠
٢٤ - ١٢ =	٦٢
٤٥ - ١٠ =	٢٣
٣٦ - ٢٣ =	٥١

اطرح الاعداد ثم صل بالناتج

SHREM ARTS
www.shremarts.com

٤ عشرات =

٥ آحاد =

٩ عشرات =

٧ عشرات =

٢ آحاد =

٩ آحاد =

١ عشرات =

٨ عشرات =

٦ آحاد =

٣ آحاد =

١ آحاد =

٢ عشرات =

اكتب قيمة العدد

SHREM ARTS
www.shremarts.com

٣٤ + ٢٣ =

٢٥ + ١٣ =

٥٥ + ٢٢ =

٥٦ + ٤٣ =

٤٧ + ٢١ =

٤٣ + ٢٣ =

٦٧

٧٧

٦٨

٦٦

٩٩

٣٨

اجمع الاعداد ثم صل بالناتج

SHREM ARTS
www.shremarts.com

٥٢ ٣١ ٢٦ ٢٠

٢٣ ٣١ ١٥ ٤٦

٢١ ٢٩ ٤٥ ٣٠

٢٣ ٣٠ ٤٠ ٦٦

رتب الاعداد ترتيب تصاعدي

SHREM ARTS
www.shremarts.com

٩٤	٢١
٤٩	٣٦
٢٣	١٥
٧٣	٤٥
٥٧	٧٧

اكتب العدد السابق

SHREM ARTS
www.shremarts.com

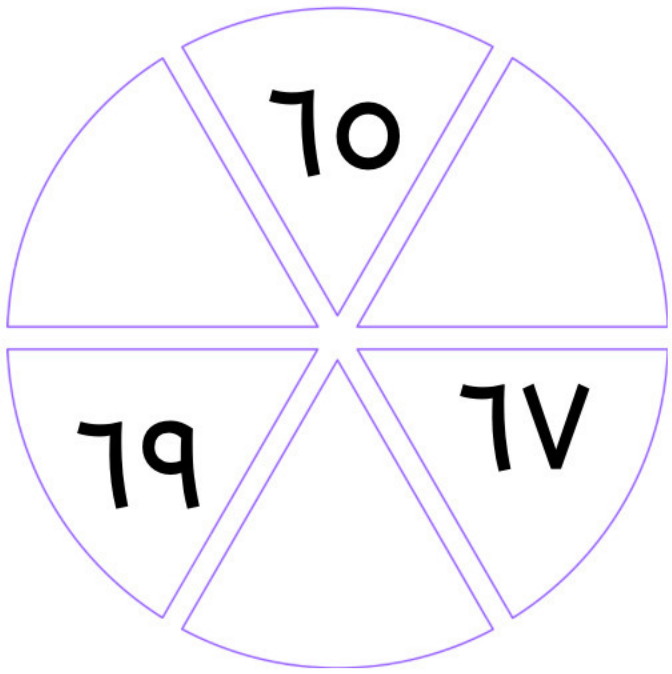

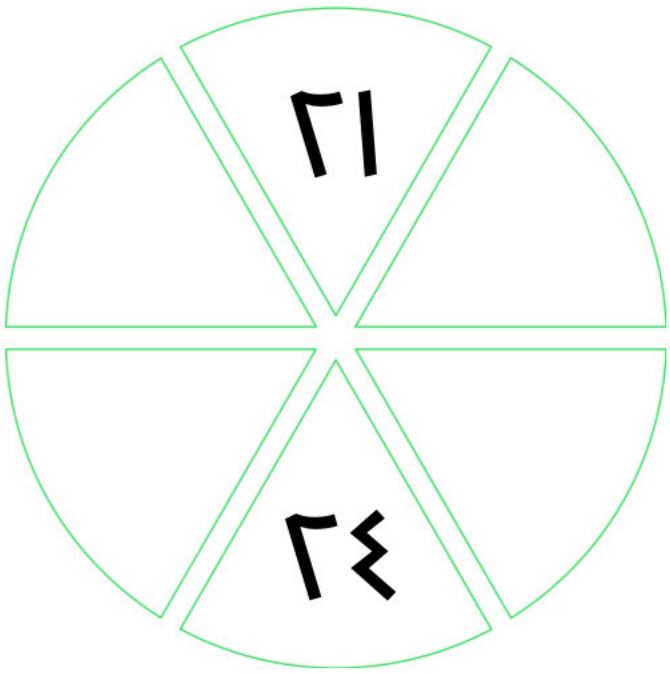

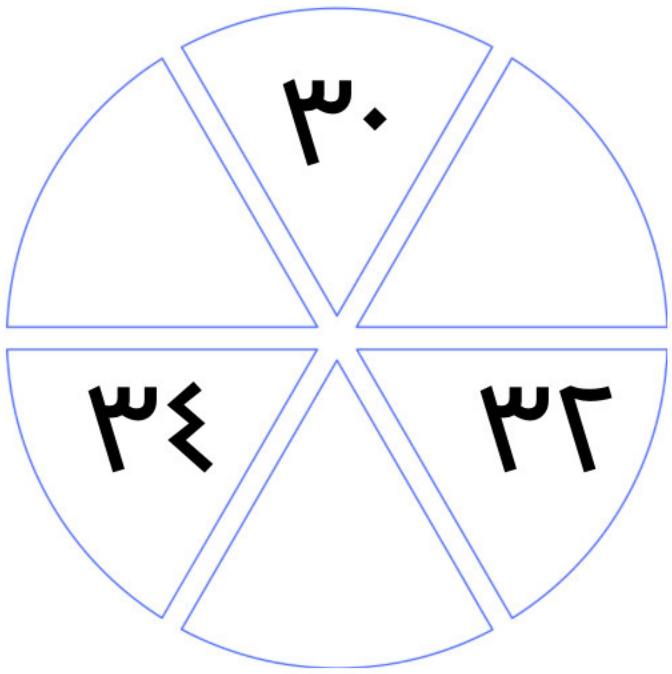

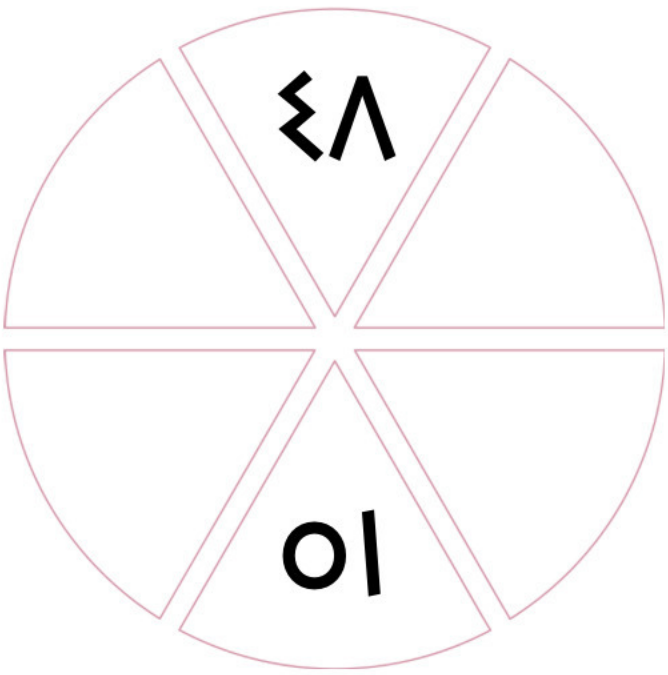

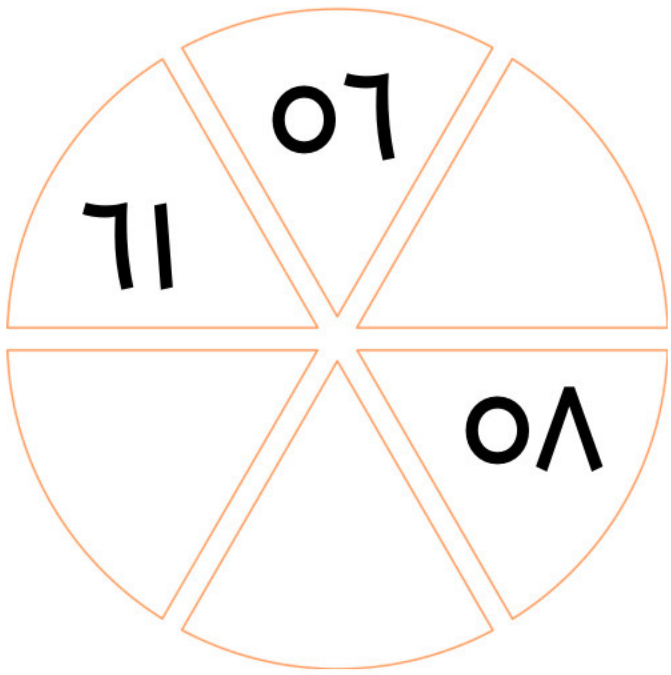

اكمل الاعداد الناقصة

SHREM ARTS
www.shremarts.com

٣٧
+
١٢

٢٤
+
١٢

١٥
+
٢١

٦٣
+
٢٢

٤٥
+
٢٣

٧٧
+
١١

٣٦
+
٢١

٥٧
+
٣١

اجمع الاعداد ثم أكتب الناتج

SHREM ARTS
www.shremarts.com

SHREM ARTS
www.shremarts.com

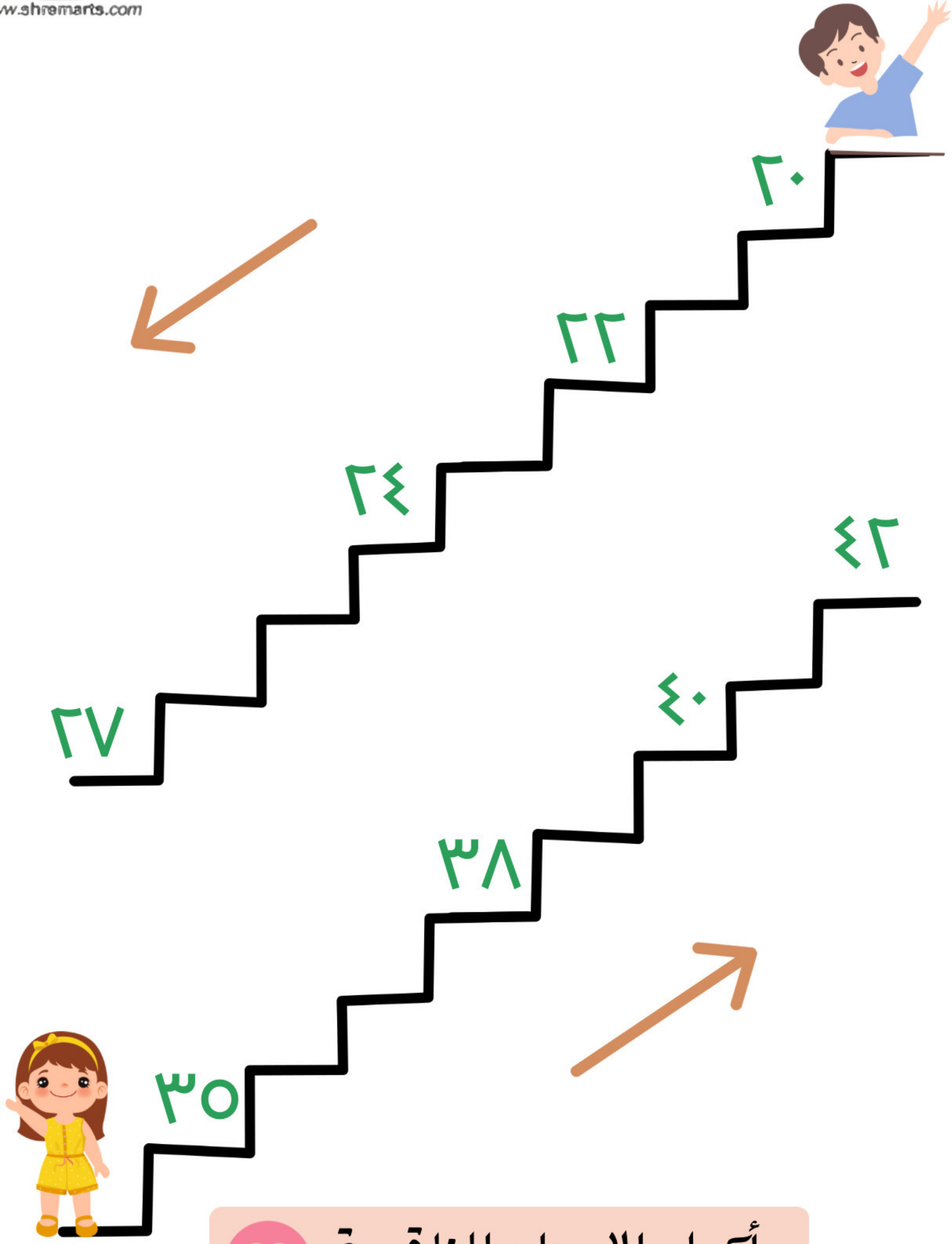

أكمل الاعداد الناقصة

٣٧ ٥٩ ٥٥

٧٥ ٣٤ ٨٩

١٠ ٤٥ ٢٣

٥٢ ٣٣ ١٦

رتب الاعداد ترتيب تنازلي

SHREM ARTS
www.shremarts.com

٤٩		٢٦	٦١
	١٥		
			٦٣
٥٢			
	١٨	٣٠	
٥٥			٦٧

أكمل الاعداد الناقصة

SHREM ARTS
www.shremarts.com

٥٧	٦٧	٦٢
٤٤	٩٠	٣١
٧٨	٣٥	٢٦
١٠	٤٩	٤١

اكتب العدد التالي

SHREM ARTS
www.shremarts.com