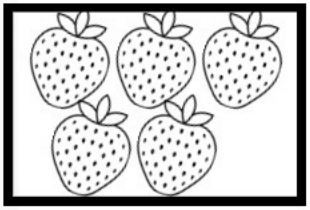

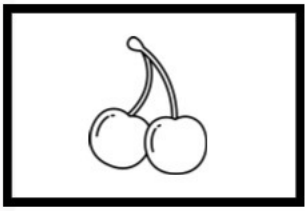

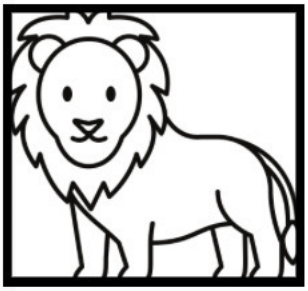

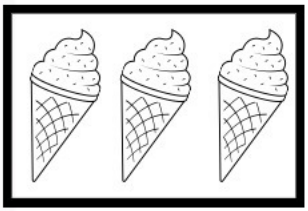

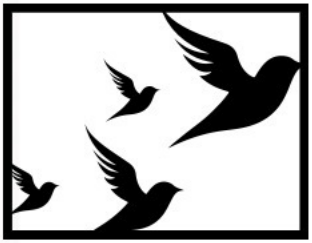

١

٢

٣

٤

٥

صل كل رقم بما يناسبه

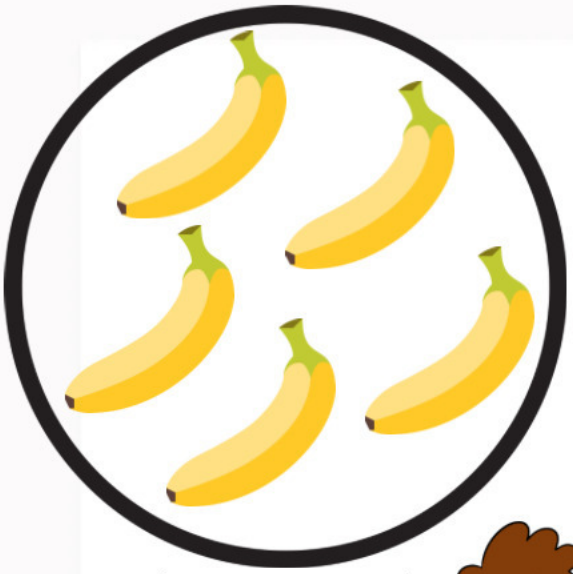

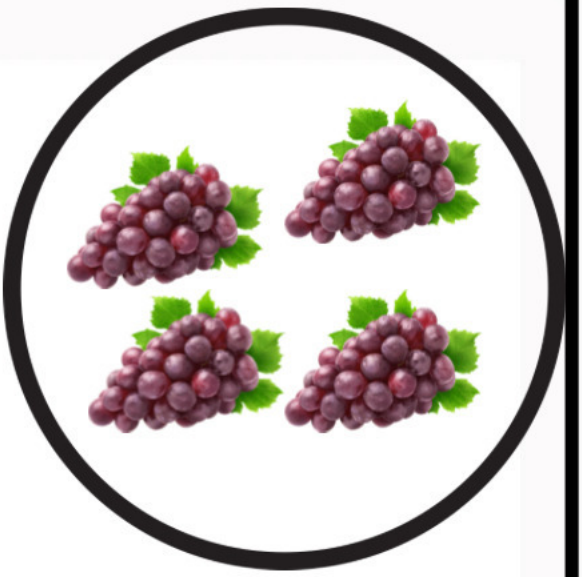

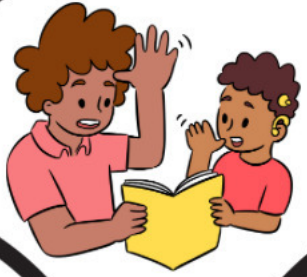

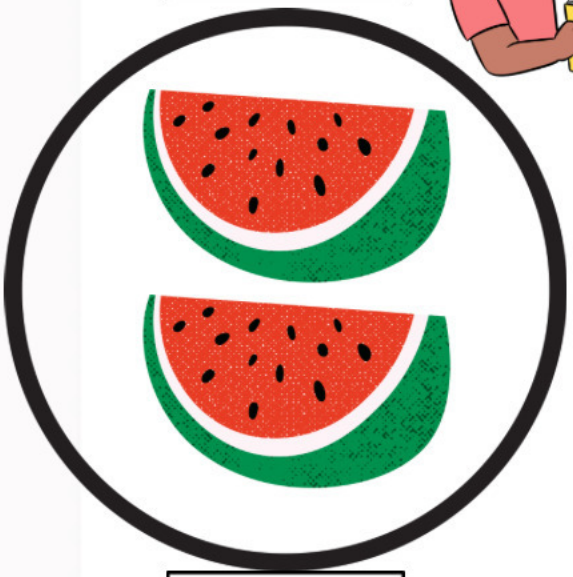

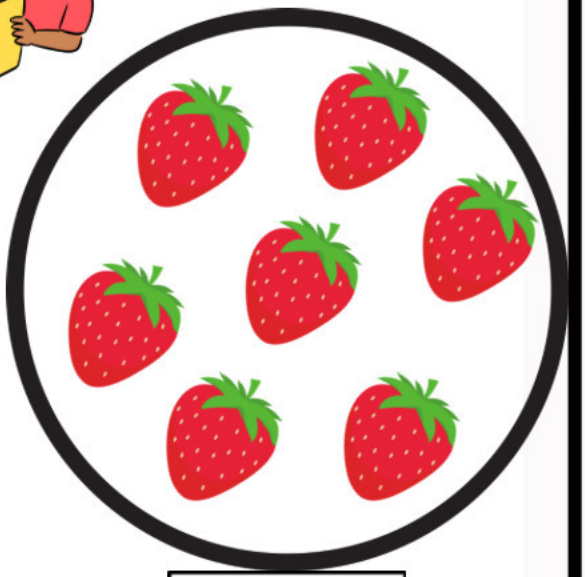

SHREM ARTS
www.shremarts.com

اكتب العدد

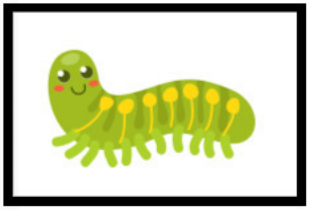

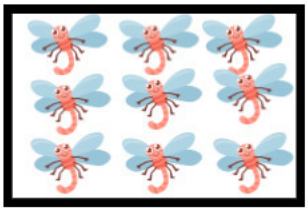

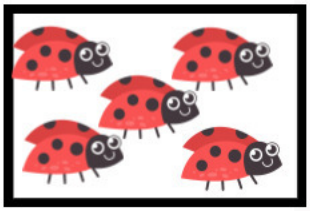

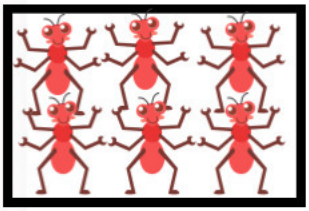

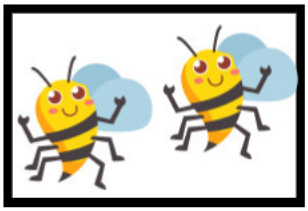

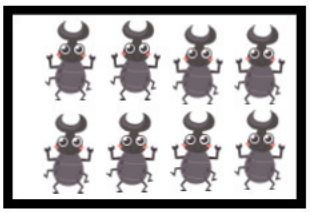

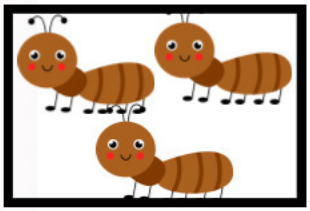

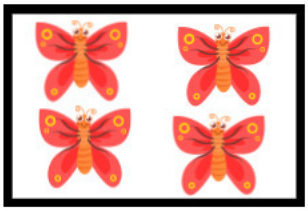

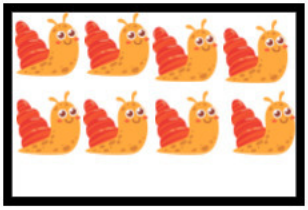

SHREM ARTS
www.shremarts.com

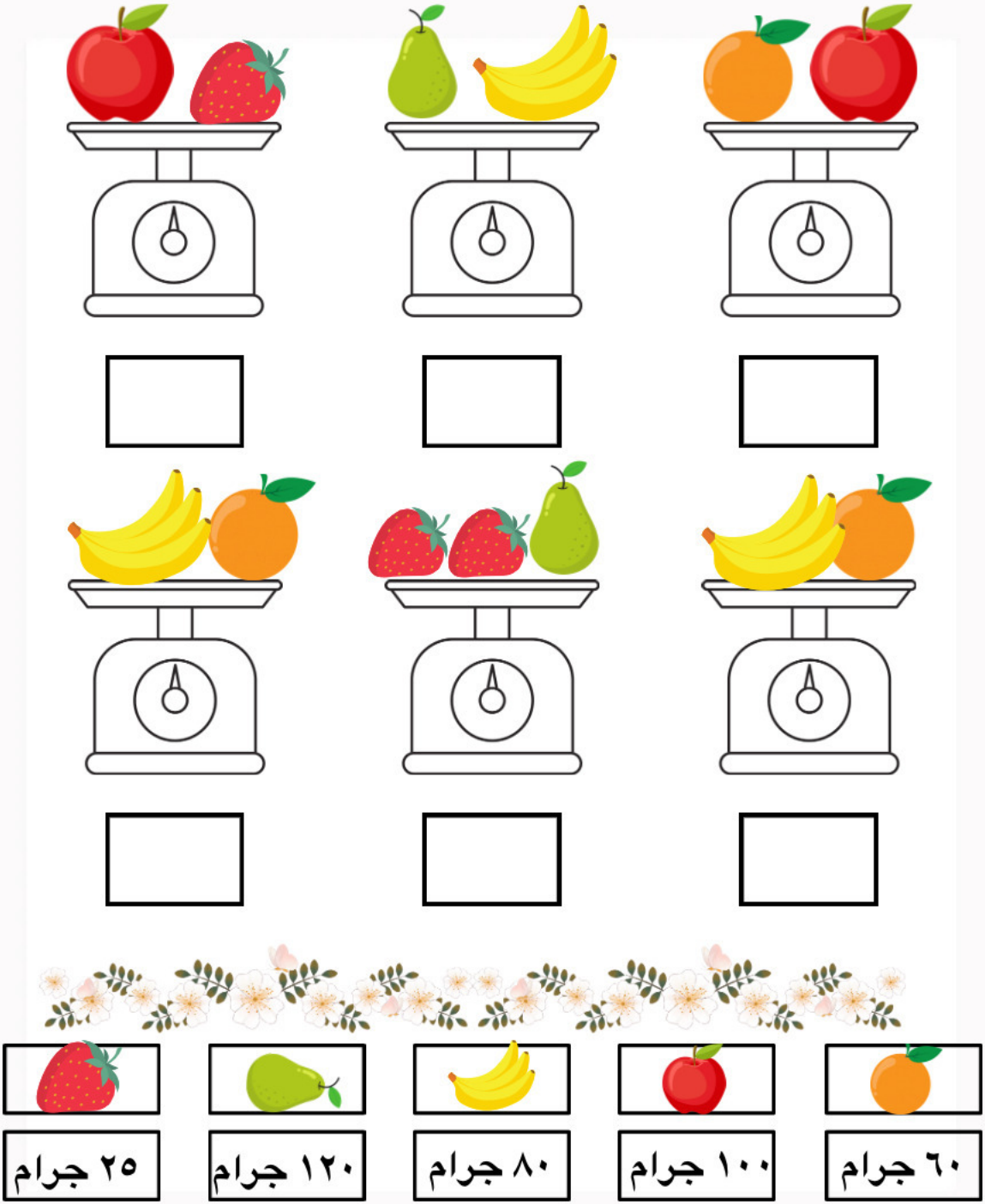

اكتب عدد كل مجموعة

SHREM ARTS
www.shremarts.com

اجمع وزن الفاكهة على كل ميزان

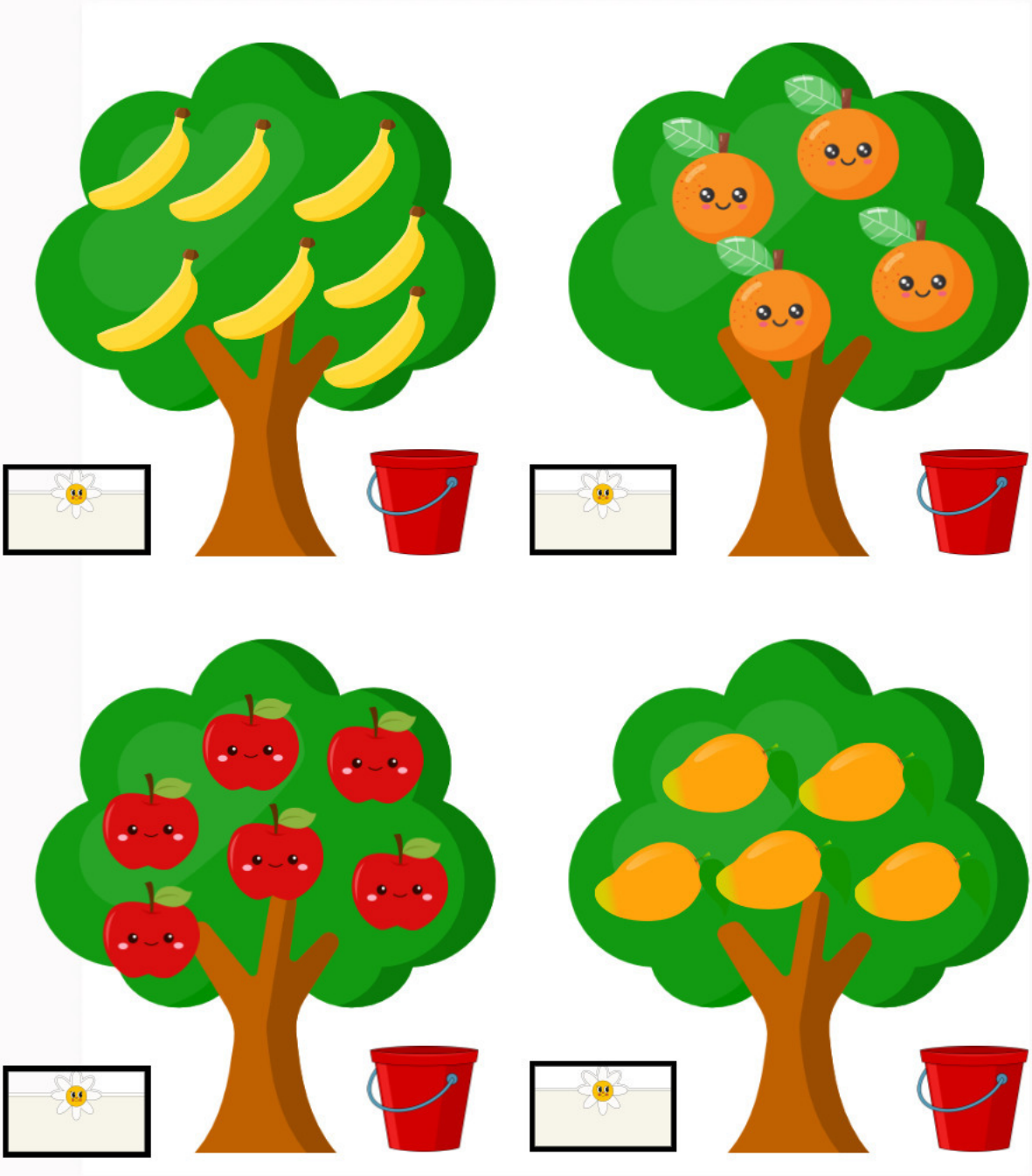

SHREM ARTS
www.shremarts.com

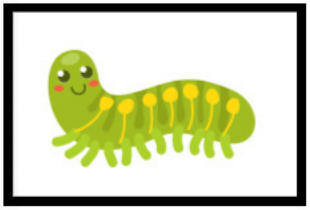

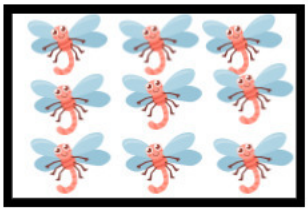

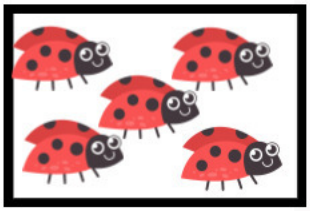

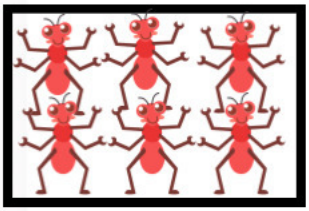

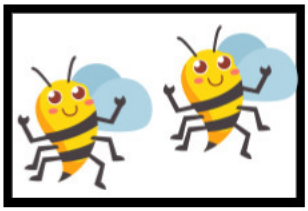

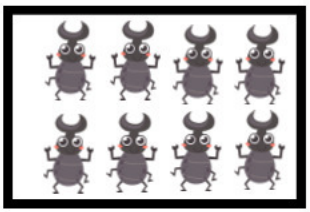

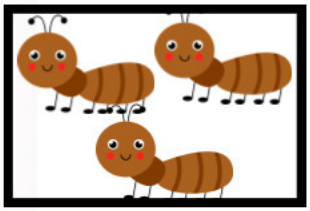

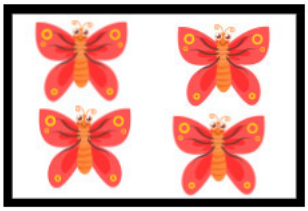

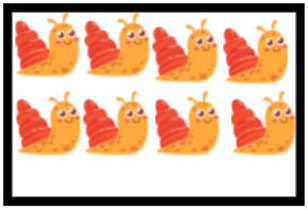

اكتب عدد الفاكهة

SHREM ARTS
www.shremarts.com

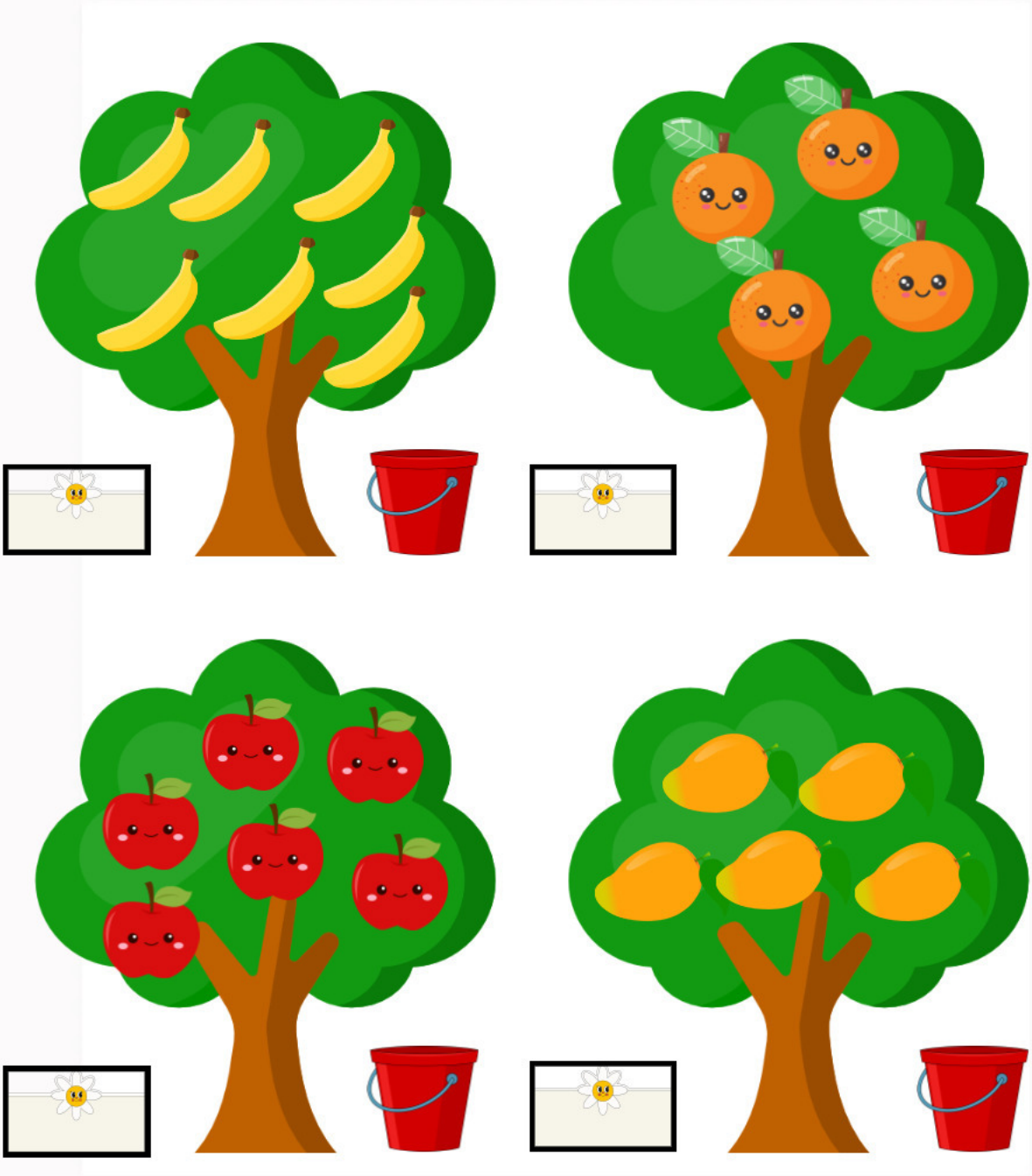

اكتب عدد كل مجموعة

SHREM ARTS
www.shremarts.com

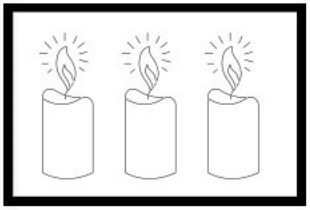

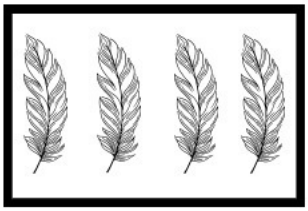

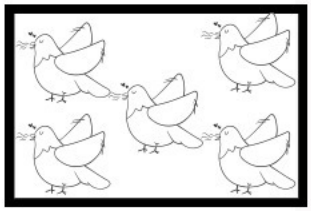

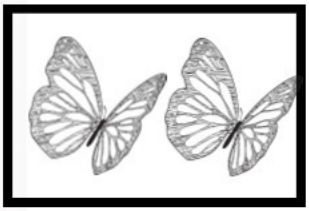

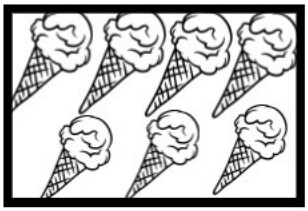

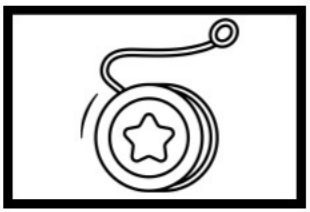

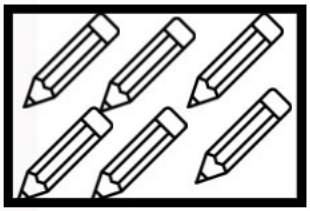

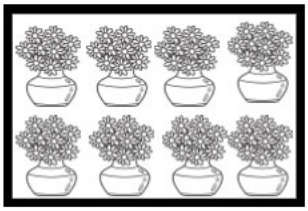

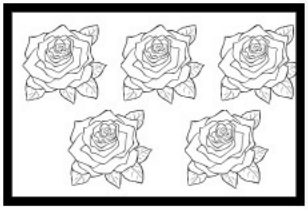

اكتب عدد الفاكهة

SHREM ARTS
www.shremarts.com

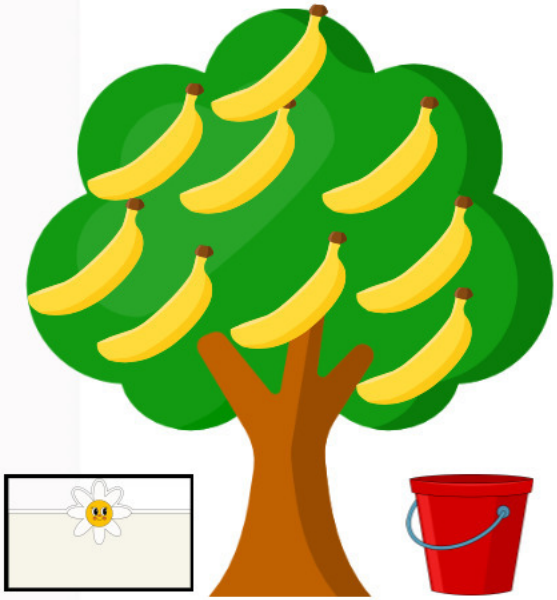

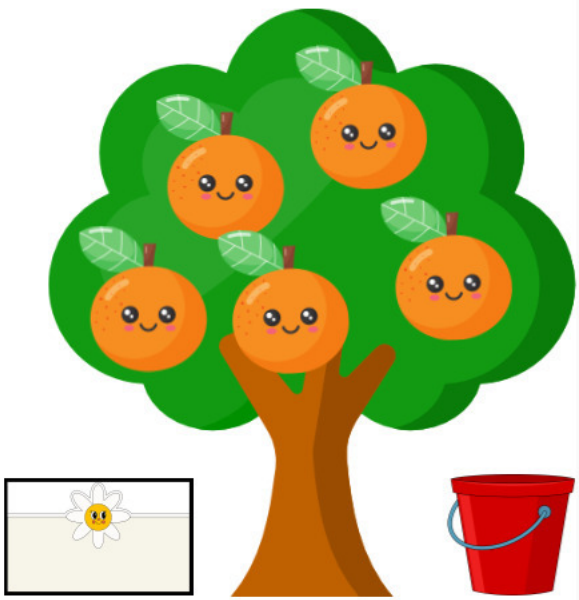

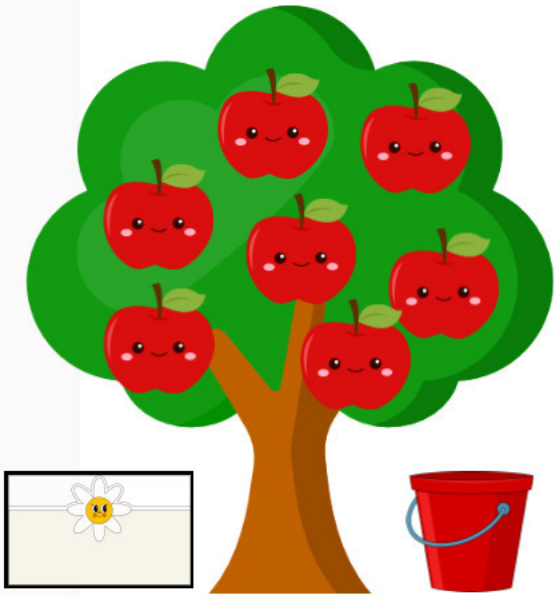

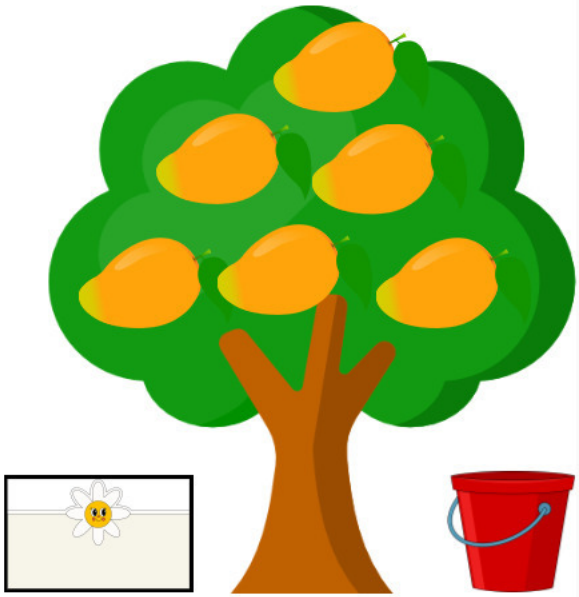

اكتب عدد كل مجموعة ولون

SHREM ARTS
www.shremarts.com

اكتب عدد الفواكة

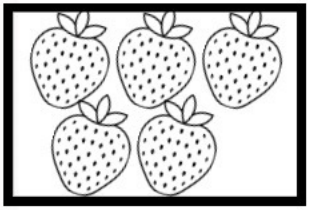

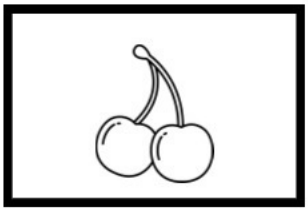

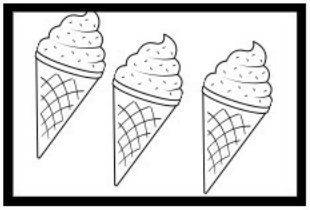

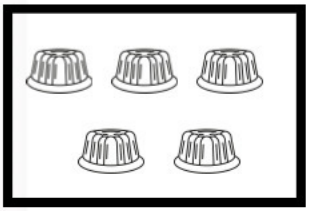

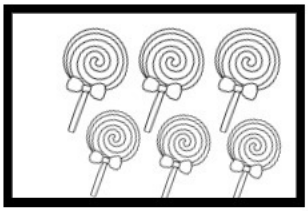

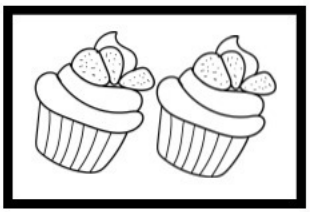

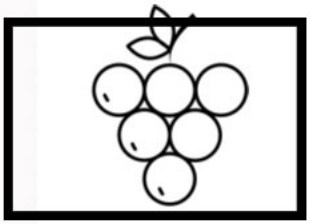

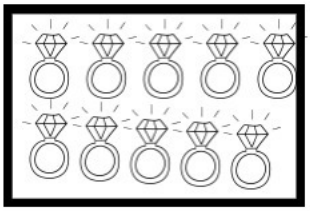

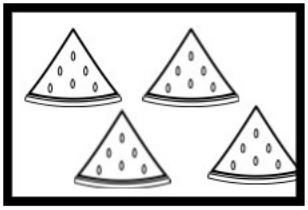

SHREM ARTS
www.shremarts.com

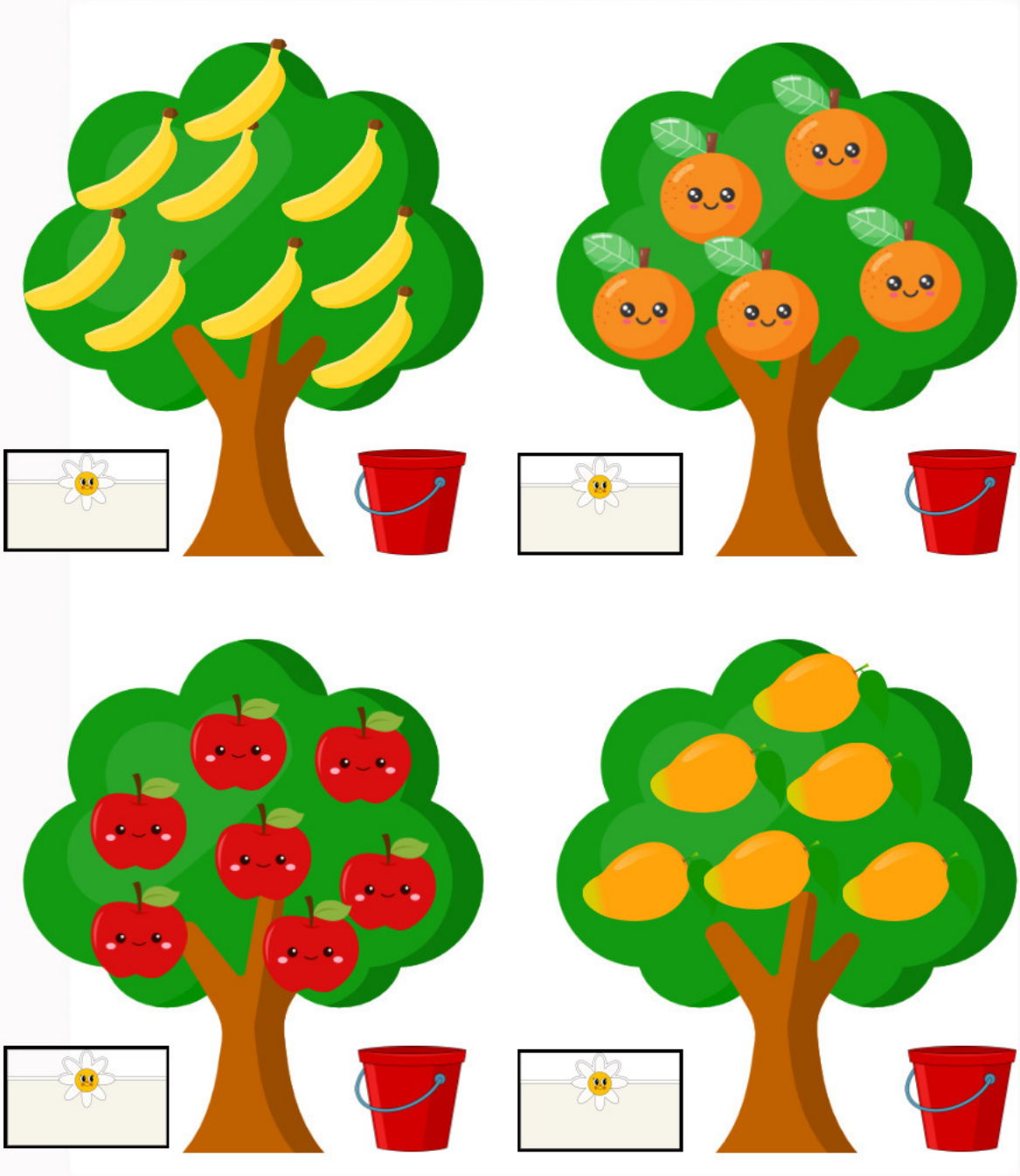

اكتب عدد كل مجموعة

SHREM ARTS
www.shremarts.com

اكتب عدد الفواكة

SHREM ARTS
www.shremarts.com