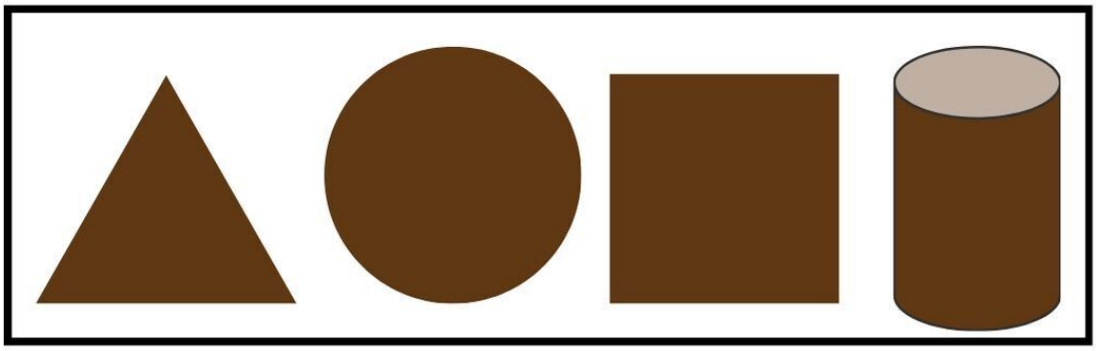

أسطوانة

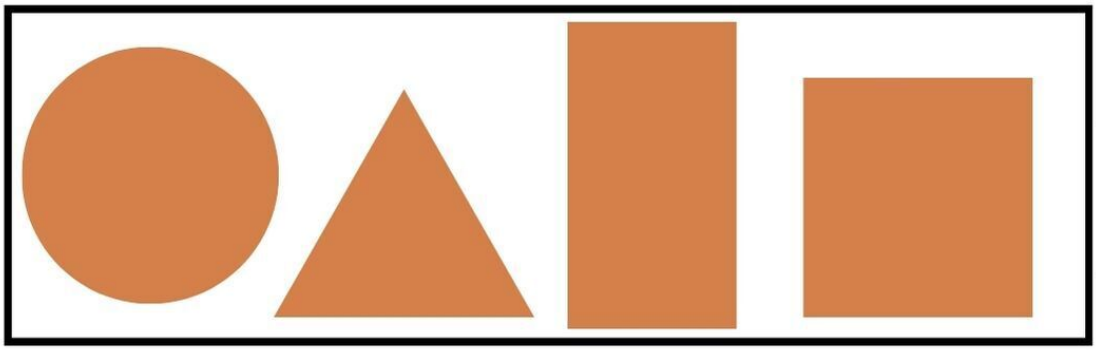

مثلث

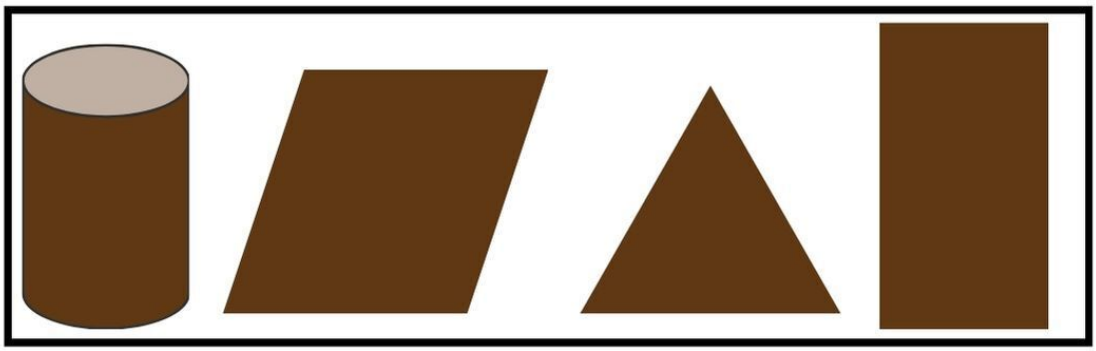

مستطيل

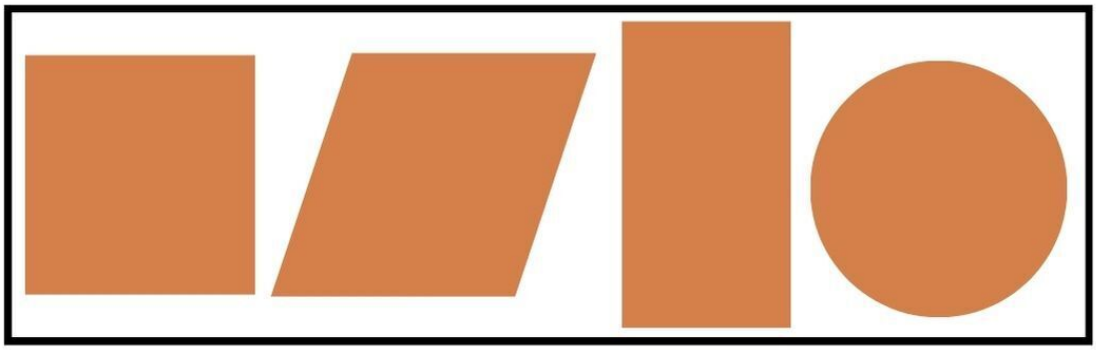

مربع

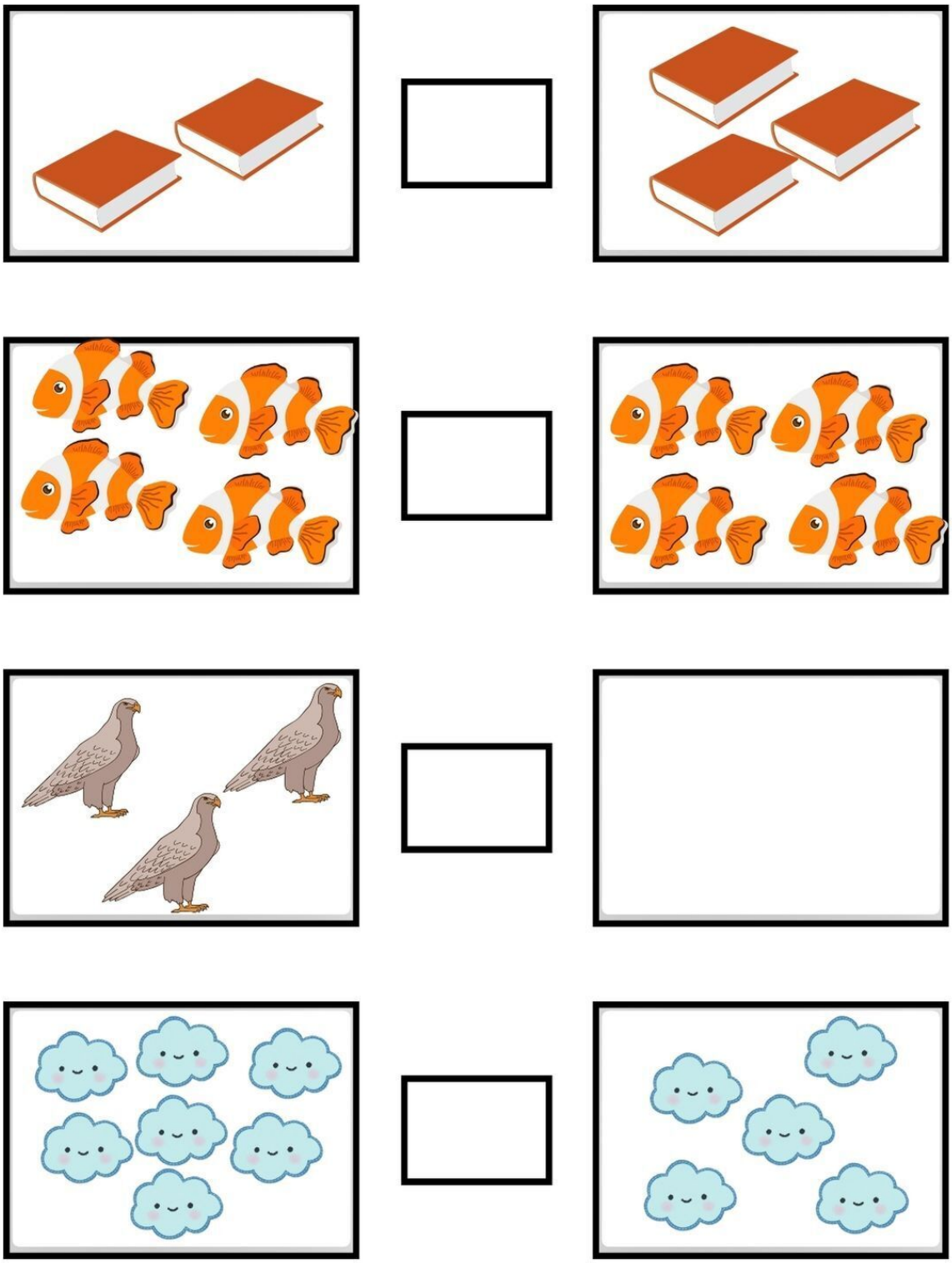

ضع دائرة حول الشكل الصحيح

SHREM ARTS
www.shremarts.com

ضع علامة <أو>أو=

SHREM ARTS
www.shremarts.com

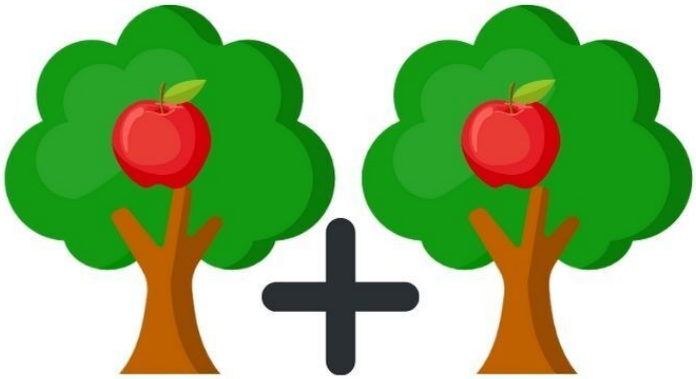

٣

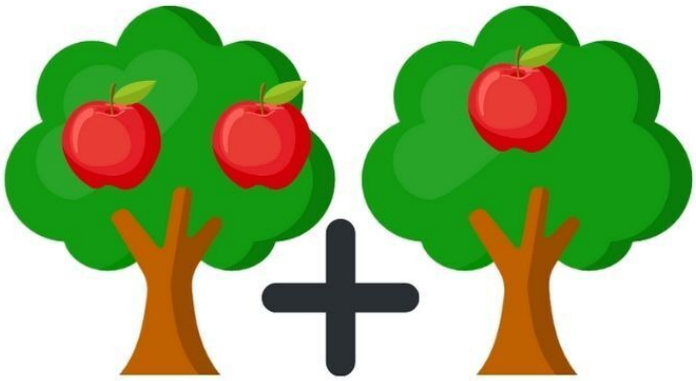

٤

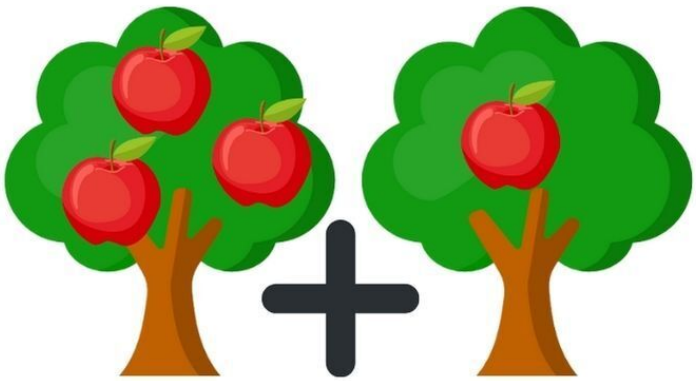

٢

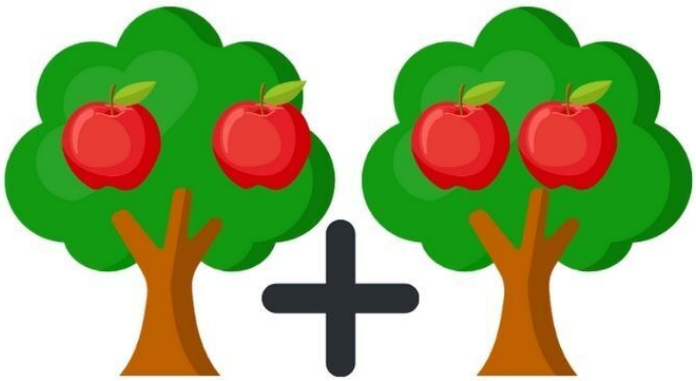

٤

اجمع الاشكال الموجودة بالشجرة ثم صل بالناتج

SHREM ARTS
www.shremarts.com

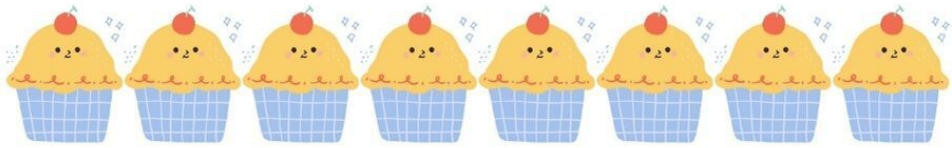	٨ - ٥
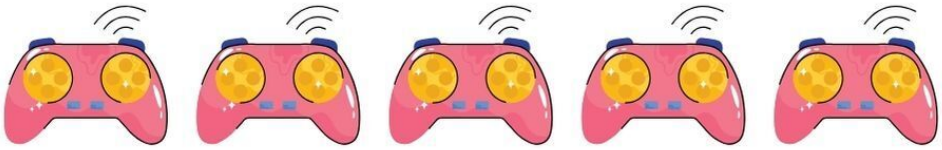	٥ - ٣
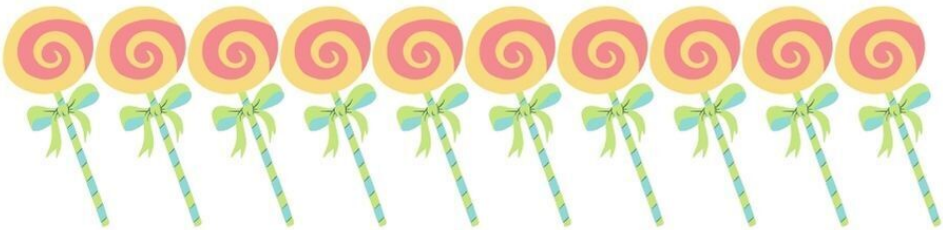	١٠ - ٥
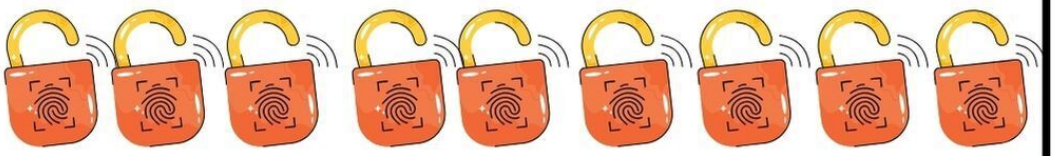	٩ - ٥
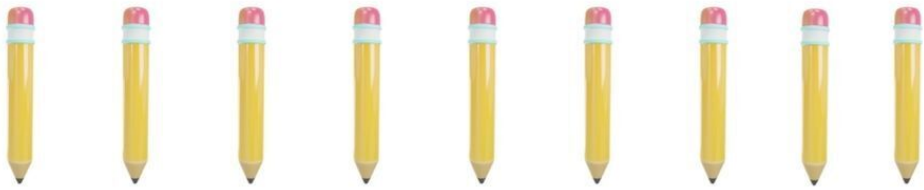	٩ - ٣
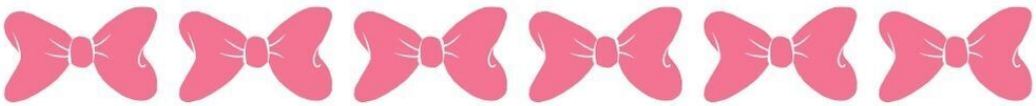	٦ - ١

اطرح الارقام من خلال الاشكال واكتب الناتج

SHREM ARTS
www.shremarts.com

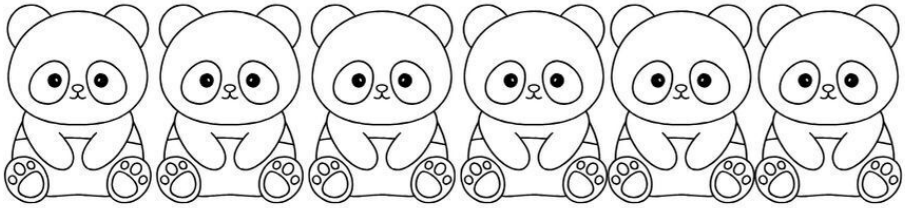

٣+٣

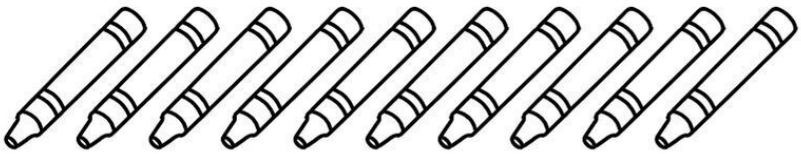

٥+٤

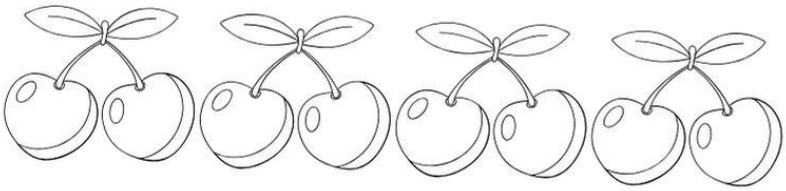

٢+١

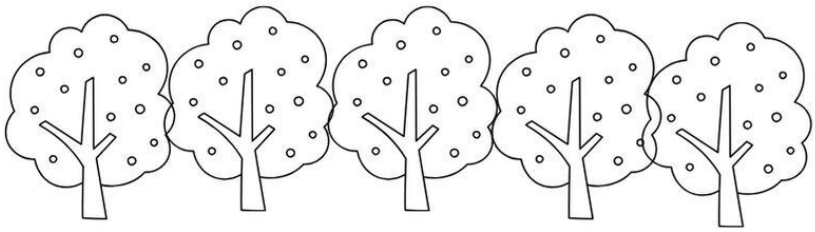

٣+٢

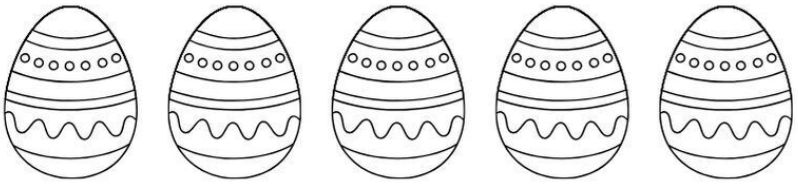

٢+٢

اجمع الارقام ثم لون الاشكال حسب الناتج

SHREM ARTS
www.shremarts.com

SHREM ARTS
www.shremarts.com

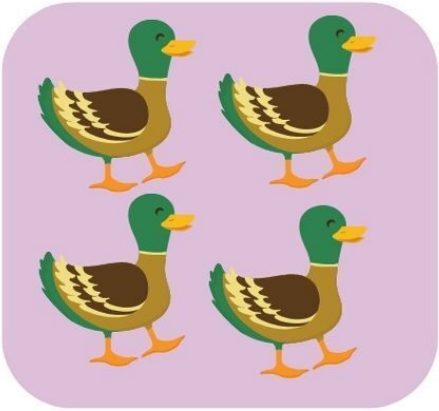

٥ + ٥ =

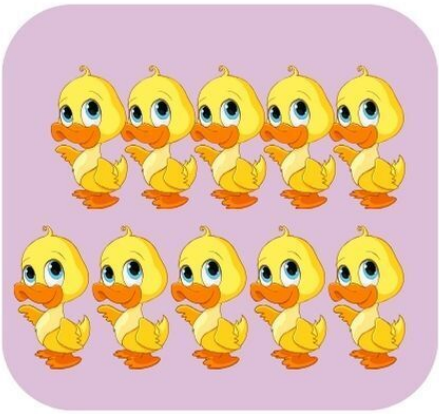

٣ + ١ =

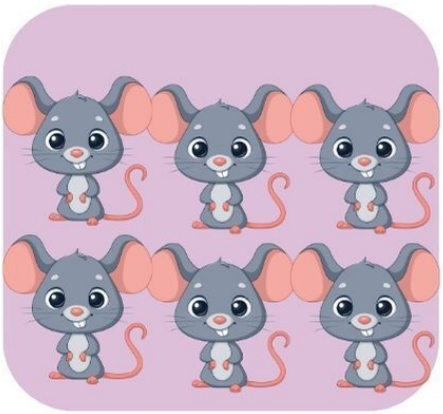

٣ + ٠ =

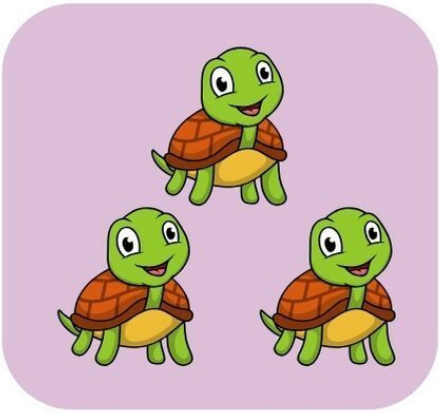

٤ + ٢ =

اجمع الارقام ثم صل بالناتج

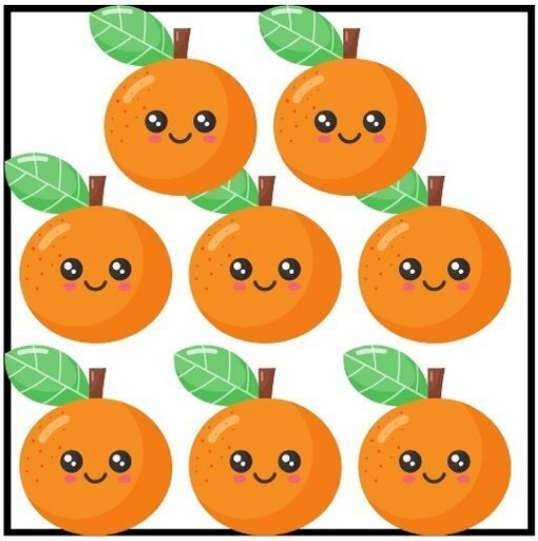

٢ ٨ ٤

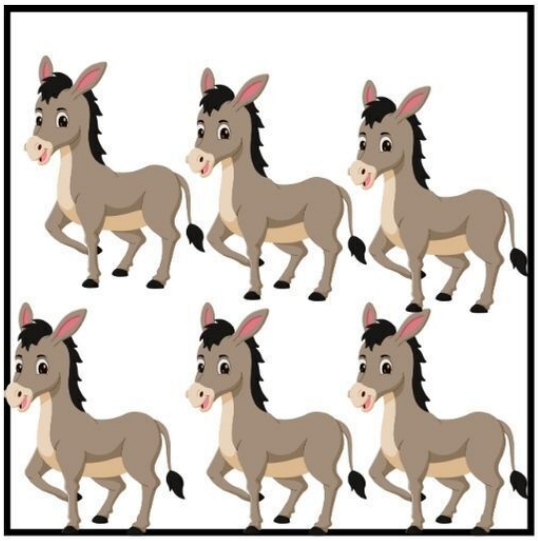

٩ ٣ ٦

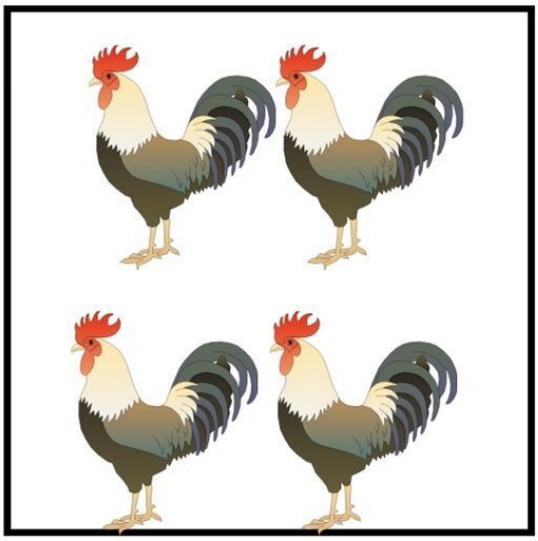

١ ٤ ٨

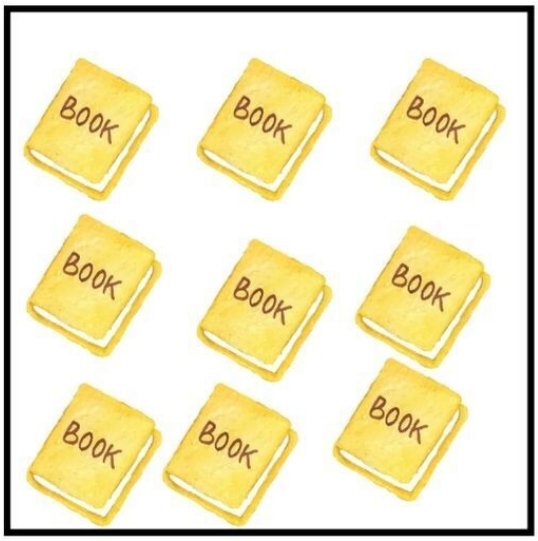

٣ ٩ ٥

أختر الرقم الصحيح

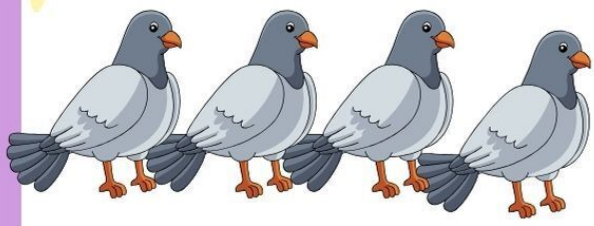

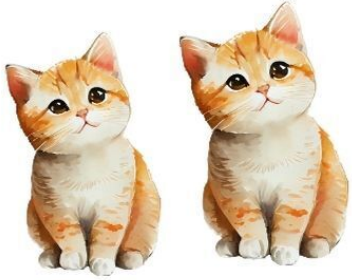

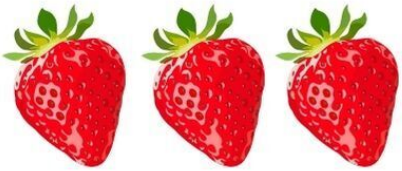

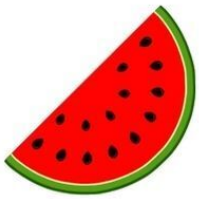

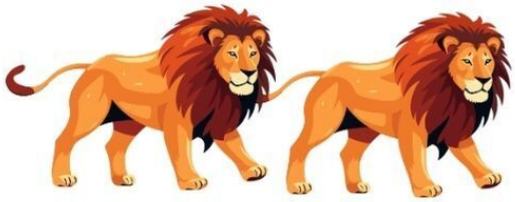

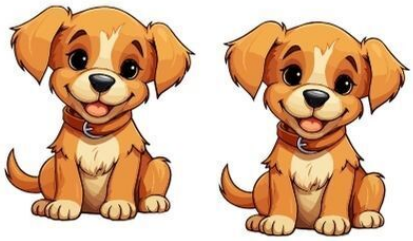

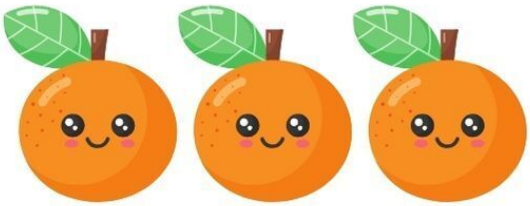

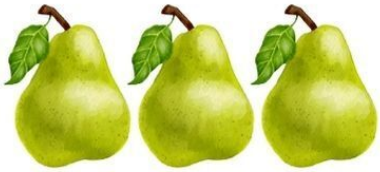

SHREM ARTS
www.shremarts.com

ضع علامة < أو > أو =

SHREM ARTS
www.shremarts.com

٤-٢=

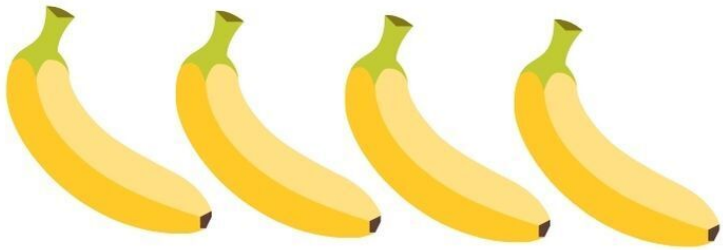

٥-١=

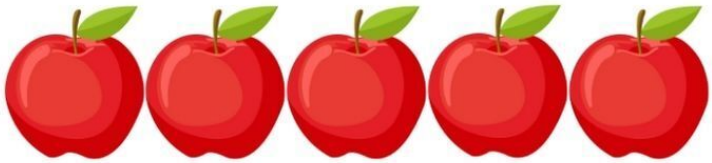

٤-٤=

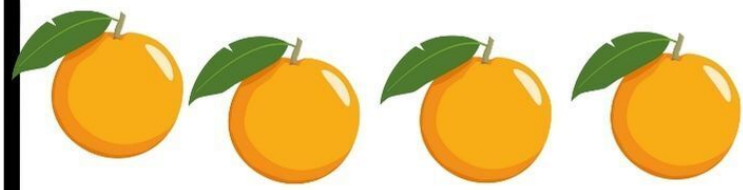

٣-١=

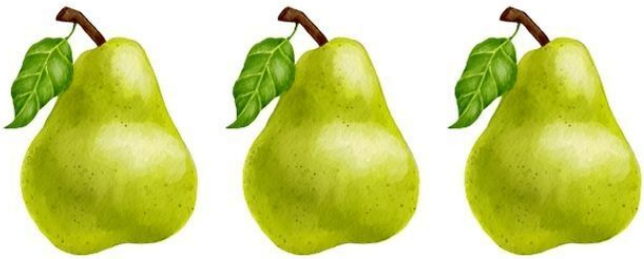

٦-٥=

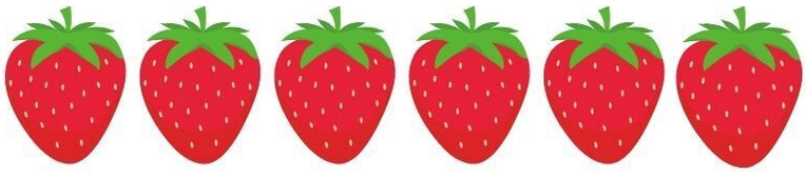

إطرح الكميات واكتب الناتج

SHREM ARTS
www.shremarts.com

١+٥

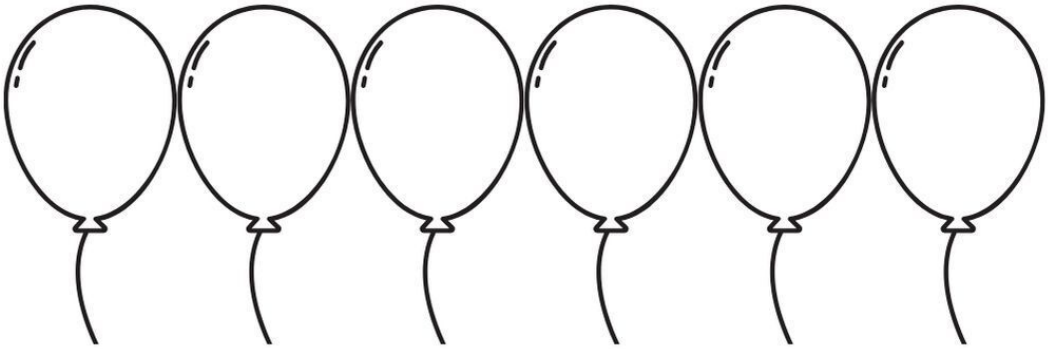

٢+٢

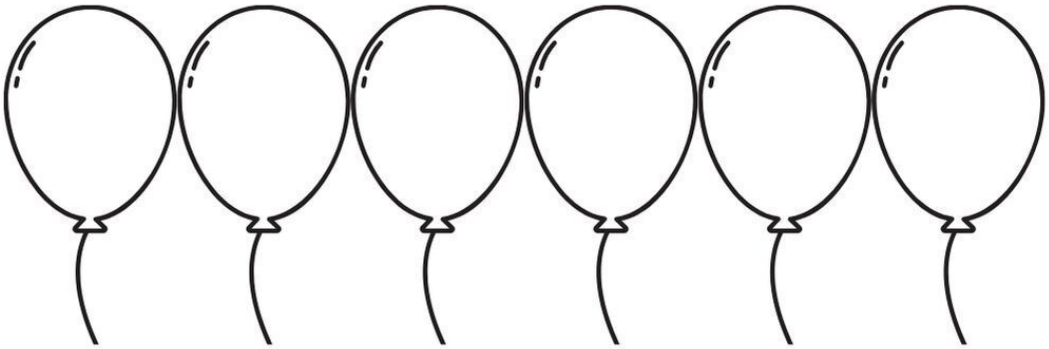

١+٢

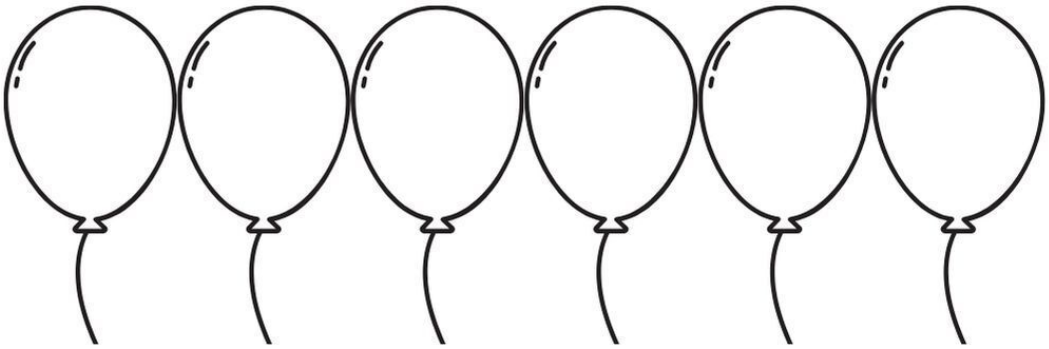

١+٣

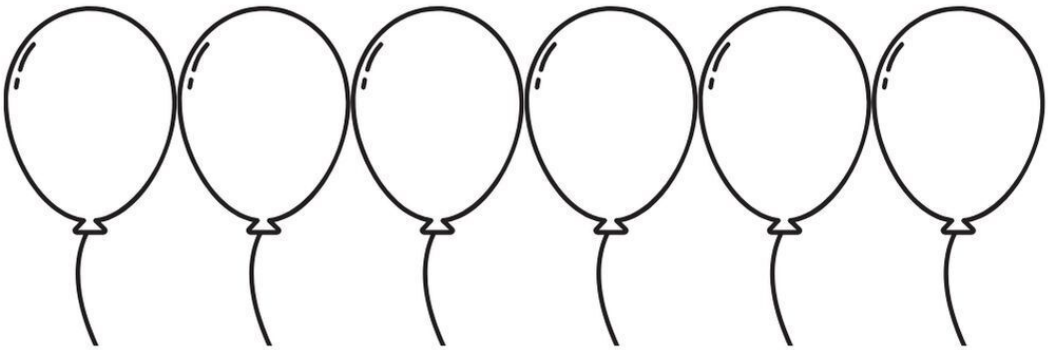

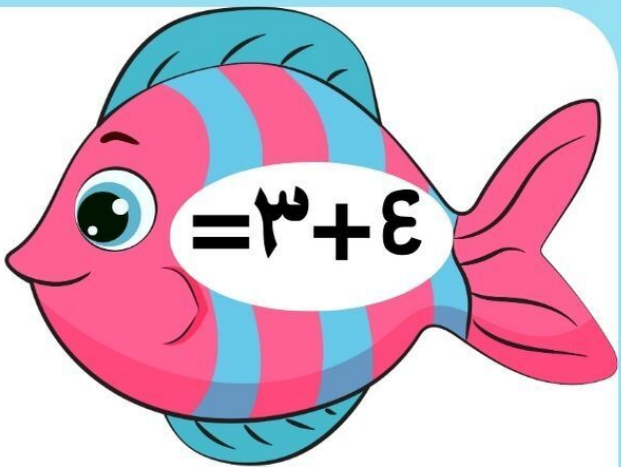

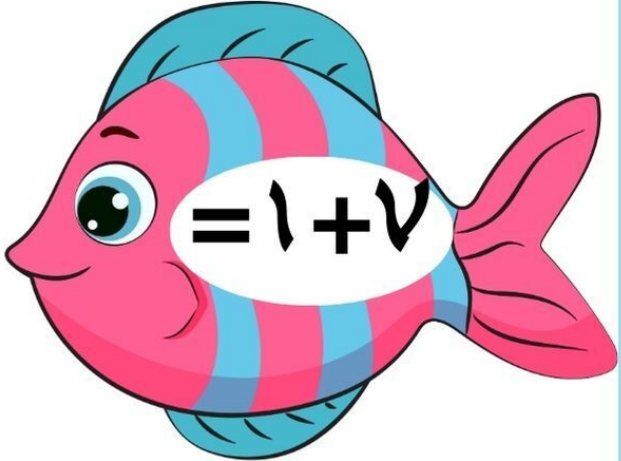

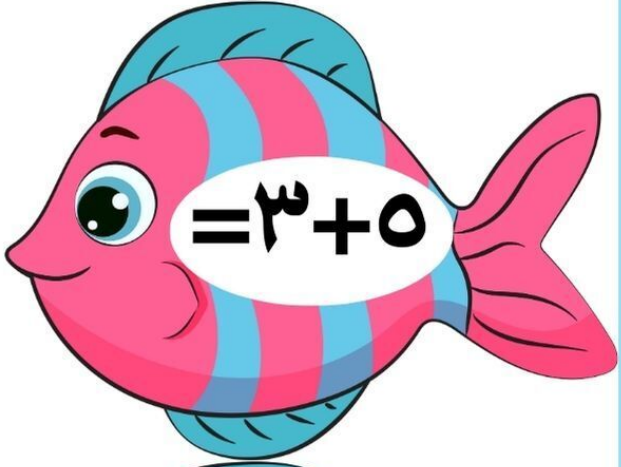

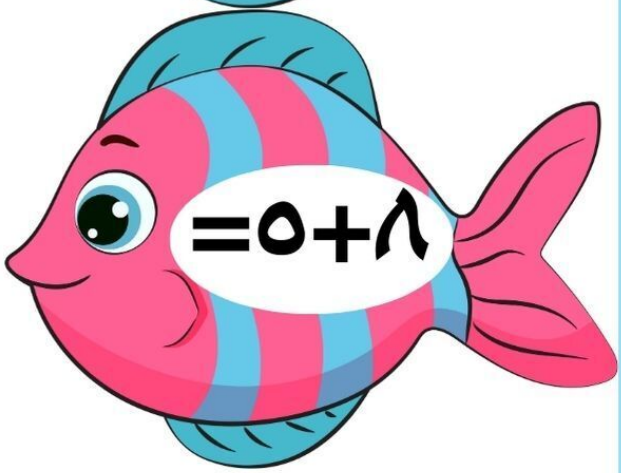

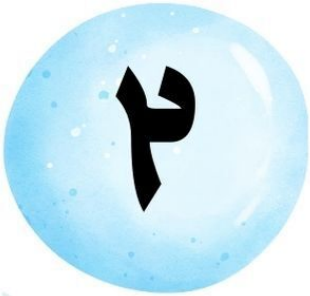

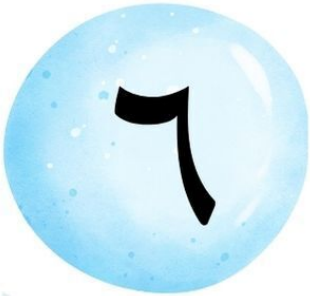

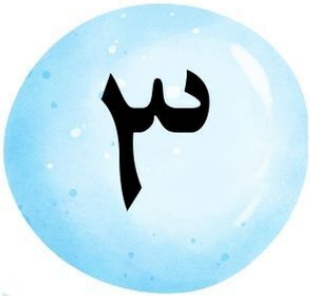

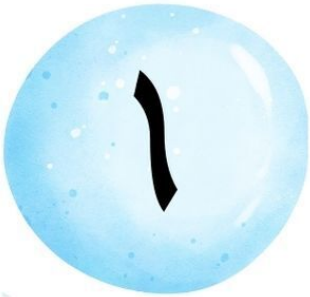

أجمع ولون العدد المناسب من البالون

SHREM ARTS
www.shremarts.com

صل جملة الجمع بالناتج الصحيح

SHREM ARTS
www.shremarts.com

٤٥
١٩ ٢٢

٢٧
٣٥ ٢٤

٩
١٣ ١١

٢٣
١٥ ٤٣

رتب الاعداد من ألاكبر إلي الاصغر

SHREM ARTS
www.shremarts.com

SHREM ARTS
www.shremarts.com

٢٦

٣٨

٩٧

٤٥

قسم العدد الي آحاد وعشرات

٦٦	٦٦	٦١	٣٧	٦٦
٦٦	٧٧	٥١	١٤	٧٧
٦٦	٦٦	٦٦	٥٥	٦٦
١٣	٢٩	٦٦	١١	٤٥
٣٩	٣٢	١٤	٤٤	٤٣

ضع دائرة حول منزلة العشرات

SHREM ARTS
www.shremarts.com

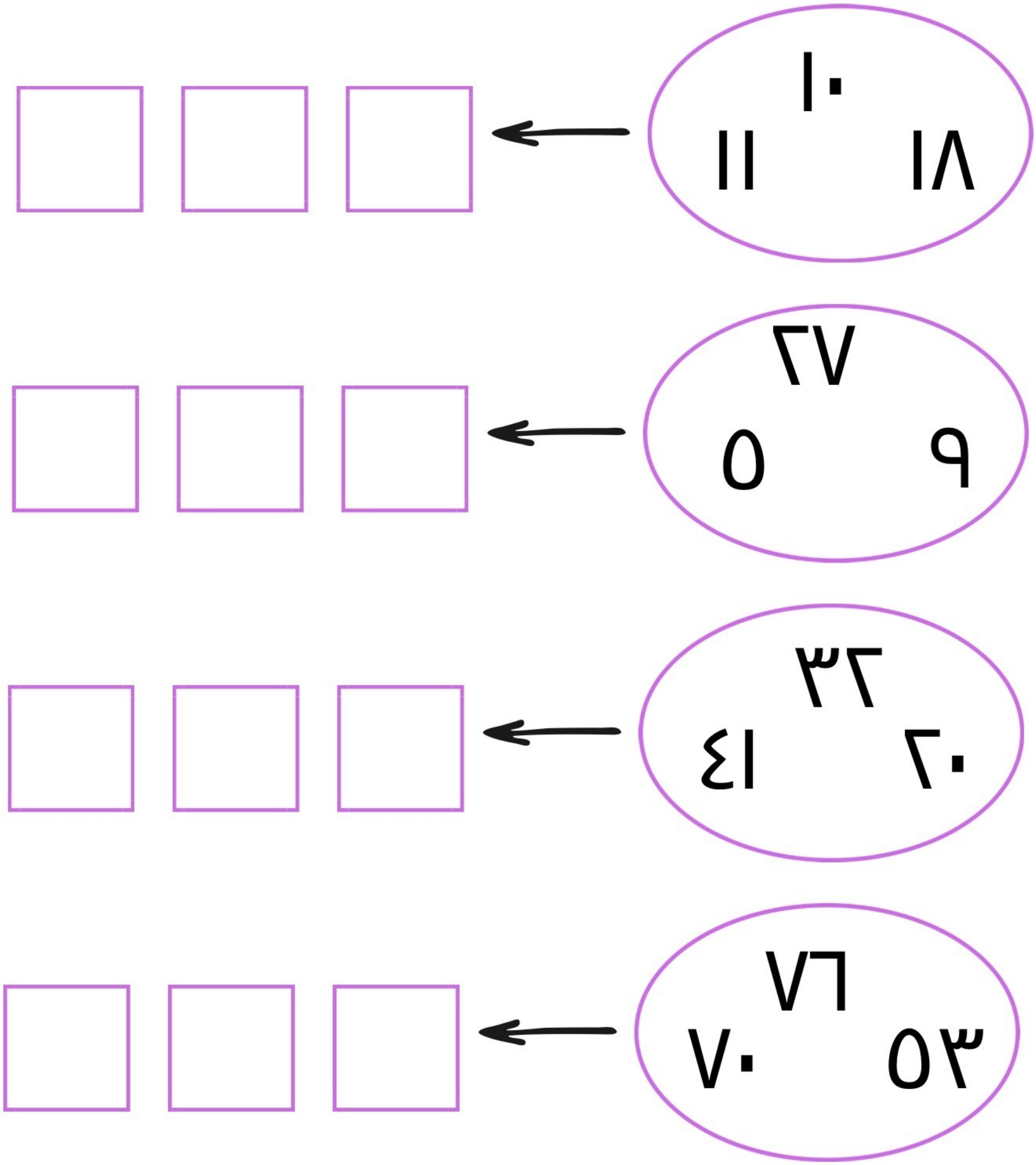

رتب الاعداد من الاصغر الي الاكبر

SHREM ARTS
www.shremarts.com

SHREM ARTS
www.shremarts.com

٥ + ٣ =

١٠ + ٥ =

٤ + ١ =

٧ + ٣ =

٥ + ٦ =

٩ + ٢ =

اجمع ثم اكتب الناتج الصحيح

١٥

٤

١٣

١٧

٩

اكتب العدد السابق

SHREM ARTS
www.shremarts.com

١١ - ٨ - ٥ - ٩	١ ٣ ٨ ١٢
- - - - - - - - - -	- - - - - - - - - -
٢٠ ١٠ ٣٠	١٧ ٩ ٣ ٧
- - - - - - - - - -	- - - - - - - - - -
١٥ ٢ ٨ ٤	١٣ ٦ ٩ ٢٠
- - - - - - - - - -	- - - - - - - - - -
٠ ١٤ ٣ ٨	٧ ٥ ١٨ ١٦
- - - - - - - - - -	- - - - - - - - - -

رتب تصاعديًا "من الأصغر إلى الأكبر"

SHREM ARTS
www.shremarts.com

SHREM ARTS
www.shremarts.com

= 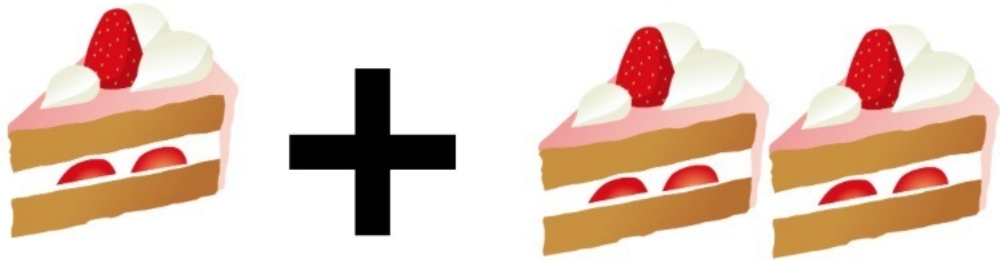

= 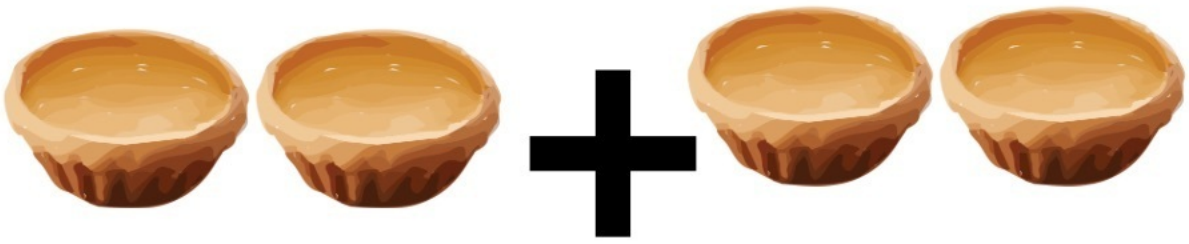

= 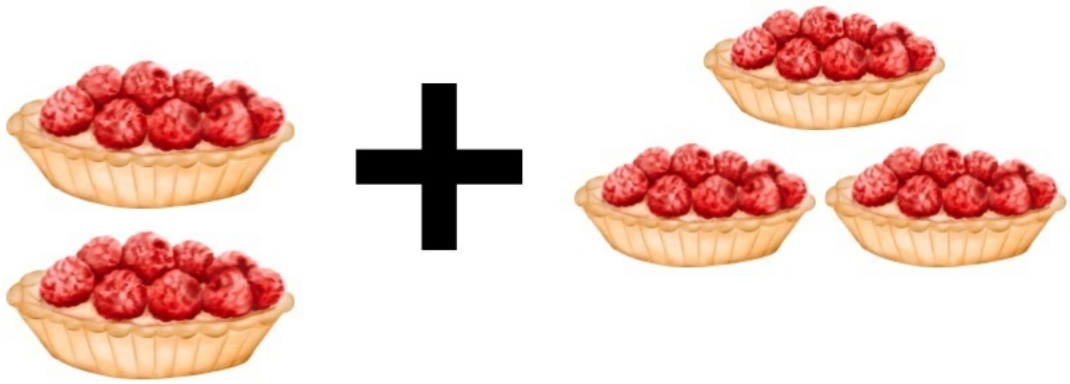

= 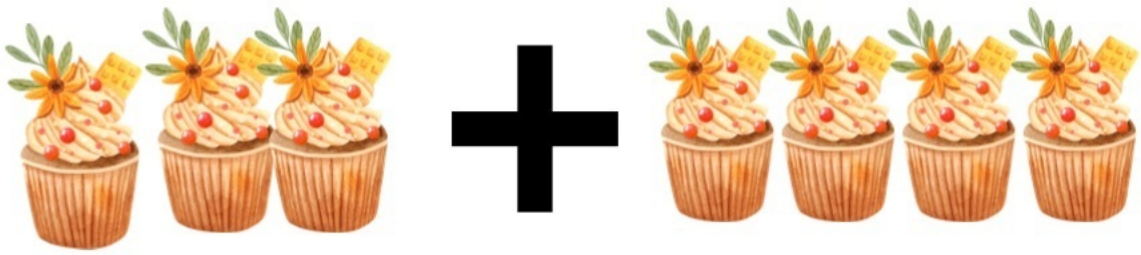

= 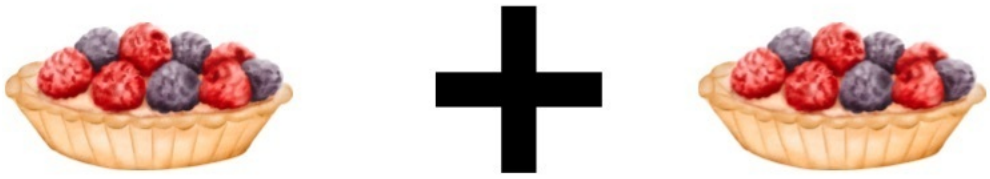

اجمع ثم اكتب الناتج الصحيح

٨		١
٥		١٠
١٢		٢١
٢		٥
٩		١٥
٢٠		١١

ضع علامة <، >، =

SHREM ARTS
www.shremarts.com

SHREM ARTS
www.shremarts.com

= 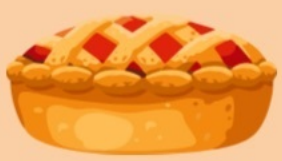 + 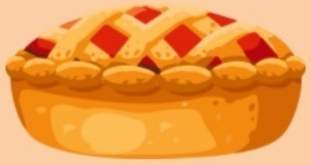

= 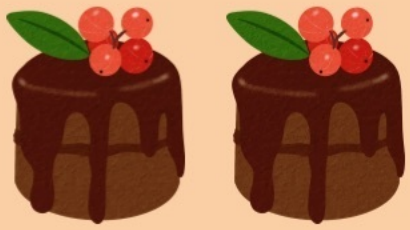 + 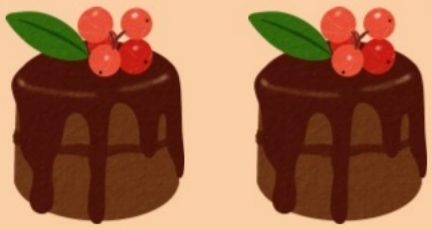

= 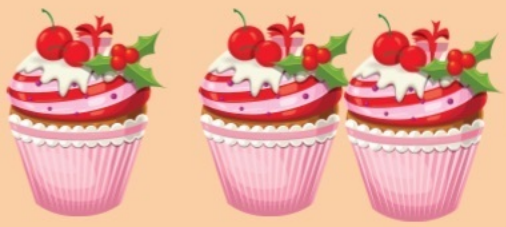 + 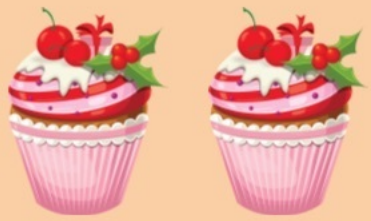

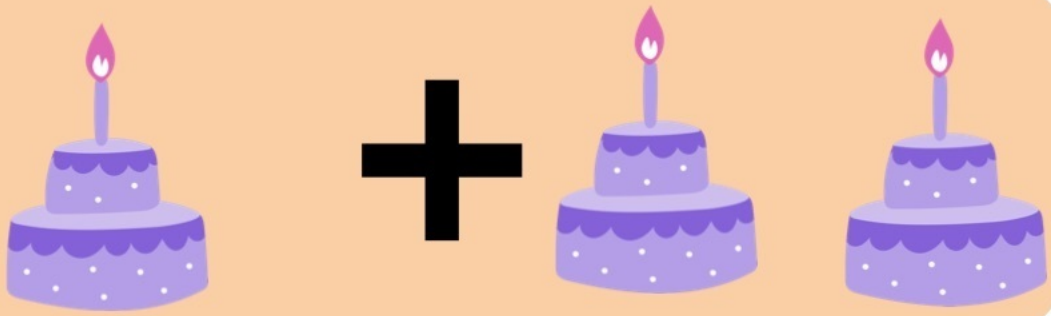 + =

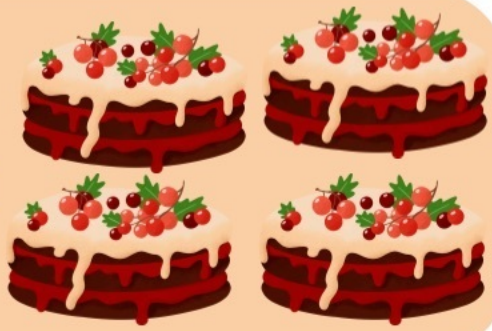 + 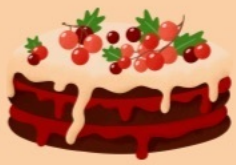 =

عد الكعكات ثم اكتب الناتج الصحيح

٩ - ٥ =.....

١١ - ٦ =.....

٤ - ٤ =.....

٣ - ١ =.....

٥ - ١ =.....

٩ - ٤ =.....

١٠- ٥ =.....

١٨ - ٨ =.....

٦ - ١ =.....

٨ - ٢ =.....

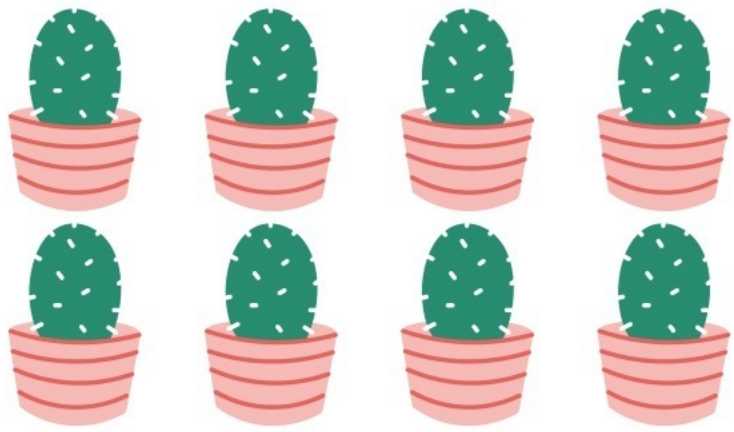

اطرح الارقام واكتب الناتج الصحيح

SHREM ARTS
www.shremarts.com

٨ - ٣ = ☐

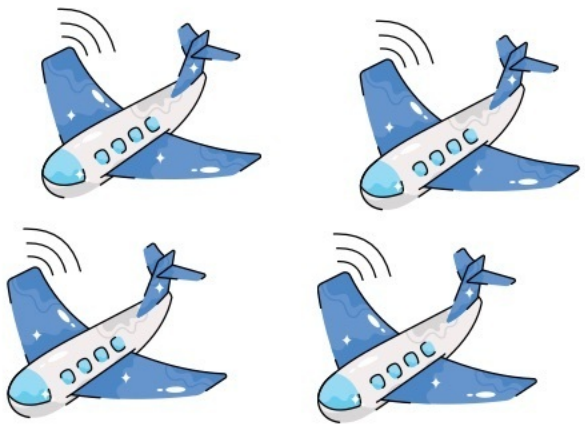

٤ - ٤ = ☐

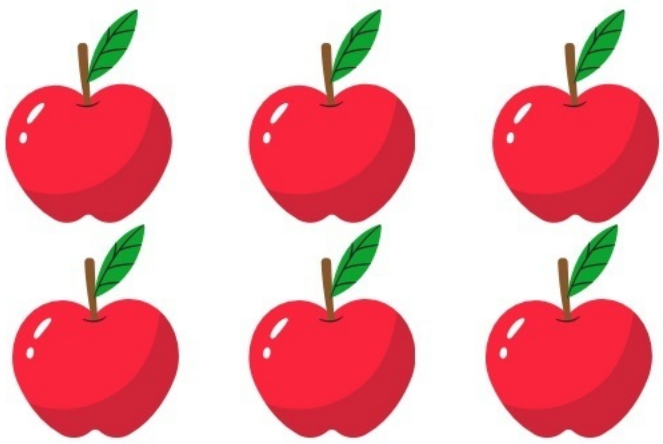

٦ - ٢ = ☐

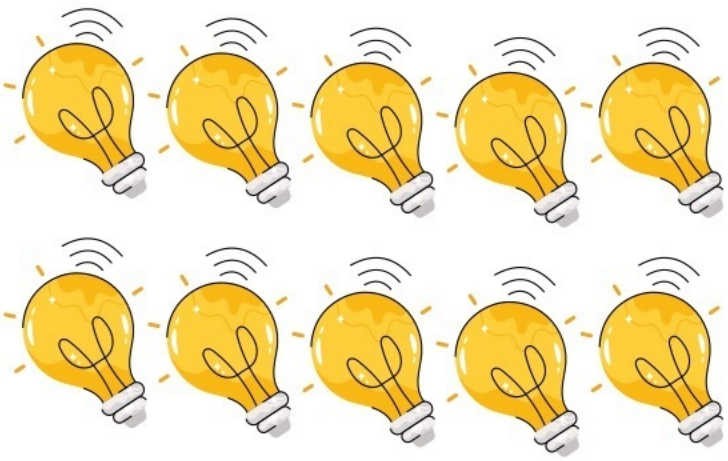

١٠ - ٥ = ☐

اطرح الاشياء ثم اكتب الناتج الصحيح

SHREM ARTS
www.shremarts.com

٥ + ٣ = ٨ ٦ ٢

٤ + ٣ = ٧ ٨ ٥

٨ + ٢ = ١ ٦ ١٠

٩ + ١ = ١٠ ٧ ٢

٤ + ١ = ٩ ٥ ٣

اجمع ثم لون الناتج الصحيح

SHREM ARTS
www.shremarts.com

٥
− ١

٦
− ٤

٩
− ٤

٧
− ٢

٤
− ٠

٨
− ٥

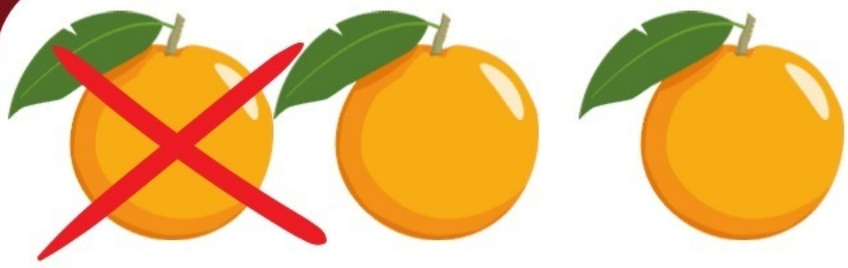

اطرح الارقام و اكتب العدد الصحيح

SHREM ARTS
www.shremarts.com

٣- ١ =

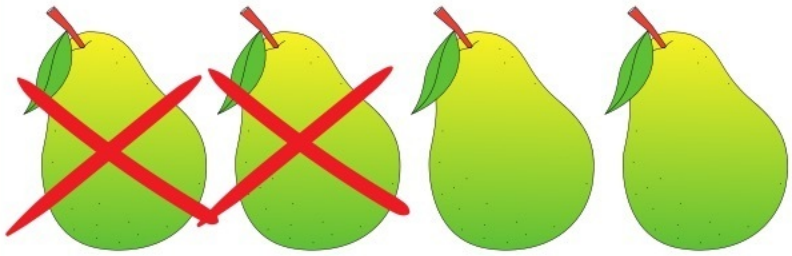

٤ - ٢ =

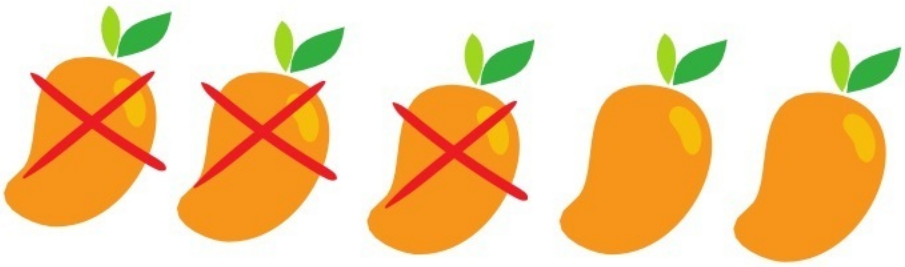

٥- ٣ =

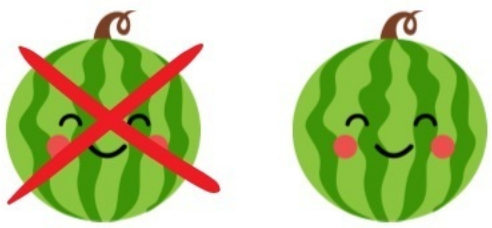

٢- ١ =

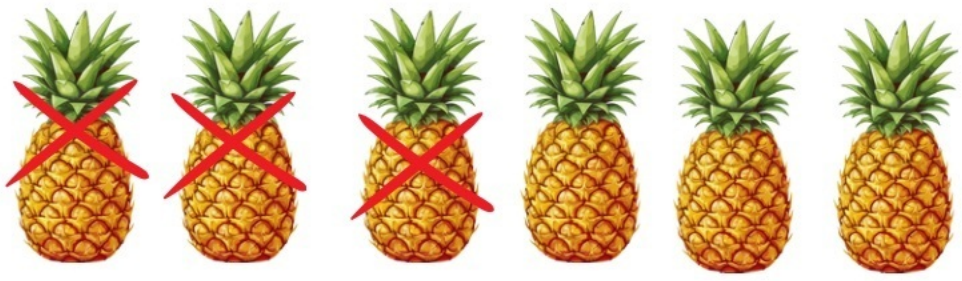

٦- ٣ =

عد ثم اطرح و اوجد الناتج الصحيح

SHREM ARTS
www.shremarts.com

٩+١ =

٤+٣ =

٤+١ =

٧+٨ =

٣+٥ =

٣+١ =

اجمع الارقام ثم اوجد الناتج

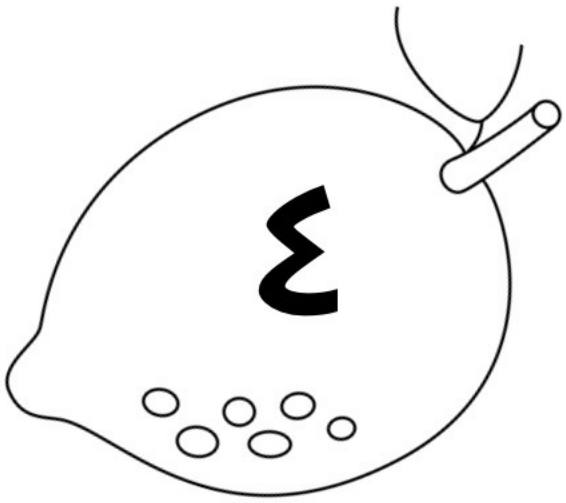

SHREM ARTS
www.shremarts.com

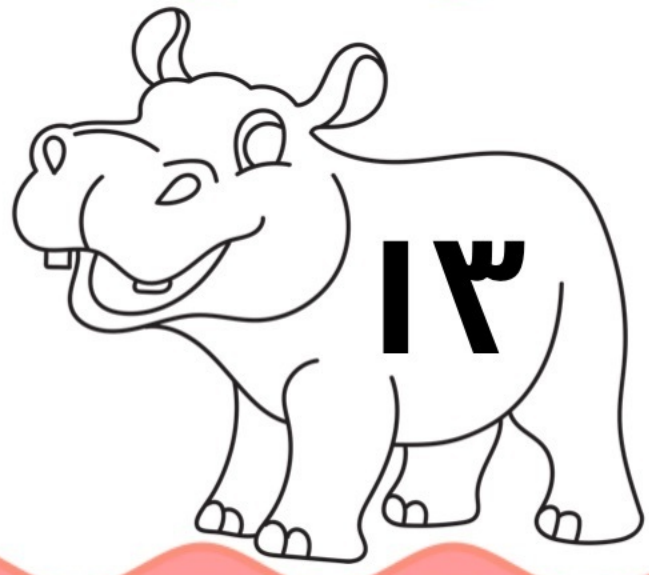

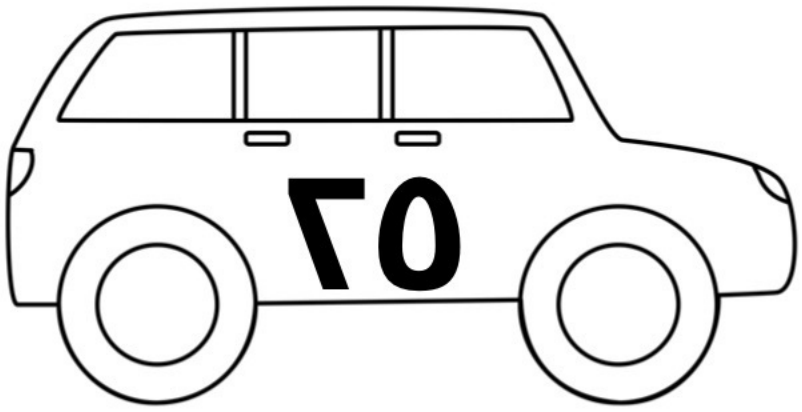

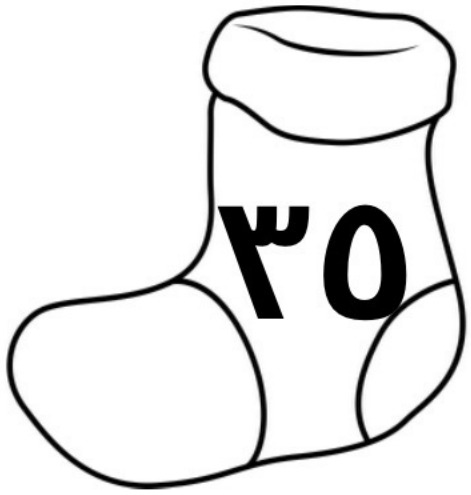

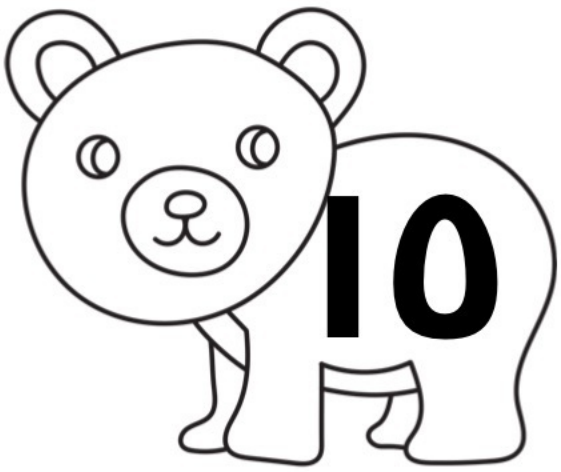

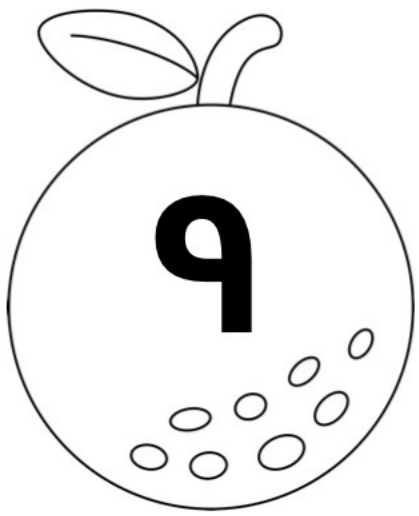

لون العدد الاكبر

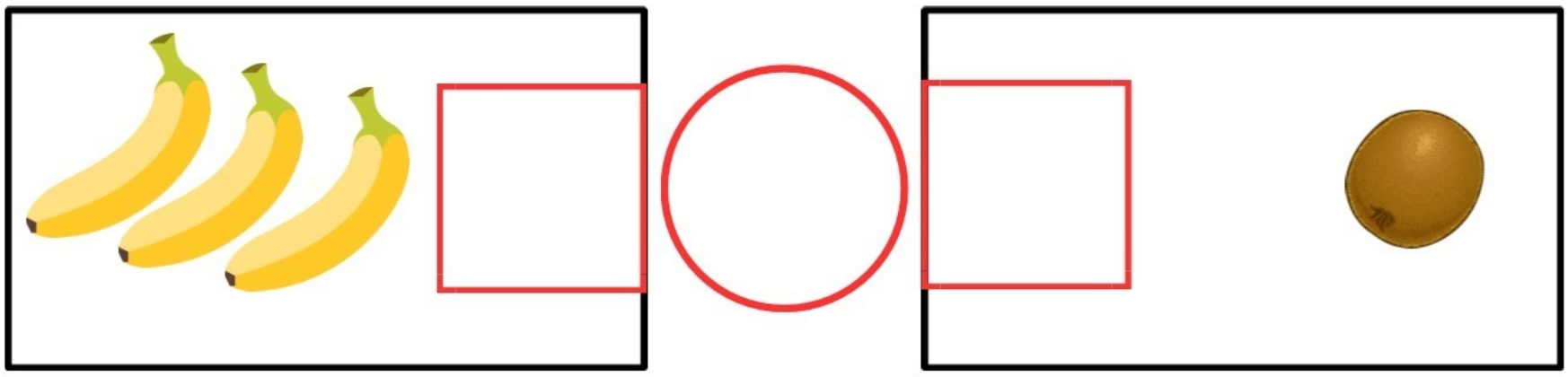

SHREM ARTS
www.shremarts.com

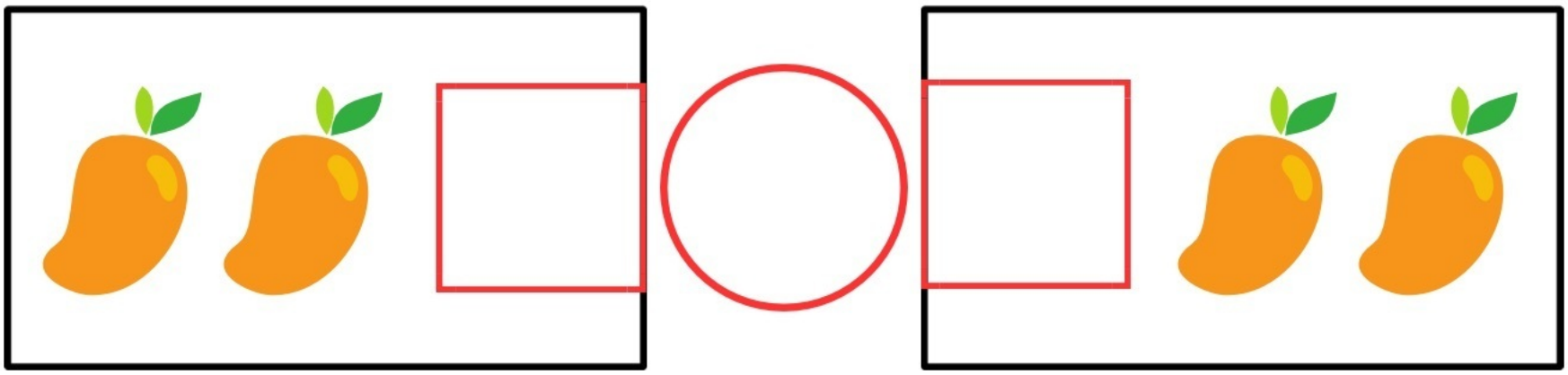

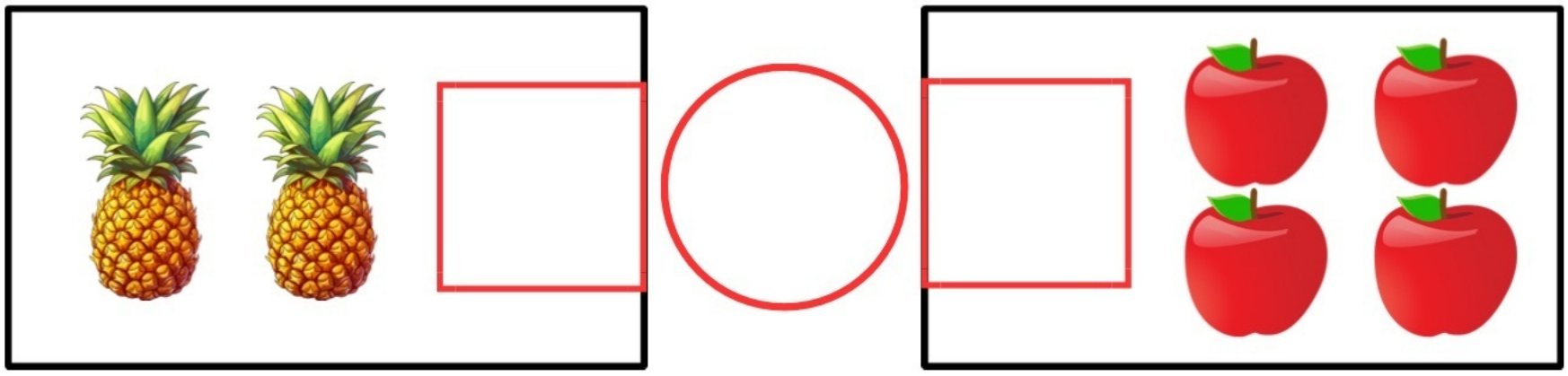

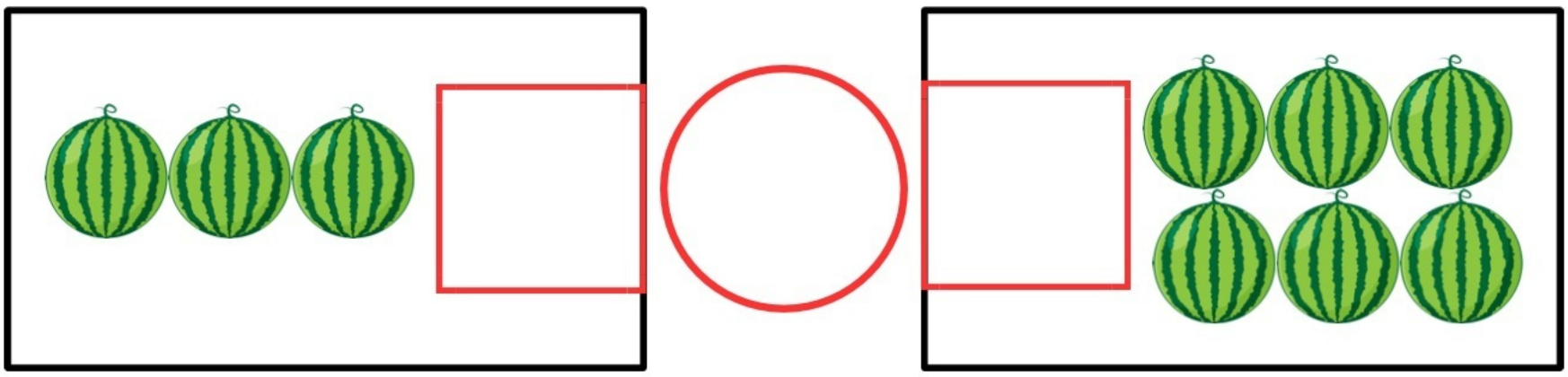

عد واكتب الرقم ثم ضع علامة < ، > ، =

SHREM ARTS
www.shremarts.com

١ - ٧ - ٩	٥ - ٢ - ١
٣٢ - ٢ - ١٩	١٥ - ٦ - ٣
١٣ - ٩ - ١	٢٢ - ١ - ٤
١٥ - ١٦ - ٧١	١١ - ٧ - ٩
٦ - ٧ - ٩	١٩ - ١٧ - ٣
٢ - ٣ - ٤	٢٦ - ٤ - ٦
١١ - ١٤ - ١٥	٥ - ١ - ٣

ضع دائرة حول الرقم الاكبر

SHREM ARTS
www.shremarts.com

SHREM ARTS
www.shremarts.com

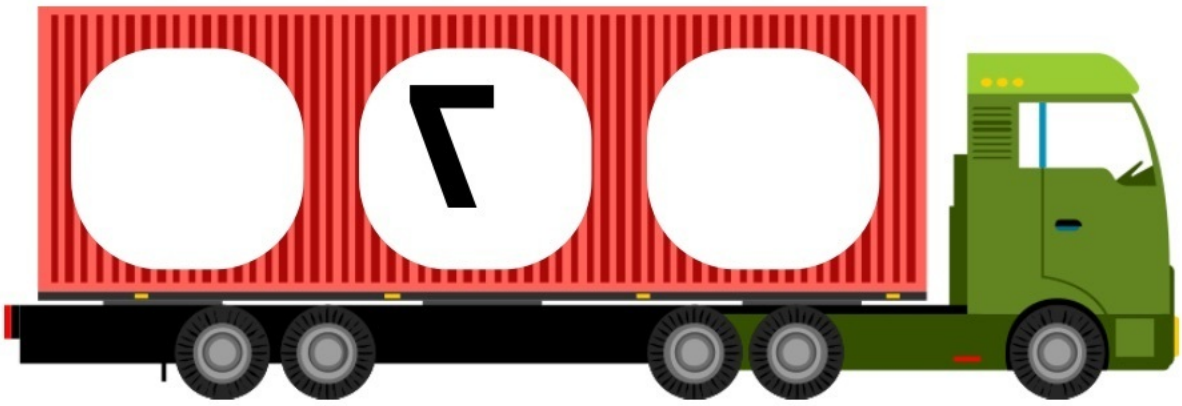

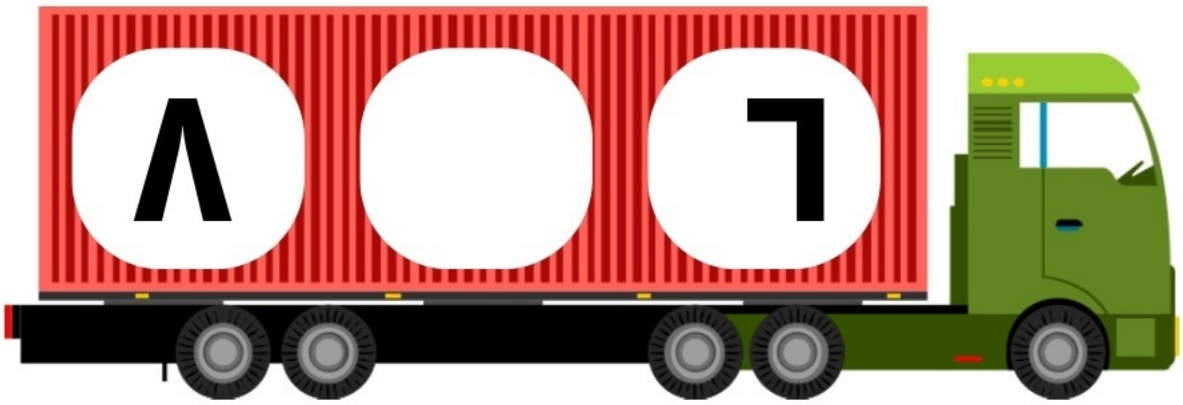

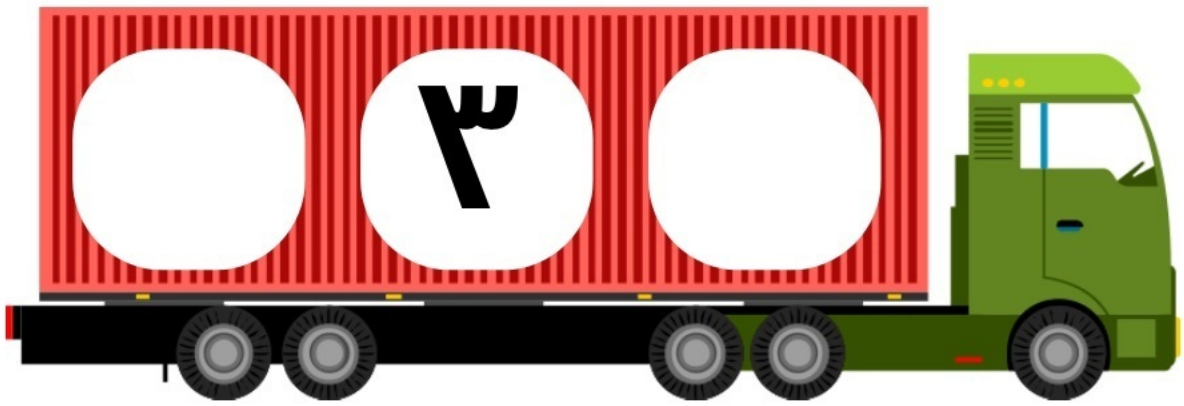

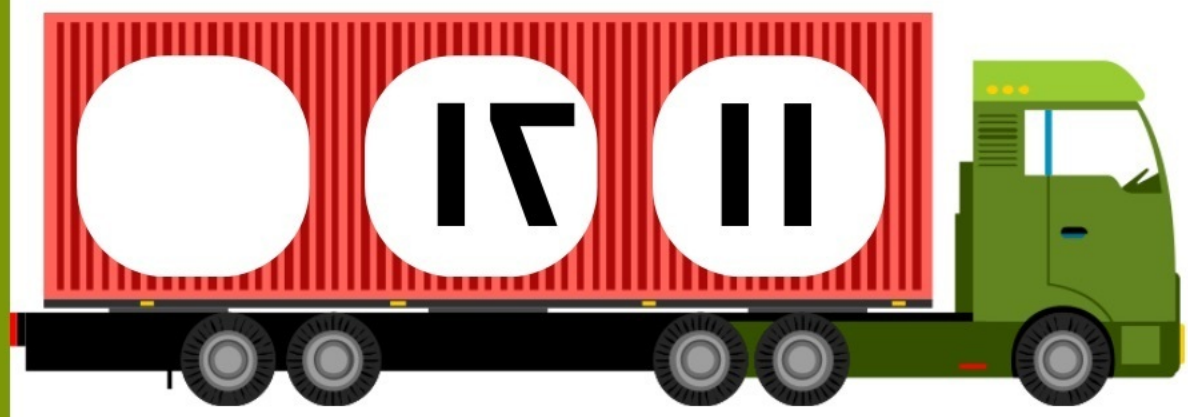

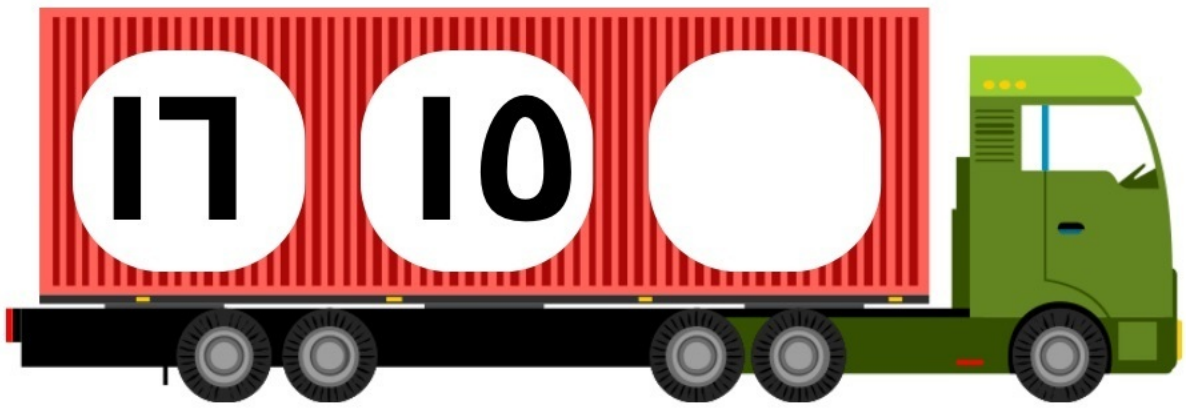

اكتب الرقم السابق او التالى أو الاوسط للارقام