SHREM ARTS
www.shremarts.com

٣ + ١	٥ + ٢	٧ + ٠

٨ + ٠	٤ + ١	٦ + ٣

اجمع الأرقام ثم أكتب الناتج

SHREM ARTS
www.shremarts.com

١٤	١٥	
	٢١	٢٢
١٠		١٢
	١٧	
	٢٥	٢٦
٢٩	٣٠	
٢٢		٢٤

أكتب العدد الناقص

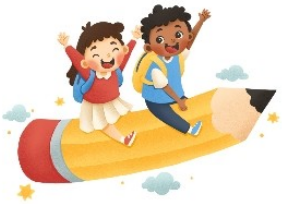

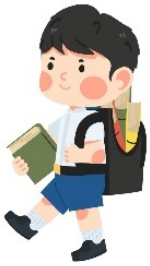

SHREM ARTS
www.shremarts.com

٢٠

٢٣

٢٥

٢٨

٣١

٣٤

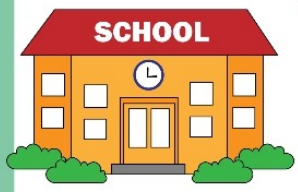

أكمل العدد الناقص

١٠

٢٦

١٧

٢٨

٢١

اكمل الاعداد الناقصة

SHREM ARTS
www.shremarts.com

SHREM ARTS
www.shremarts.com

٢٠		١٧
٢٣		٢٣
٢٥		٢٠
٢١		٢١
٢٩		٢٥
١٨		٢٦

ضع علامة < ، > ، =

SHREM ARTS
www.shremarts.com

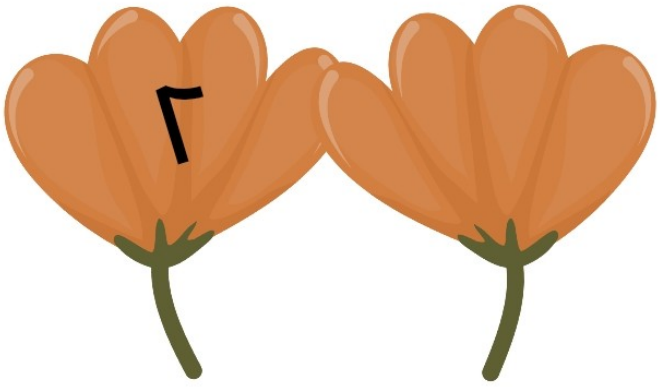

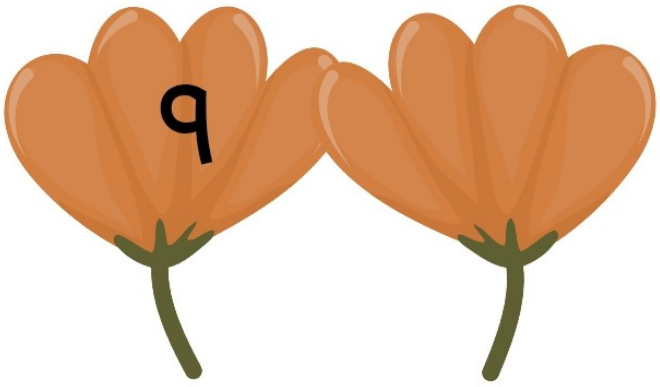

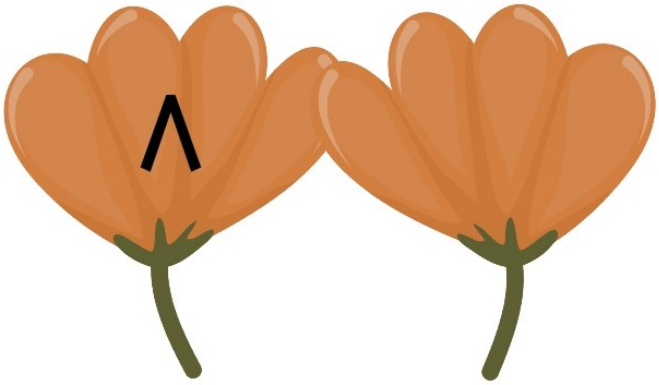

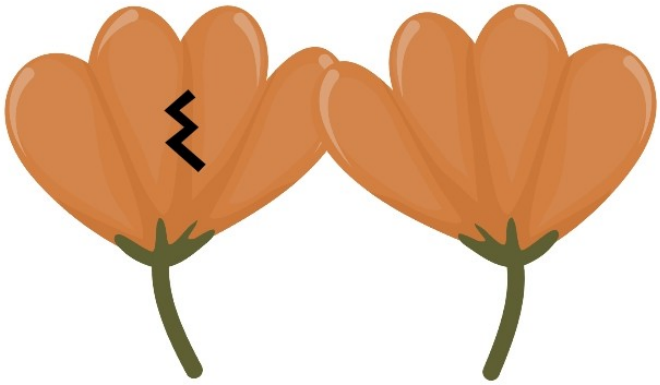

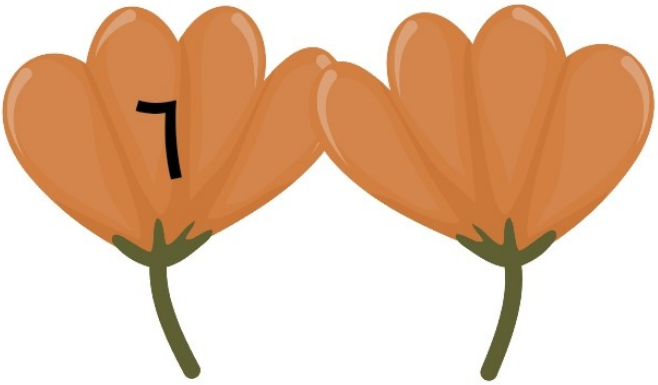

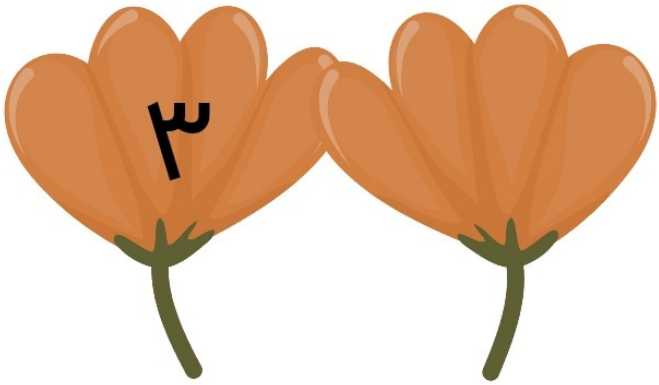

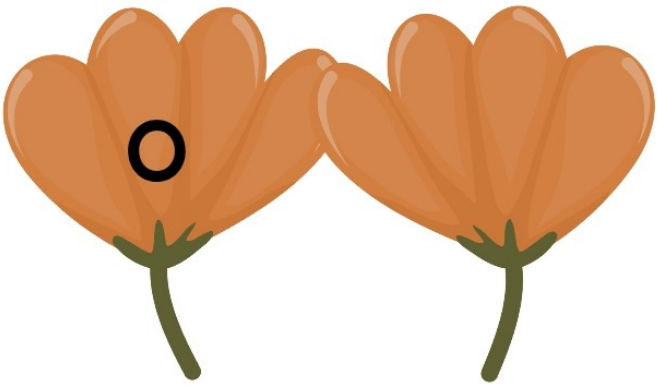

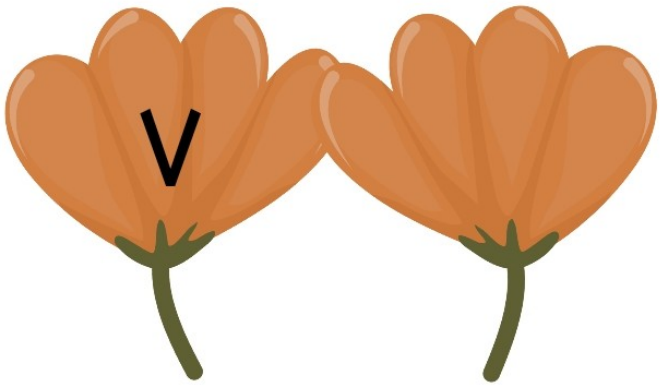

أكتب الرقم السابق

SHREM ARTS
www.shremarts.com

٤ + ٢ = _____

٩ + ١ = _____

٧ + ١ = _____

٣ + ٢ = _____

٣ + ٠ = _____

٤ + ٤ = _____

٦ + ٢ = _____

٣ + ٢ = _____

٥ + ٤ = _____

٧ + ٢ = _____

٣ + ١ = _____

٨ + ٠ = _____

اجمع الأرقام ثم أكتب الناتج

SHREM ARTS
www.shremarts.com

٤	-	٠	=	
٧	-	٥	=	
٥	-	١	=	
٣	-	٠	=	
٦	-	٢	=	
٨	-	٤	=	
٩	-	٣	=	

اطرح الأرقام ثم أكتب الناتج

SHREM ARTS
www.shremarts.com

١٠ - ٦ = _____

١١ - ٤ = _____

٩ - ٦ = _____

١٦ - ١٠ = _____

١٥ - ٦ = _____

٢٠ - ١٠ = _____

١٥ - ٣ = _____

اطرح ثم أكتب الناتج

SHREM ARTS
www.shremarts.com

١٣ + ٣ =

٩ + ٦ =

١٩ + ٣ =

١٠ + ٧ =

١٠ + ٨ =

١٦ + ٧ =

٥ + ٤ =

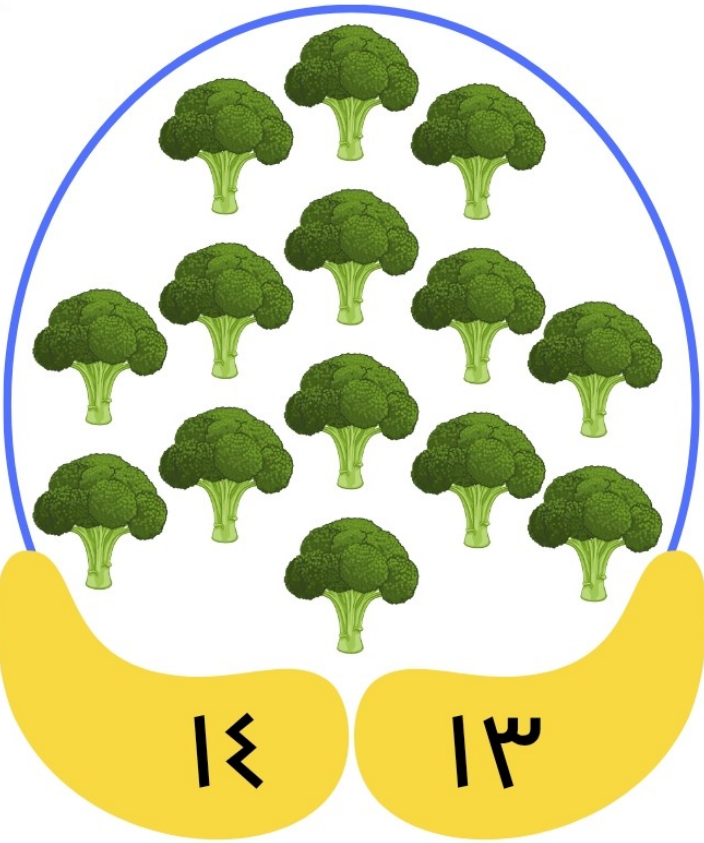

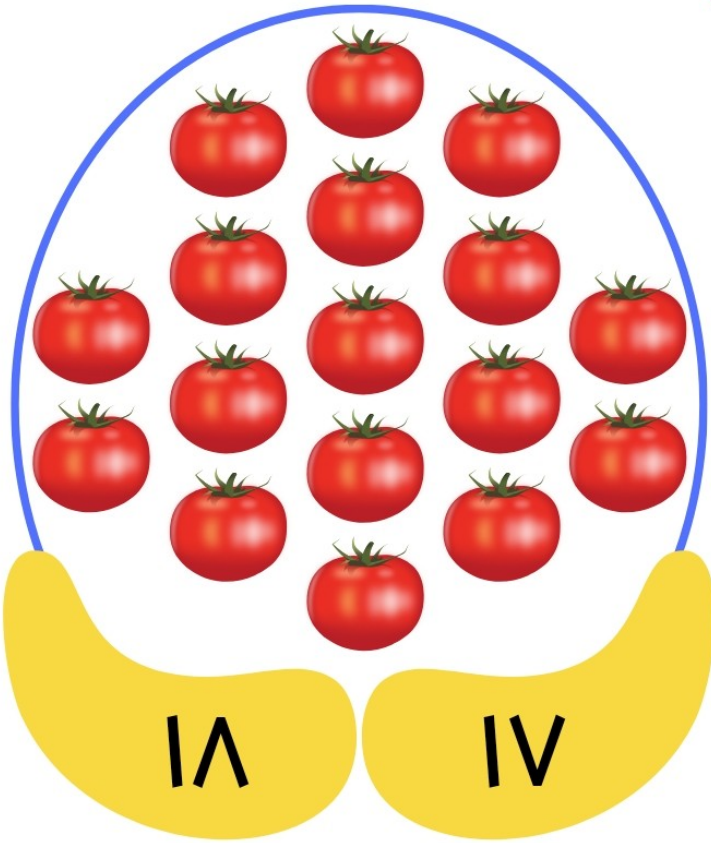

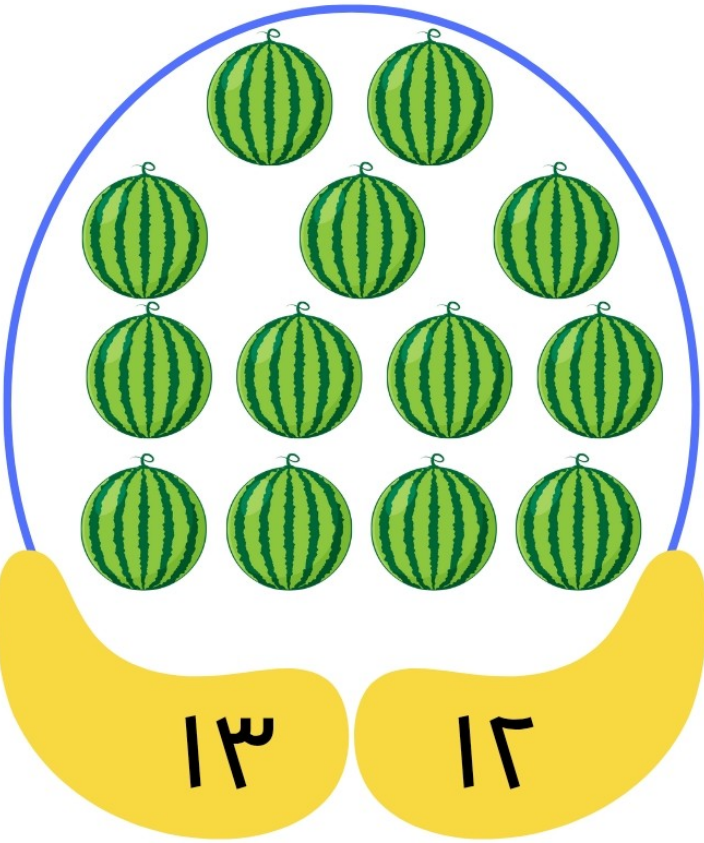

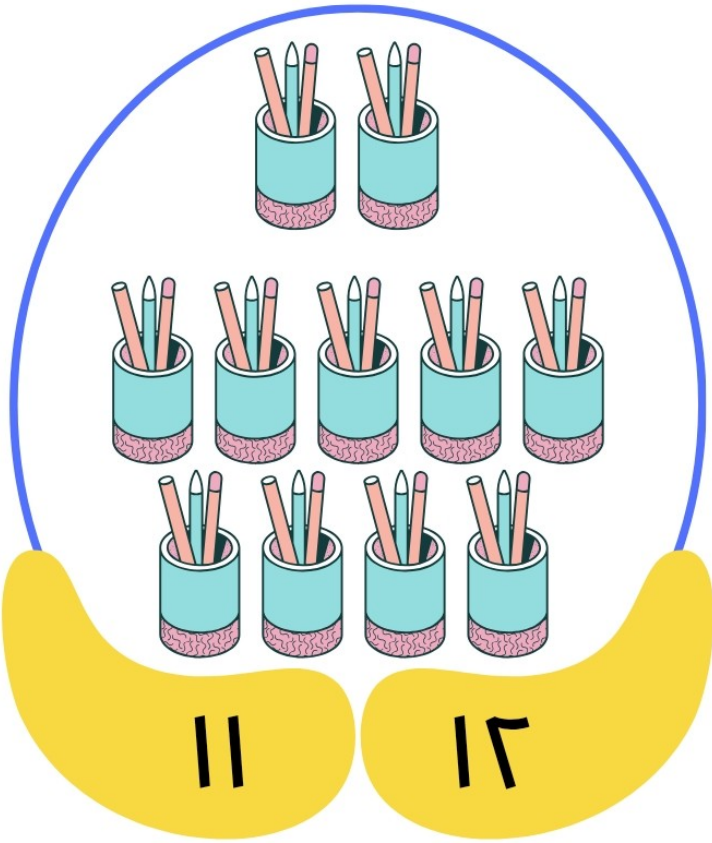

اجمع ثم أكتب الناتج

اختر العدد المناسب

SHREM ARTS
www.shremarts.com

٥	١٢
١٨	١٠
١٩	٣
٨	١٦
١	١١
٢٠	١٤

أكتب العدد التالي

SHREM ARTS
www.shremarts.com

١٢		١٠
١٨		١٩
١٧		١٧
١٢		١٢
١٨		٢٠
١٥		١٥

ضع علامة < أو > أو =

SHREM ARTS
www.shremarts.com

SHREM ARTS
www.shremarts.com

١٠ ___ ١٢

١٣ ___ ١٥

١٥ ___ ١٧

٢٥ ___ ٢٧

٢٢ ___ ٢٤

١٤ ___ ١٦

٢٦ ___ ٢٨

أكتب العدد الأوسط

SHREM ARTS
www.shremarts.com

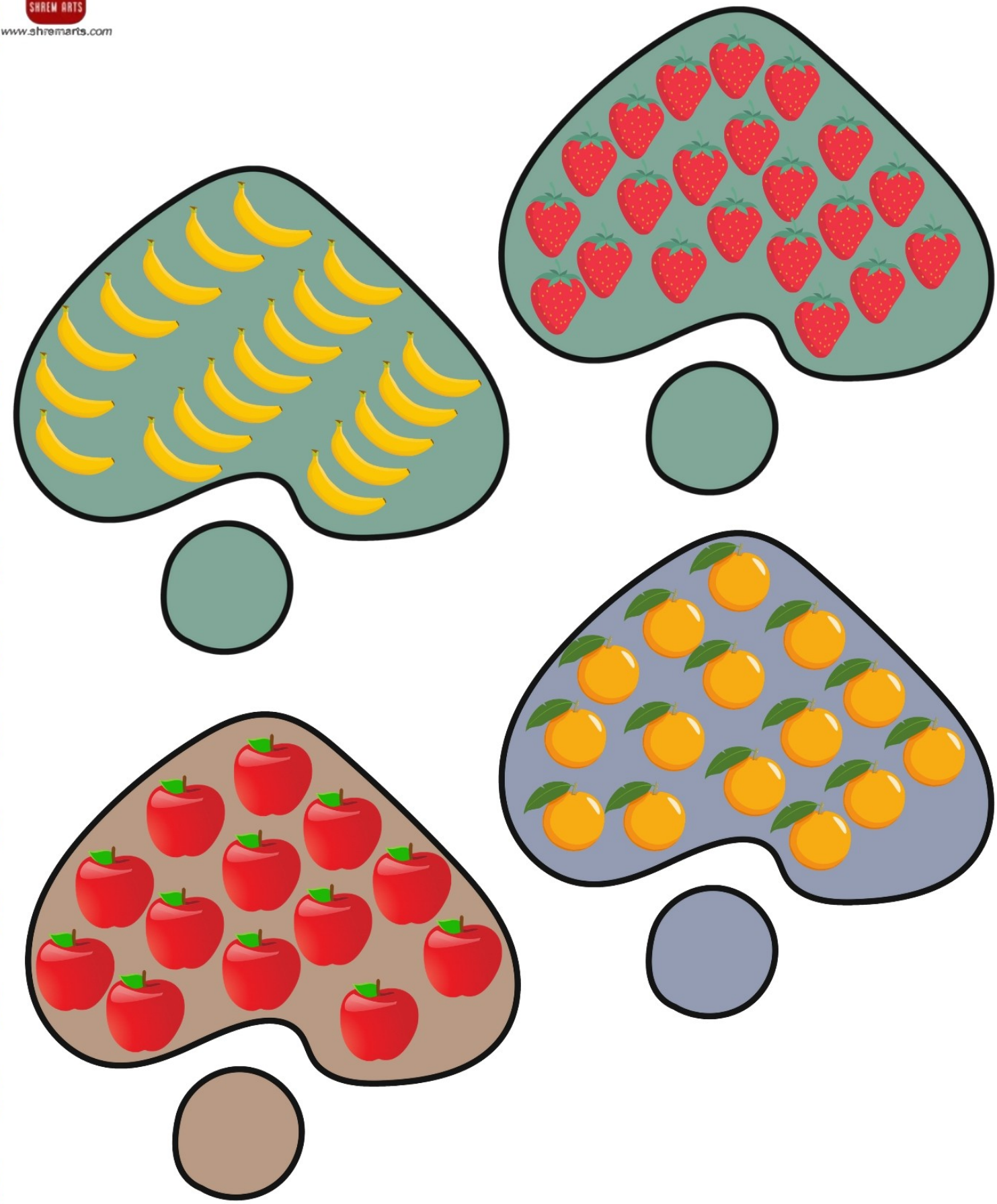

عد ثم أكتب العدد

SHREM ARTS
www.shremarts.com

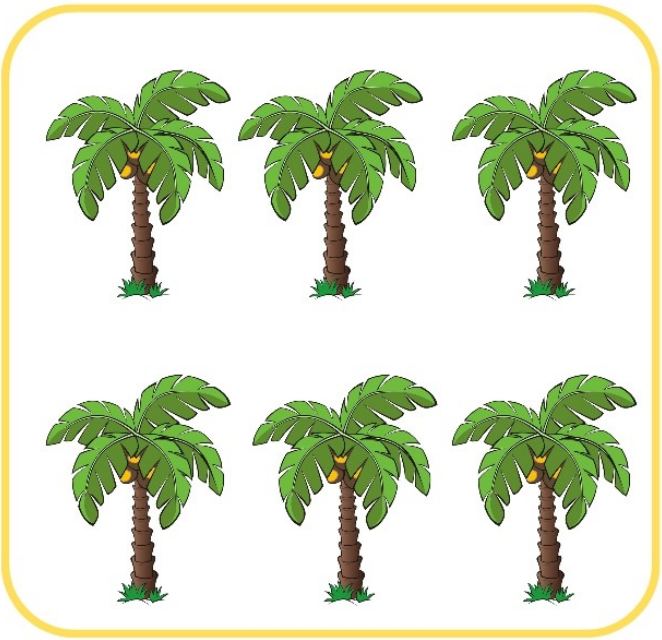

٣ ٤ ٦

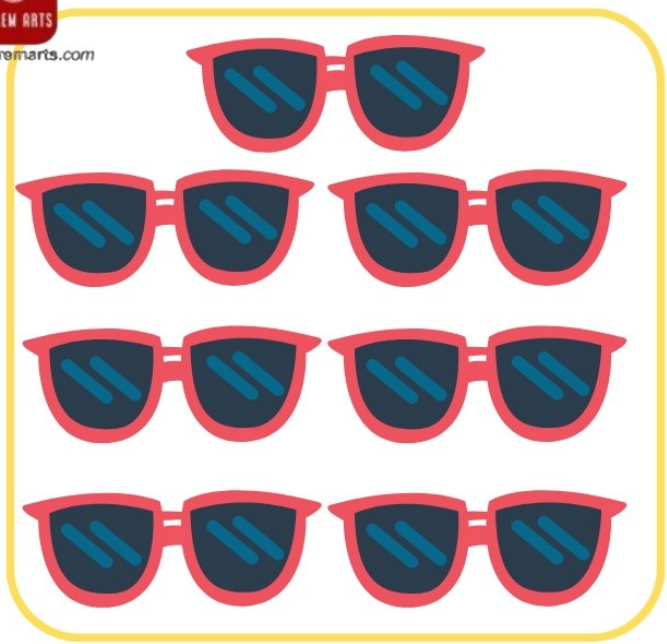

٨ ٧ ٩

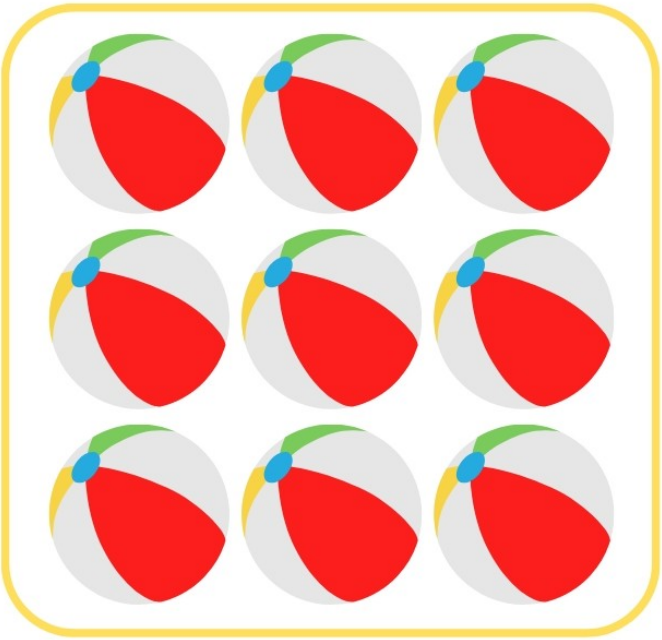

٩ ٨ ٧

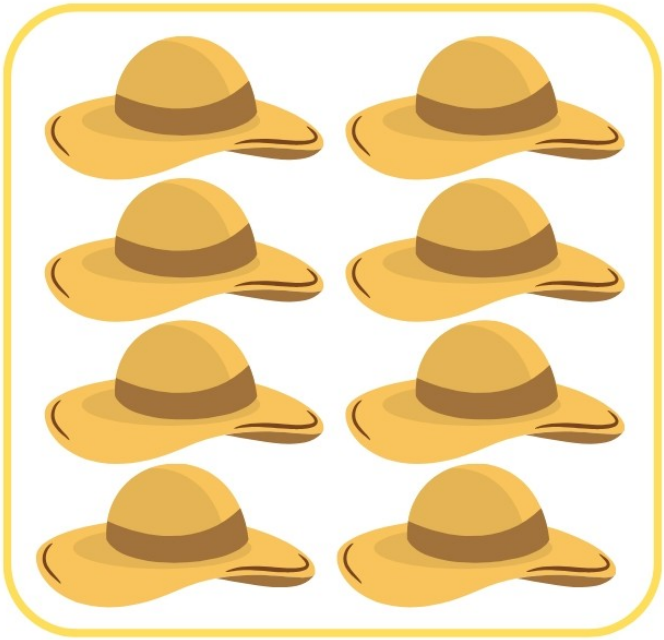

٤ ٨ ٧

اختر الرقم المناسب

SHREM ARTS
www.shremarts.com

٥٧
-
٧٢
_____

٥٣
-
٤٨
_____

٥٨
-
٨٧
_____

٥٦
-
٨٢
_____

٦٦
-
٦٧
_____

٨٦
-
٦٤
_____

اطرح الاعداد ثم أكتب الناتج

SHREM ARTS
www.shremarts.com

٥٧ + ٣٢ = ٨٩ ٥٨ ١٠٠

٢٧ + ٢٣ = ١٠٠ ٤٨ ٥٠

٦٧ + ٢٢ = ٩٩ ٦٠ ٩٠

٧٣ + ٢٣ = ٦٩ ٥٠ ٩٦

٤٦ + ٥٢ = ٣٥ ٩٨ ٦٩

٢٥ + ٤٢ = ٦٧ ٦٠ ٦٦

لون الناتج الصحيح

SHREM ARTS
www.shremarts.com

٨٥ ____

٨١ ____

٩٩ ____

٥٤ ____

٦٨ ____

٩٧ ____

٥١ ____

٦٣ ____

٩٣ ____

٧٥ ____

أكتب العدد السابق

SHREM ARTS
www.shremarts.com

٥٩	٥٣	٥٠	٧٠

٧٩	٦٠	٥٣	٨٢

٥٦	٥٨	٨٩	٦٧

٩٠	٥٠	٨٢	٩٩

رتب الاعداد ترتيب تنازلي